GANDHINAGAR

Delhi Public School Gandhinagar

Academic Session 2025-26

Maths Aptitude Test

CLASS1

Student Name:		
Total Questions : 20	**Guidelines for the Candidate**	**Time : 1 hr**
1.	Additional 10 minutes will be given to the students to fill up the students' information before the start of the exam.	
2.	All questions are compulsory. There is no negative marking. Use of calculator is not permitted.	
3.	Write your Roll no, Name and Class clearly on the answer sheet and do not forget to sign.	
4.	There is only one correct answer hence mark one choice only.	
5.	Darken your choice with HB pencil or Blue/Black ball point pen.	
6.	Rough work should be done in the blank space provided in the booklet.	
7.	Return the answer sheet to the invigilator at the end of the exam. The question paper can be retained by the student.	

Tick the correct answer.

1. **Which of the following look like a cone?**

a. 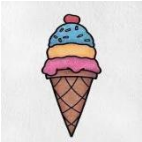

b. 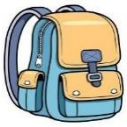

c. 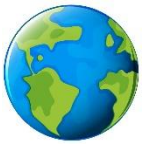

d. 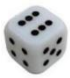

2.

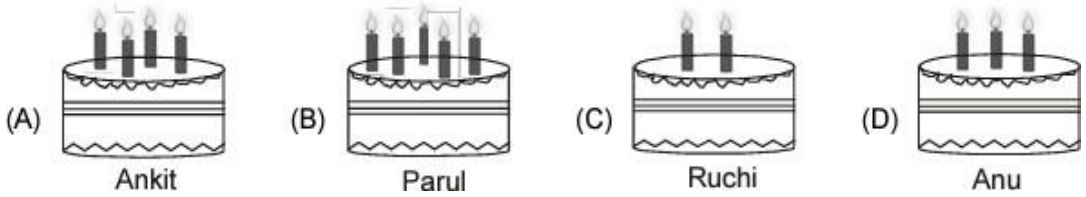

Four friends are celebrating their birthdays. The candles on cake shows their ages. Who is the eldest?

3.

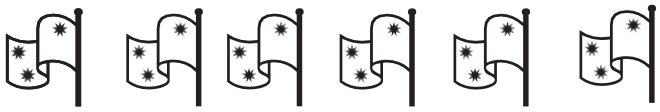

There are 3 stars on a flag. There are 7 such flags. How many stars are there altogether ?

a. 20 b. 21 c. 28 d. 27

4.

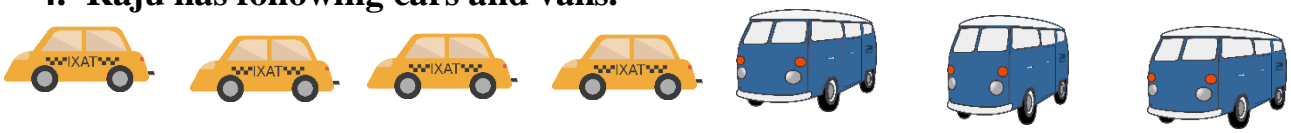

Raju has following cars and vans.

Which statement is false?

a. Cars are more than vans.

b. Vans are less than cars.

c. Cars are equal to vans.

d.There are 3 vans.

5 .

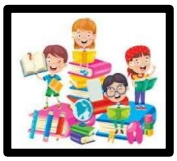

Sulekha has 4 books. Kareem has 20 books. Ridhima has 2 books. They have books altogether?

a. 24 b.26 c. 20 d. 22

6.

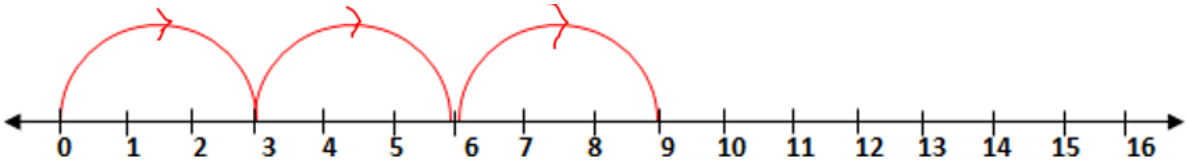

The given number line shows _____

a. Counting by 2's
b. Counting by 3's
c. Counting by 4's
d. Counting by 4's

7.

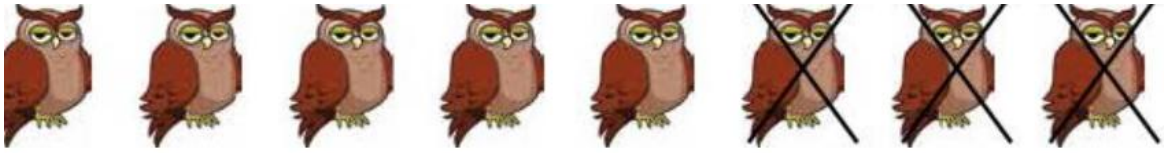

Which of the following is correct subtraction statement for the given picture?

a. 8-3 b. 5-3 c. 4-3 d. 9-5

8.

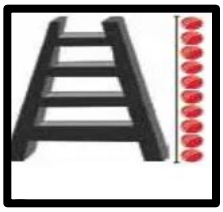

The length of the ladder is_____ .

a. 5 b. 10 c. 12 d. 14

9.

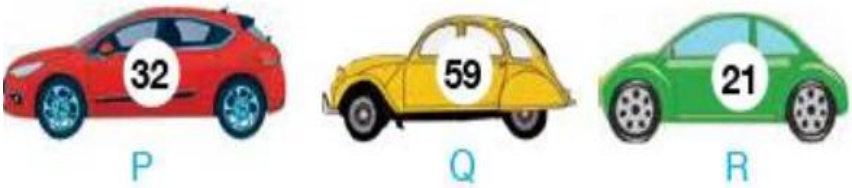

Which of the following cars show the smallest number?

a. P b. Q c. R d. Can't try

10.

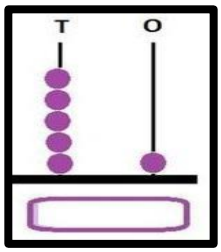

What number does the abacus show:

a. 45 b.54 c.15 d.51

11.

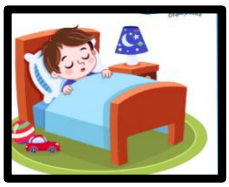

What do you think the clock shows when it's time for bed?

a.3 a.m. b. 11 a.m. c. 10 p.m. d. 5 p.m.

12.

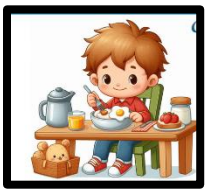

Tim is eating his breakfast. Which of the following options aptly depicts the time on his wall clock?

a. 5 a.m. b. 8 a.m. c. 4 a.m. d. 10 p.

13.Which of the following shows the object which can hold maximum water?

a. 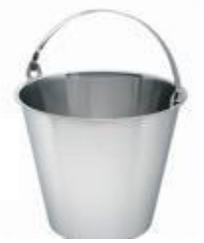

b. 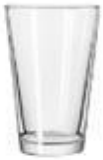

c. 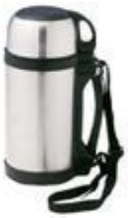

d. 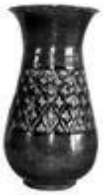

14.

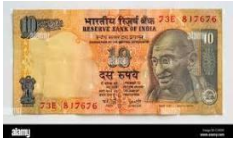

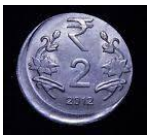

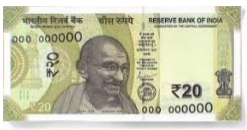

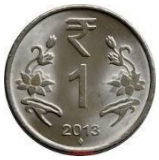

Find the total amount shown below.

a. 33 b.43 c.23 d.63

15.

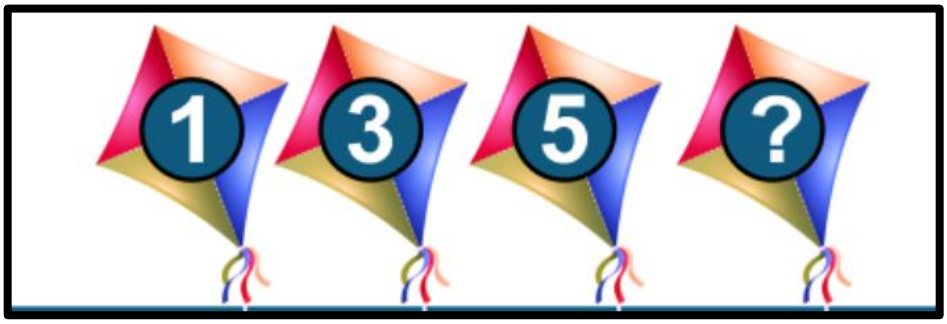

What comes after the following series?

a. 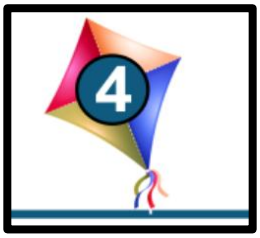

b. 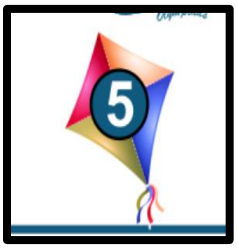

c. 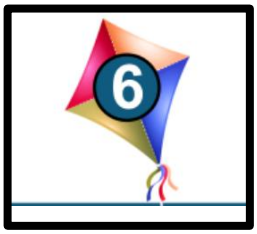

d. 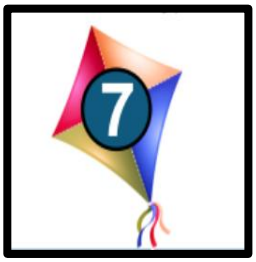

16.

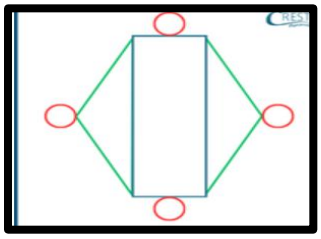

How many more circles than rectangles are there in the figure?

a. 3 b. 4 c. 6 d. 2

17.

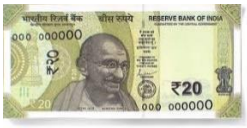

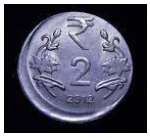

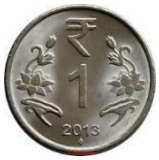

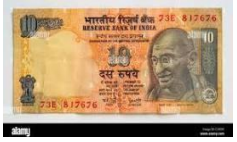

Find the total amount shown below.

a.50 b. 45 c. 3 d. 44

18.

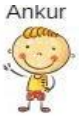

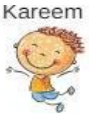

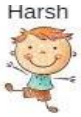

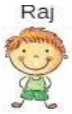

The weight of kids is given below. Identify the heaviest kid.

a. Raj b. Kareem c. Ankur d. Harsh

19.

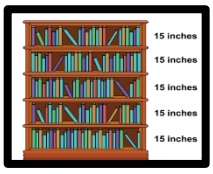

If a bookshelf has 5 shelves and each shelf is 15 inches tall, what is the total height of the bookshelf?

a. 65 inches b. 75 inches c. 40 inches d.90 inches

20.

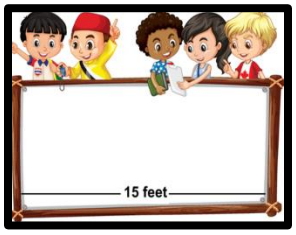

A whiteboard is 15 feet long. If you divide it into 5 equal parts, what is the length of each part?

a. 2 feet b. 4 feet c. 5 feet d.3 feet