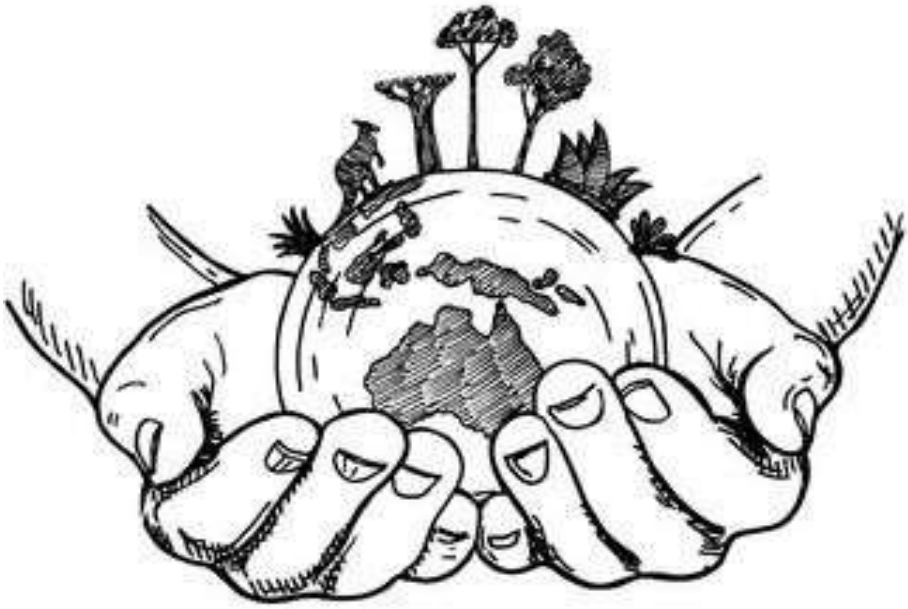

DELHI PUBLIC SCHOOL, GANDHINAGAR

SESSION:

2025-26

CLASS- II

SUBJECT- EVS

MY BUDDY

Term:- I

- **Class Assignments**
- **Subject Enrichment Activities**
- **Revision Worksheets**
- **Mock Test Paper**

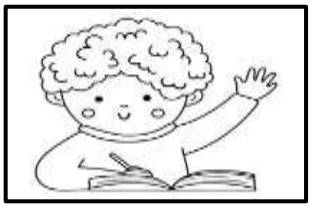

DELHI PUBLIC SCHOOL, GANDHINAGAR

Academic Session: 2025-26

WORKSHEET – 1

Name:_____ **Date:**_____

Topic: Chapter-1 (About Me)

I. Fill in the blanks to complete your details:-

ABOUT ME

My name is _____.

I am _____ years old.

Colour the circles with the colour of your eyes.

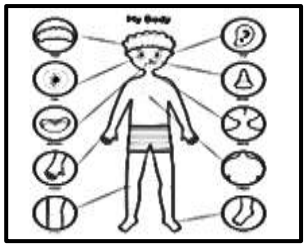

How do you identify yourself? Colour the picture.

I am a _____.

girl boy

I like to play _____.

My favourite food is _____ _____.

My favourite colour is _____.

Remarks:_____ **Teacher's Sign:**_____

DELHI PUBLIC SCHOOL, GANDHINAGAR

Academic Session: 2025-26

WORKSHEET – 2

Name:_____ **Date:**_____

Topic: Chapter- 2 (Human Body)

I. Fill in the blanks with the correct words:

1. Our_____(legs/hands) help us to write.

2. Our_____(nose/legs) help us to walk.

3._____(Nose/Tongue) helps us to taste.

4. There are_____(two/five) sense organs.

II.

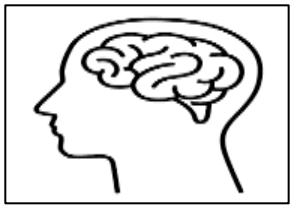

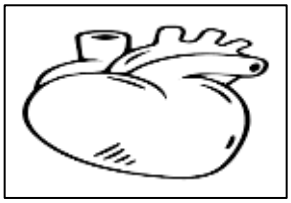

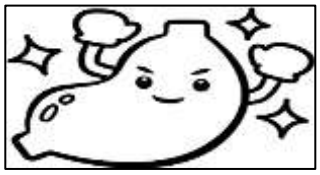

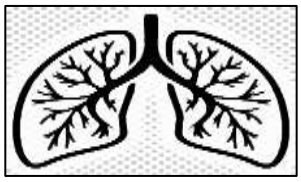

Rearrange the jumbled words:

[BRAIN, LUNGS, STOMACH, HEART]

a) RBAIN _____

b) REHAT _____

c) GNLUS _____

d) AOSTMHC _____

III. Circle the organs present inside our body:

Nose	Hair	Stomach
Ears	Brain	Heart
Lungs	Eyes	Hands

IV. Match the body part to what it does.

Body Part	**What It Does**
1. Eyes	a. Helps you walk
2. Hands	b. Helps you hear
3. Ears	c. Helps you see
4. Nose	d. Helps you hold things
5. Legs	e. Helps you smell

1-_____	2-_____	3-_____	4-_____	5-_____

Remarks:_____ **Teacher's Sign:_____**

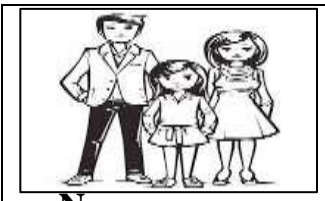

DELHI PUBLIC SCHOOL, GANDHINAGAR

Academic Session: 2025-26

WORKSHEET–3

Name:_____ **Date:**_____

Topic: Chapter -3 (My Wonderful Family)

I. Fill in the blanks: (CBE Based)

[wife, sister, aunt, cousins, grandmother]

1. My mother's daughter is my _____.
2. My mother is my father's _____.
3. My father has one sister. She is my _____.
4. My grandfather's wife is my _____.
5. My uncle and aunt's children are my _____.

II. Tick the correct answer:

1. Ranjan lives in a family consisting of nine members. It is a _____ family.

   (a) happy (b) nuclear (c) joint

2. All members of a family have a common _____.

   (a) surname (b) first name (c) None of these

3. The brother of someone's father is her/his _____.

   (a) uncle (b) nephew (c) None of the these

4. Nisha lives with her parents. There are only three members in her family. It is a _____ family.

   (a) big (b) small (c) None of the these.

Remarks:_____ **Teacher's Sign:**_____

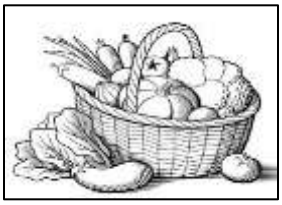

DELHI PUBLIC SCHOOL, GANDHINAGAR

Academic Session: 2025-26

WORKSHEET – 4

Name:_____ **Date:**_____

Topic: Chapter-4 (We Need Food)

I. Fill the given table:

[apple, butter, mango, cheese, egg, lunch, tomato, meat, brinjal, dinner]

1.	Two milk products		
2.	Two fruits		
3.	Two vegetables		
4.	Two food we get from animals		
5.	Two meals of a day		

II.

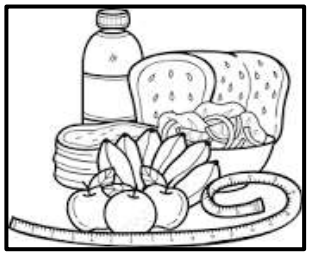

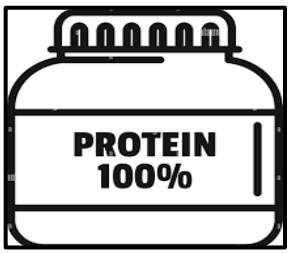

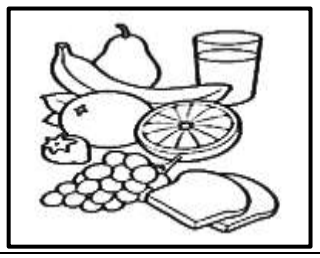

Tick the correct answer.

1. We eat breakfast in the _____.

   (a) morning (b) evening (c) night

2. We usually eat_____main meals in a day.

   (a) two (b) three (c) five

3. Fruits are eaten _____.

   (a) after cooking (b) raw (c) without washing

4. The food items that protect us from falling ill are called _____food.

   (a) protective (b) bodybuilding (c) energy-giving

III. Draw and Colour Your Favourite Food

Draw a picture of your favourite food in the plate below. Then, colour it!

(Hint: Is it a fruit, vegetable, or something else?)

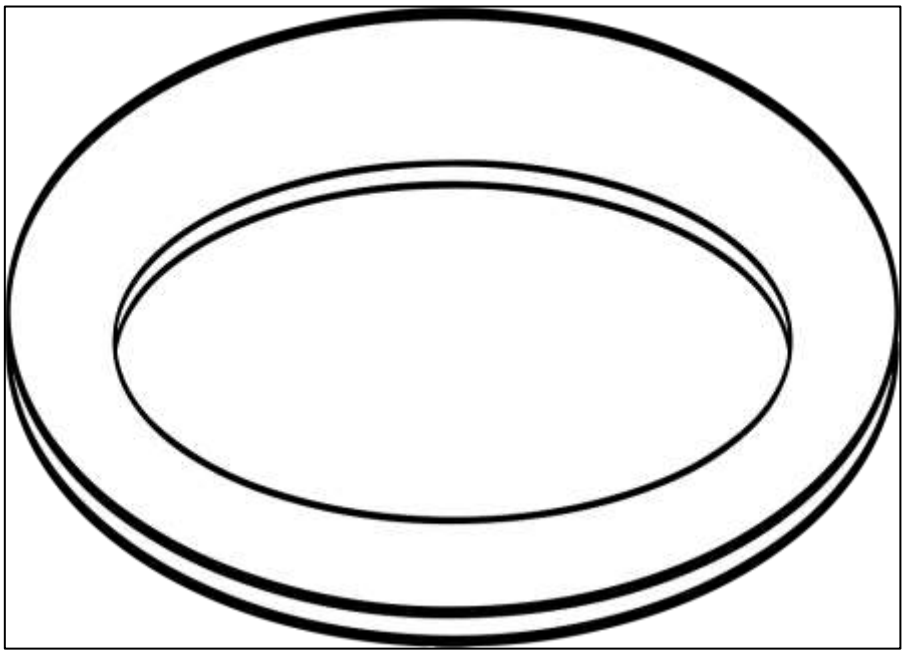

Remarks: _____ **Teacher's Sign: _____**

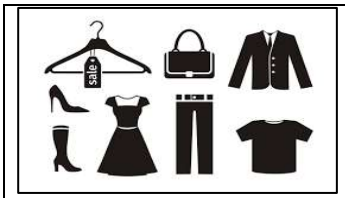

DELHI PUBLIC SCHOOL, GANDHINAGAR

Academic Session: 2025-26

WORKSHEET – 5

Name:_____ **Date:**_____

Topic: Chapter-5 (Clothes We Wear)

I.

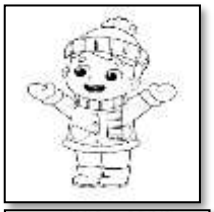

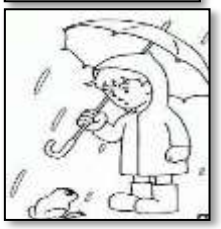

Fill in the blanks with the given words:

warm,	protect,	cotton,	silk,	uniform

1. Clothes_____us from heat, cold and rain.
2. We wear_____clothes in summer.
3. Woollen clothes keep us_____.
4. Children wear _____ when they go to school.
5. We get _____ from a silkworm.

II.

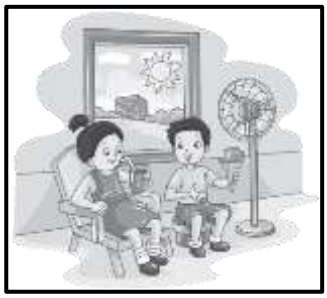

Look at the pictures given below and answer the questions that follow:

rainy season,	cotton clothes,	summer season,	umbrella

1. Name the season. _____
2. What type of clothes are worn during this season?

_____

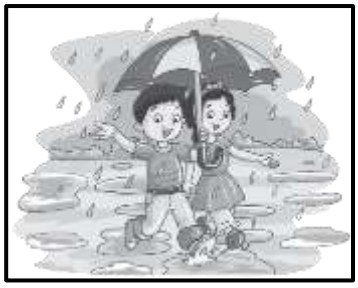

1. Identify the season. _____
2. Name the thing used in the picture to protect from rain?

_____

Remarks:_____ **Teacher's Sign:**_____

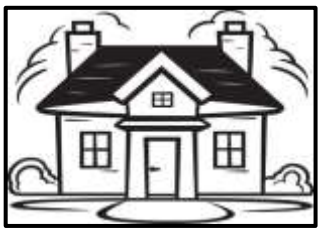

DELHI PUBLIC SCHOOL, GANDHINAGAR

Academic Session: 2025-26

WORKSHEET – 6

Name:_____ **Date: _____**

Topic: Chapter – 6 (We Need Shelter)

I. Identify the given pictures of different types of houses and fill the missing letters:

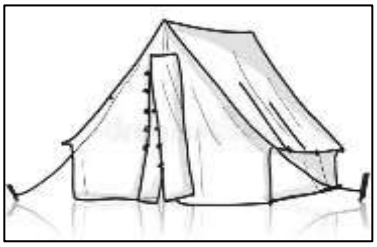

T_____N_____

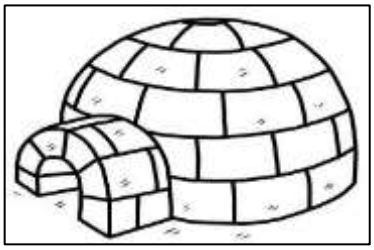

IG____O____

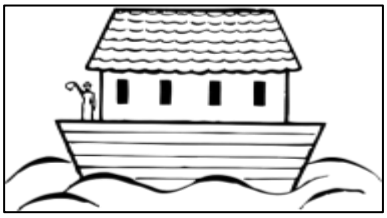

H____U____EBO____T

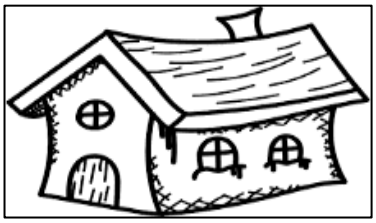

___U___

II. Tick the correct answer.

1. Which of the following person make things like windows and doors with wood?

   (a) Electrician (b) Painter (c) Carpenter

2. Which of the following houses is found in places where it rains heavily?

   (a) Igloo (b) Stilt house (c) Portable house

3. A _____ lays the bricks and cements the walls, floor and roof.

   (a) mason (b) architect (c) plumber

4. Which of the following is a big house with lawn?

   (a) single-storey house (b) houseboat (c) bungalow

Remarks:_____ **Teacher's Sign:_____**

ALWAYS! HEALTH AND SAFETY FIRST

DELHI PUBLIC SCHOOL, GANDHINAGAR

Academic Session: 2025-26

WORKSHEET – 7

Name:_____ **Date:** _____

Topic: Chapter - 7 (Be Safe and Healthy)

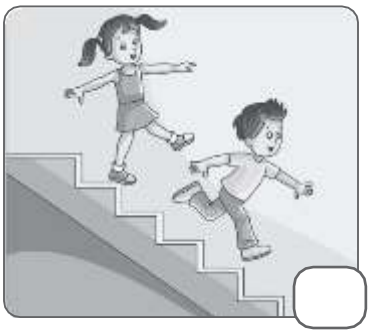

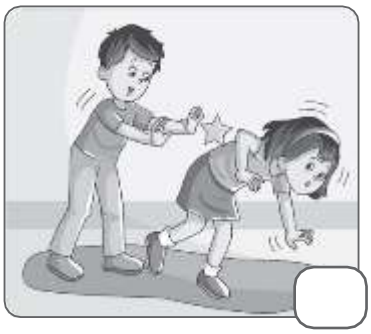

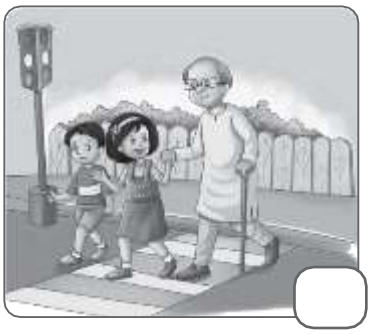

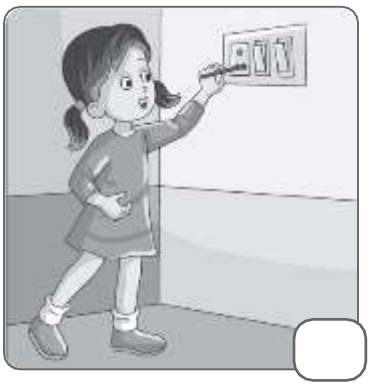

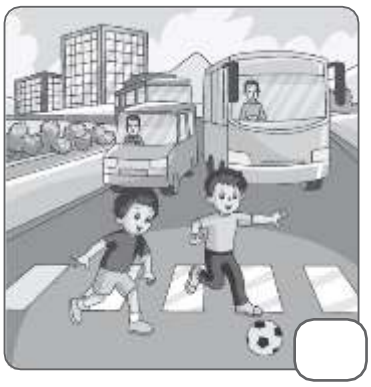

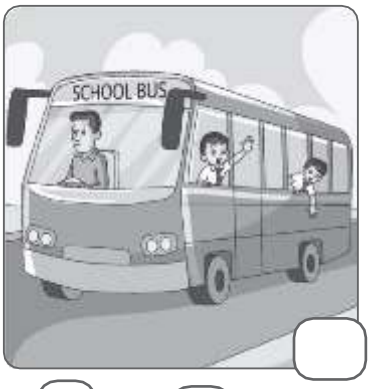

A. Look at the pictures given below. Tick the pictures in which safety rules have been followed.

1. Is it a good habit to push others? ☐ Yes ☐ No
2. Is it safe to play on the road? ☐ Yes ☐ No

B. Tick the correct answer.

1. While riding a bicycle, we should always keep to_____.

(a) the left of the road (b) the middle of the road

(c) the right of the road (d) the front of a vehicle

2. We should always wear a helmet while riding a_____.

(a) bicycle (b) bus

(c) camel (d) car

Remarks:_____ **Teacher's Sign**:_____

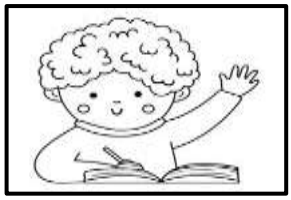

DELHI PUBLIC SCHOOL, GANDHINAGAR

Academic Session: 2025-26

WORKSHEET – 8 SEA Term I (10 marks)

Name:_____ **Date:_____**

I.

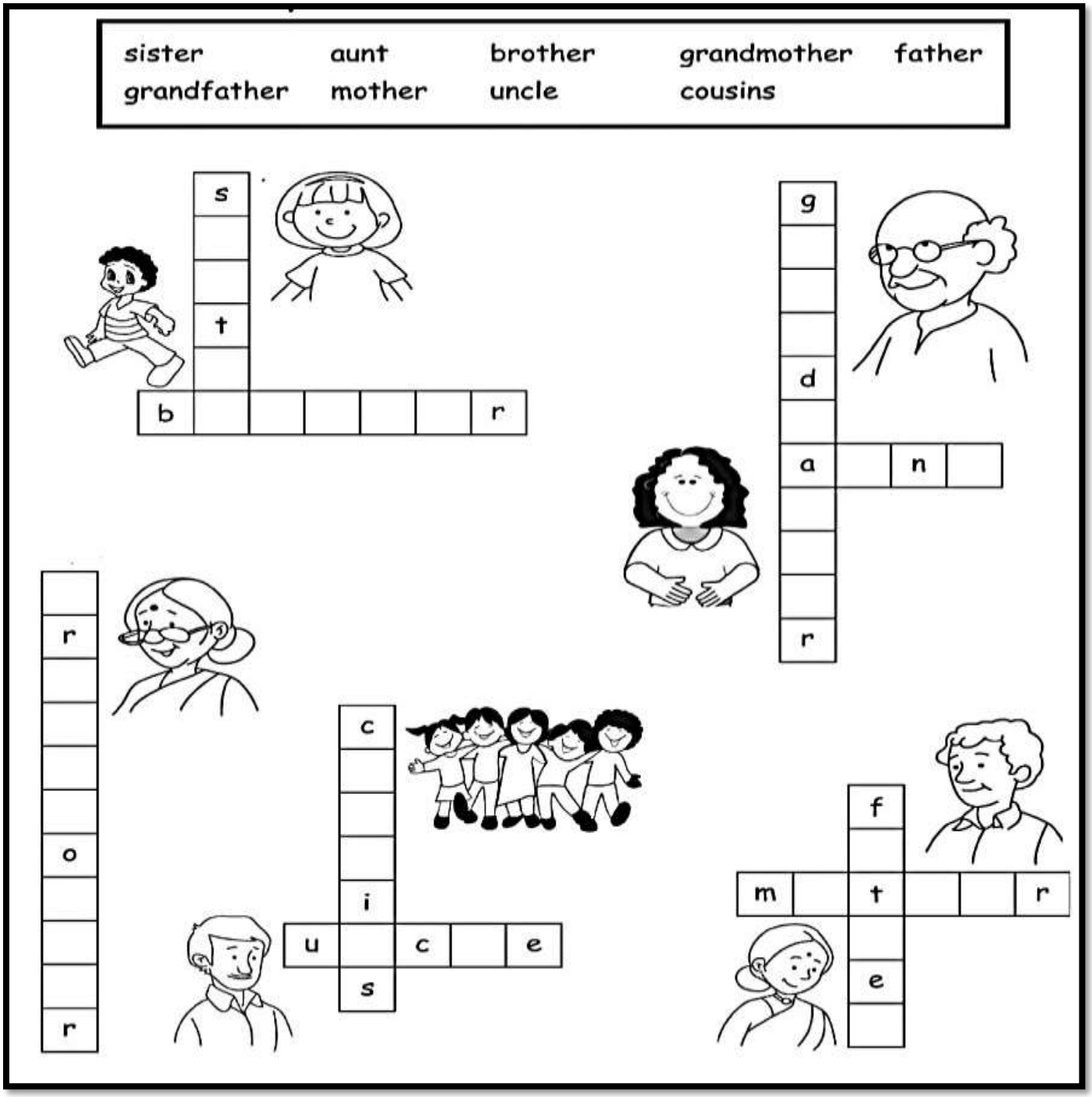

Complete the crossword puzzle: **(5 marks)**

sister	aunt	brother	grandmother	father
grandfather	mother	uncle	cousins	

II. Write True or False. **(3 marks)**

1. We should not help our family members. _____

2. Mother's sister is called aunt. _____

3. We should obey our elders. _____

III. Colour the given picture: **(2 marks)**

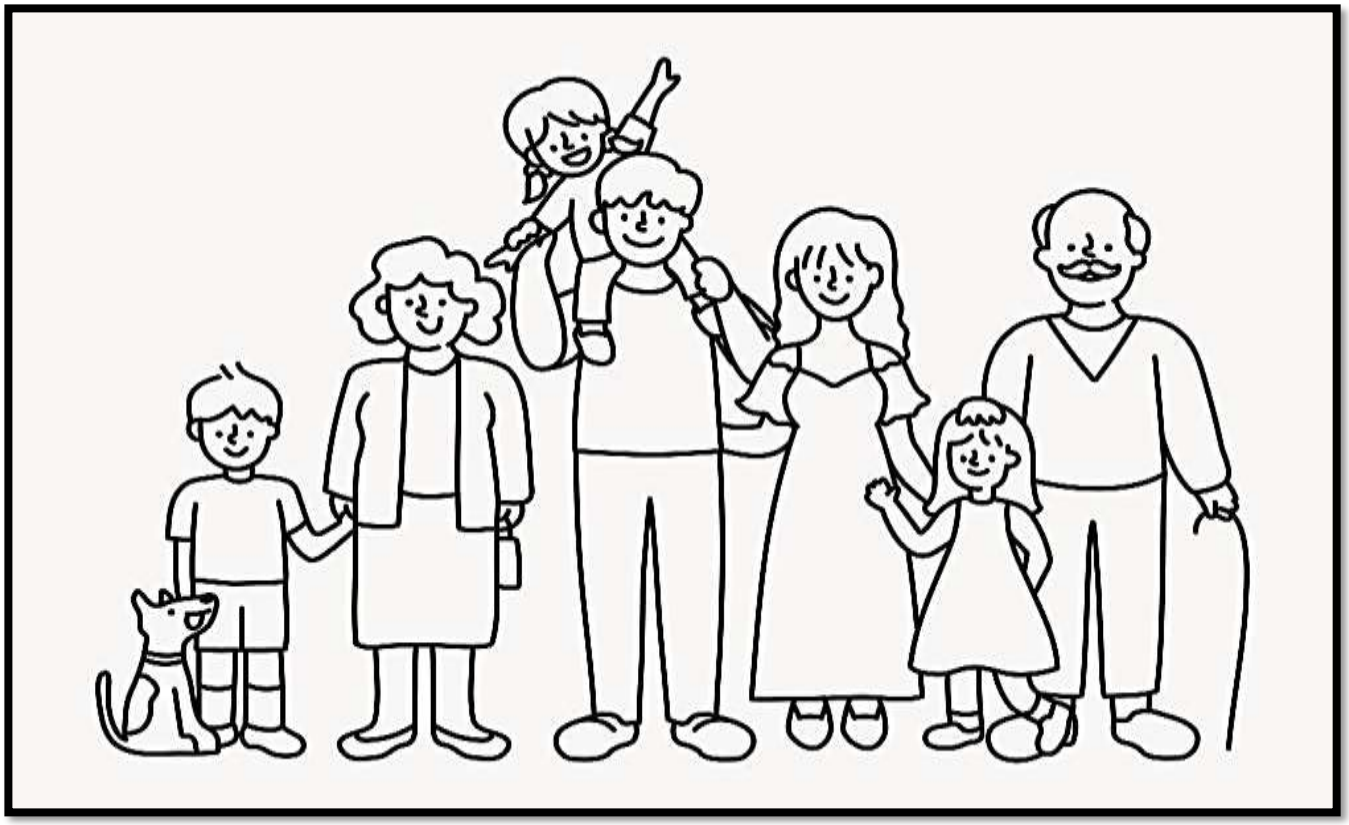

Remarks:_____ **Teacher's Sign:**_____

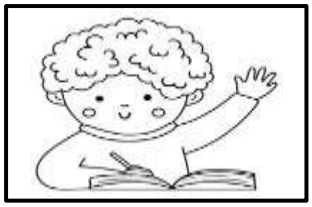

DELHI PUBLIC SCHOOL, GANDHINAGAR

Academic Session: 2025-26

WORKSHEET – 9 CBE Term - I (10 marks)

Name:_____ **Date:**_____

I. Help Neha to decide which dress she has to wear on which time of the day. **(4 marks)**

Match and tell.

1. Neha has to go to the school. a) 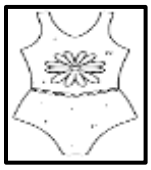
2. Neha has to go to a wedding. b) 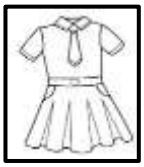
3. Neha has to go to bed. c) 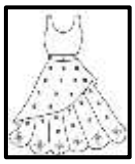
4. Neha has to go for swimming. d) 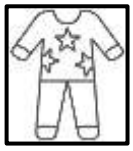

1-_____	2-_____	3-_____	4-_____

II. Tick the correct options. **(2 marks)**

1. We get silk from _____.

(a) silkworm (b) cat (c) dog

2. Who stitches our clothes?

(a) teacher (b) tailor (c) doctor

III. Guess my name! **(4 marks)**

(hut, house boat, igloo, stilt house)

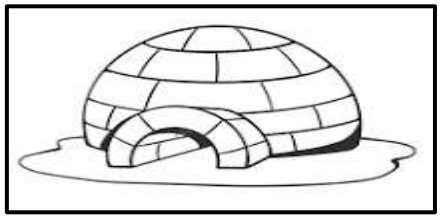

House with
round roof.
_____

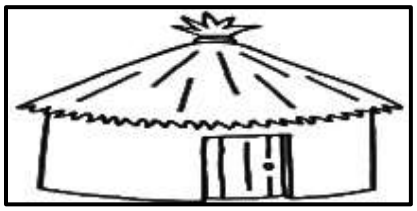

House made up
of mud.
_____

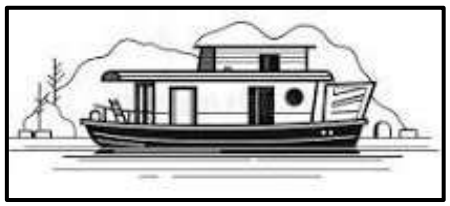

House that floats
on water
_____

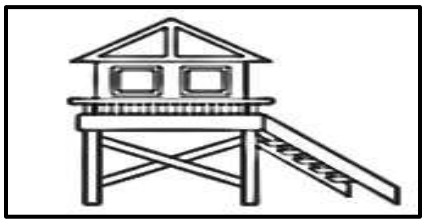

House made on
high bamboo poles.
_____

Remarks:_____ **Teacher's Sign**:_____

Delhi Public School -Gandhinagar (2025-26)

Class: II	EVS Model Paper for P.T-1	Date:
Time: 1 hour		M. Marks: 20

Name:_____**Sec:**_____**Roll No.:** _____

I. Choose the correct option. (CBE BASED) **(10 marks)**

1. My mother's brother is my _____.
   a) mother b) cousin c) uncle

2. The_____pumps the blood in our body.
   a) brain b) heart c) lungs

3.

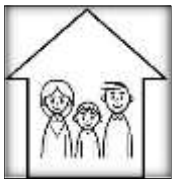

Riya, her mother and her father are going to the village where her uncle, aunt, grandfather and grandmother lives. Name the type of Riya's family.

   a) None b) Joint family c) Nuclear family

4. We have our own likes and dislikes as we all are_____and special.
   a) boys b) girls c) unique

5. What kind of work Ria can do to help her family?
   a) watering the plants b) fighting c) shouting

6.

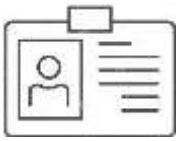

Identify the given picture of a card.

   a) birthday card b) identity card c) thankyou card

7. I run fast with the help of my_____.
   a) nose b) eyes c) legs

8. My father's daughter is my_____.
   a) aunt b) son c) sister

9.

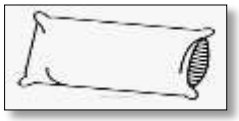

Ria loves to sleep on her soft pillow. She will use_____to differentiate between soft and hard.

a) skin b) tongue c) teeth

10.

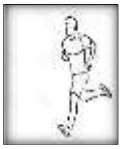

Ravi is a good runner. He is going to participate in the running competition. So he should do a lot of exercise to strengthen his_____.

a) legs b) stomach c) neck

II. Fill in the blanks. **(1½marks)**

wonderful, angry, Stomach

1. _____helps to digest the food we eat.
2. I get_____when someone breaks my toys.
3. Everyone loves a_____family.

III. Write True or False: **(1½marks)**

1. We should respect our elders. _____
2. Exercise makes us lazy and inactive. _____
3. Skin is the largest sense organ of our body. _____

IV. Give two examples for the following. **(2 marks)**

1. Any two external organs.

Ans. _____ _____

2. Any two relatives.

Ans. _____ _____

V. Who am I? **(1 mark)**

1. I help you to taste.

Ans. _____

2. I am your father's father.

Ans. _____

VI. Answer the following questions. **(2 marks)**

1. What is a joint family?

Ans. _____

_____

2. What is the function of taste buds?

Ans. _____

_____

VII. Draw, label and colour the following: **(2 marks)**

1. An external organ.

2. Any one Sense Organ.

Remarks:_____ **Teacher's Sign**:_____

Delhi Public School -Gandhinagar (2025-26)

Class: II	EVS Model Paper for Half Yearly	Date:
Time: 2 hour		M. Marks: 40

Name:_____**Sec:**_____**Roll No.:** _____

I. Choose the correct option. (CBE BASED) **(20 marks)**

1. I want to be free from illness. I should eat_____food.

a) junk b) protective c) stale

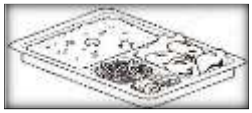

2. Kamal is a weaver. He weaves the yarn on a_____.

a) thread b) yarn c) loom

3. We play outdoor games in a_____.

a) hospital b) bank c) playground

4. Safety rules on the road has three main lights which we follow. What are those lights called?

a) traffic signal b) zebra crossing c) sign boards

5. Which unhealthy habit should we avoid?

a) sleeping on time b) watching too much TV c) eating healthy food

6.

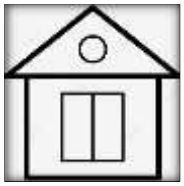

Saina lives on the 13th floor. What type of house she lives in?

a) Multi-storeyed building b) double storey house c) bungalow

7. Choose the correct order of making the yarn.

a) Plant – Fibre – Yarn-Spinning b) Fibre – Plant – Spinning – Yarn

c) Plant – Fibre- Spinning – Yarn

8. Houses made up of mud, straw, bamboo and wood are known as_____.

a) pucca house b) kutcha house c) igloo

9. What kind of clothes do we wear in the summer season?

a) woollen clothes b) plastic clothes c) cotton clothes

10. Lila came from school in the afternoon and ate a meal called_____.

a) dinner b) lunch c) breakfast

11. Reema is a doctor. She will wear her_____while going to the hospital.

a) swimming costume b) mechanic dress c) uniform

12. Raman eats plant products and milk products only, as he is a _____

a) vegetarian b) non-vegetarian c) vegan

13.

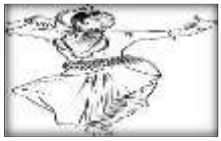

Varsha has a dance performance today. She is looking very pretty in her dancing _____.

a) uniform b) costume c) suit

14. I always follow healthy food habit which includes_____.

a) eating healthy food b) drinking cold drinks c) avoid drinking water

15. People who live together and under one roof are called _____

a) enemy b) family c) classmates

16. House boats can move easily as they are_____houses.

a) kutcha b) pucca c) portable

17. There is a leakage in the water pipes at Mona's house. She should call a_____to fix it.

a) plumber b) policeman c) postman

18. Ady got hurt while playing in the garden. His aunt gave_____to him.

a) first aid b) work c) food

19. For correct posture, always keep your_____straight when you sit or stand.

a) back b) arm c) knees

20.

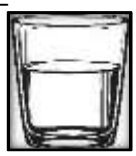

Our body needs a lot of water. So, we should drink at least_____ glasses of water every day.

a) 20-30 b) 2-3 c) 6

II. Fill in the blanks: (5 marks)

1. We should sleep_____hours every night.

2. _____is a person who fits the electrical wires, lights, fans and bulbs.

3. Children wear_____to school.

4. Campers and soldiers live in a_____.

5. Cotton clothes allow_____to pass through.

III. Write True or False for the following sentences. **(3 marks)**

1. Most people in cities live in portable houses. _____
2. It is healthy to eat food from roadside shops. _____
3. We should be rude to our family. _____

IV. Give two examples. **(3 marks)**

1. Any two permanent houses.

Ans. _____ _____

2. Any two things we use in the rainy season.

Ans. _____ _____

3. Any two vegetables.

Ans. _____ _____

V. who am I? **(3 marks)**

1. I protect you from the disease and help you to remain healthy.

Ans. _____

2. I am a house built in extremely cold places.

Ans. _____

3. You wear me in summer to keep your body cool.

Ans. _____

VI. Answer the following questions. **(4 marks)**

1. What are pucca houses?

Ans._____

_____

2. What are costumes?

Ans._____

_____

3. Why do we need food?

Ans._____

_____

4. Why should we exercise daily?

Ans._____

_____

VII. Draw, label and colour the following: **(2 marks)**

1. An energy giving food 2. Any one woollen cloth

Remarks:_____ **Teacher's Sign**:_____

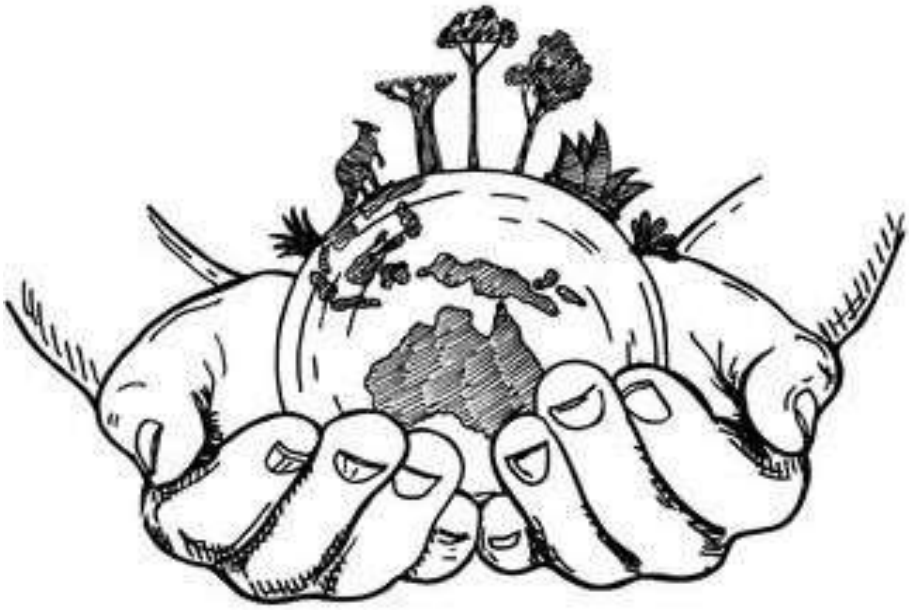

DELHI PUBLIC SCHOOL, GANDHINAGAR

SESSION : 2025-26

Class - II

SUBJECT- EVS

MY BUDDY

Term:- II

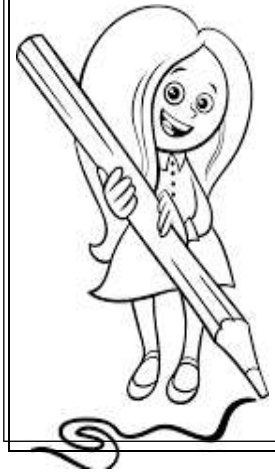

- **Class Assignments**
- **Subject Enrichment Activities**
- **Revision Worksheets**
- **Mock Test Paper**

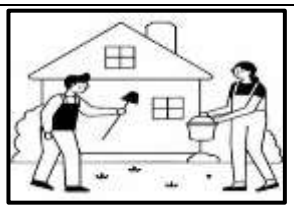

DELHI PUBLIC SCHOOL, GANDHINAGAR

Academic Session: 2025-26

Worksheet-1

Name:_____ **Date:**_____

Topic: Chapter – 9 (Neighbours and Neighbourhood)

A. Give answer in one word.

(police station, hospital, playground, school, bank)

1.

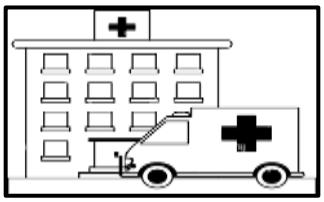

Where do you go if you are injured?

Ans. _____

2.

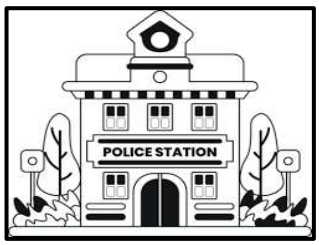

Where do you go if someone steals your bicycle?

Ans. _____

3.

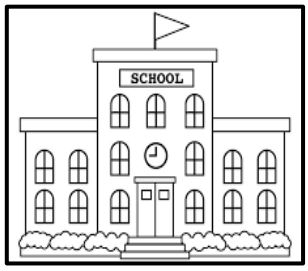

Where do you go to study?

Ans. _____

4. Where do you go to play?

Ans. _____

5.

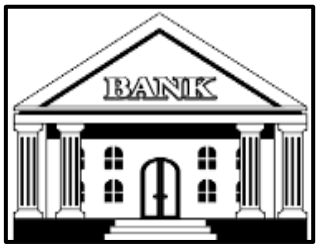

Where do you keep your money and jewellery?

Ans. _____

B. Tick (✓) the correct answer.

1. An _____ brings sick and injured people to the hospital.

(a) ambulance (b) train (c) bus

2. The _____ guards our neighbourhood.

(a) doctor (b) postman (c) police

3. We buy things like wheat, rice and bread from a _____.

(a) milk booth (b) grocery shop (c) greengrocer's shop

4. A _____ takes letters to different places.

(a) postman (b) doctor (c) firefighter

5. Which of the following things is kept in a bank?

(a) postcards (b) medicines (c) jewellery

Remarks:_____ **Teacher's Sign:_____**

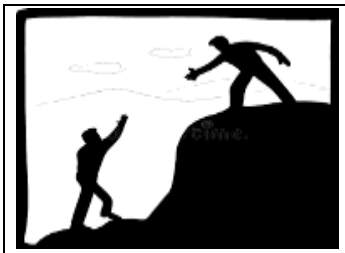

DELHI PUBLIC SCHOOL, GANDHINAGAR

Academic Session: 2025-26

WORKSHEET – 2

Name:_____ **Date:**_____

Topic: Chapter - 10 (People We Need)

A. Tick the correct answer.

1.

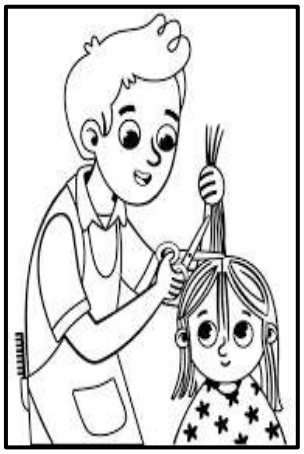

A _____cuts our hair.
   (a) cobbler
   (b) barber
   (c) milkman

2. A _____ is a tool used by a barber.
   (a) scissor
   (b) pan
   (c) saw
3.

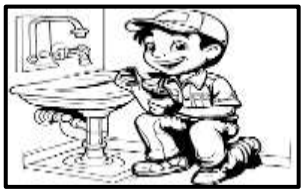

One who fixes pipes and taps is a _____.
   (a) plumber
   (b) barber
   (c) electrician

4.

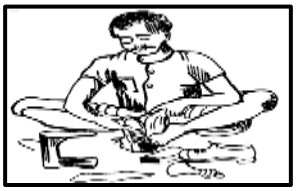

A person who mends our shoes is a _____.
   (a) tailor
   (b) cobbler
   (c) plumber

5.

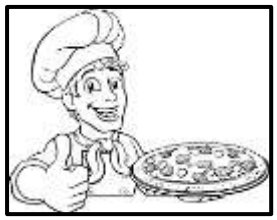

A person who cooks different kind of food is called a _____.
   (a) florist
   (b) chef
   (c) tailor

B. Find and circle the given words in the word grid:

Firefighter, Teacher, Doctor, Police, Librarian, Farmer, Mechanic

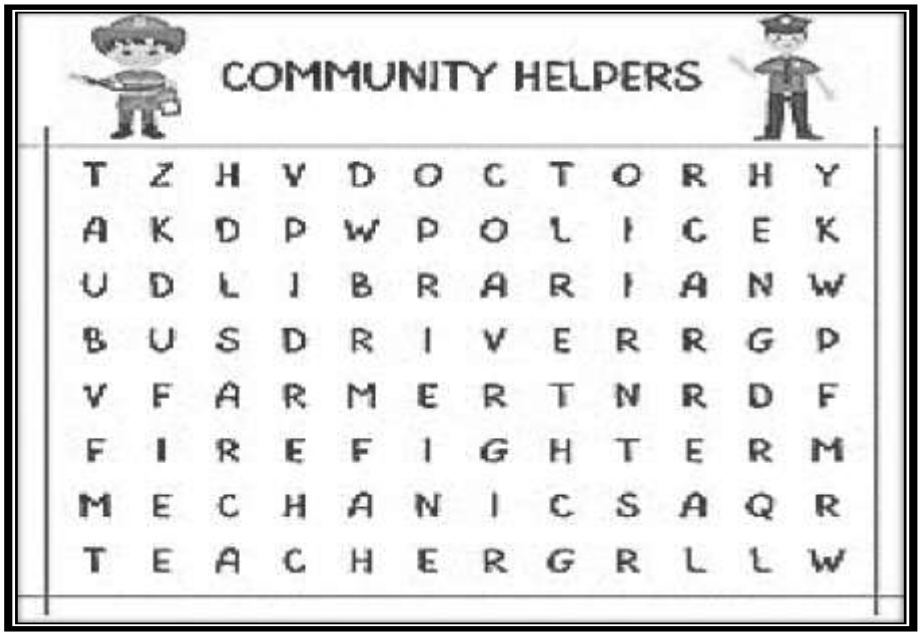

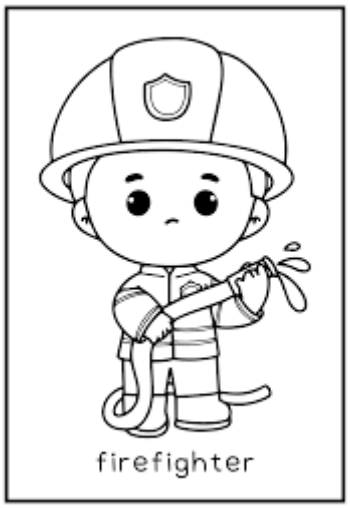

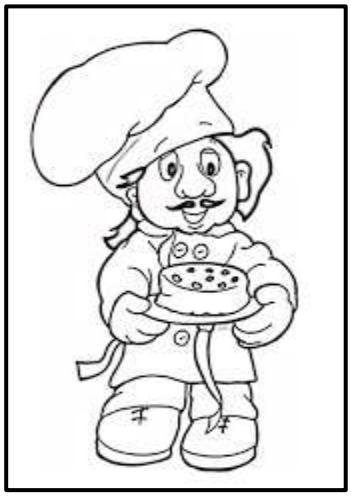

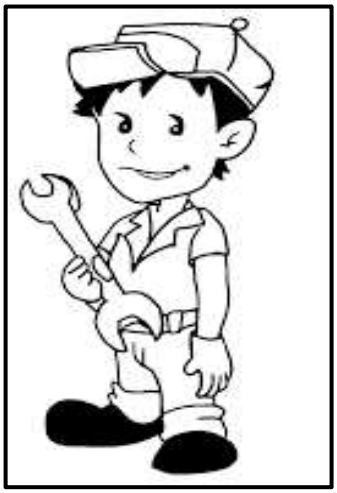

Remarks:_____ **Teacher's Sign:**_____

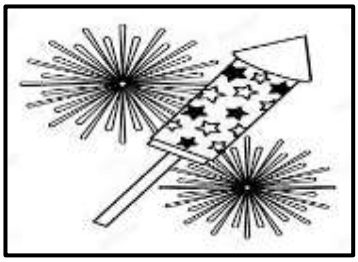

DELHI PUBLIC SCHOOL, GANDHINAGAR

Academic Session: 2025-26

WORKSHEET – 3

Name:_____ **Date:**_____

Topic: Chapter -11 (Celebrating Festivals)

A. Fill in the blanks.

(Gurpurab, Holi, Vijayadashmi, Diwali, National)

1. _____ is the festival of lights.

2. _____ festivals are the festivals of national importance.

3. People play with colours on _____.

4. Dussehra is also called _____.

5. _____ is the day when people remember the Sikh gurus.

B. Write True or False.

1. Pongal is a harvest festival celebrated in Tamil Nadu. _____

2. On Dussehra, Lord Rama returned to Ayodhya after living in exile. _____

3. Bihu is the festival of colours. _____

4. Onam is celebrated mainly in Kerala. _____

5. We sing the National Anthem on Christmas. _____

C. Tick (✓) the correct answer.

1. When do we celebrate Gandhi Jayanti?

(a) 26th January (b) 2nd October (c) 15th August

2. Which of the following is a harvest festival?

(a) Holi (b) Diwali (c) Bihu

3. On which of the following festivals do we make gujiya?

(a) Diwali (b) Holi (c) Dussehra

4. Which festival is celebrated around the same time as Dussehra?

(a) Durga Pooja (b) Christmas (c) Diwali

5. Whom do people worship on Ganesh Chaturthi?

(a) Jesus Christ (b) Lord Ganesha (c) Goddess Durga

Remarks:_____ **Teacher's Sign:**_____

DELHI PUBLIC SCHOOL, GANDHINAGAR

Academic Session: 2025-26

WORKSHEET – 4

Name:_____ **Date:**_____

Topic: Chapter – 12 (Directions, Travel and Communication)

A. Circle the correct answer.

1. We need means of transport to travel/communicate.
2. We travel by air/road to cover short distances.
3. Passenger/Goods trains carry people from one place to another.
4. Bullocks are used in villages/cities.
5. A telephone/postcard is the quickest means of communication.

B. Write the means of transport correctly in the given columns.

cycle	boat	aeroplane	Auto rickshaw	steamer
train	helicopter	bus	ship	truck

Land transport	Air transport	Water transport

C. Find the odd one out.

1. petrol diesel wheel
2. cable car truck cycle
3. aeroplane helicopter train
4. ship bus steamer
5. boat car motorcycle

D. **Unscramble the letters of the given words to make the names of means of transport.**

1. RTANI _____
2. ISHP _____
3. TOAB _____
4. TROME _____
5. USB _____

E. Colour the vehicle which runs without any fuel:

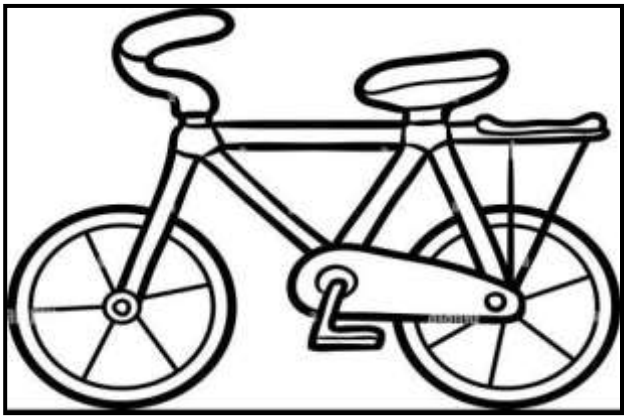

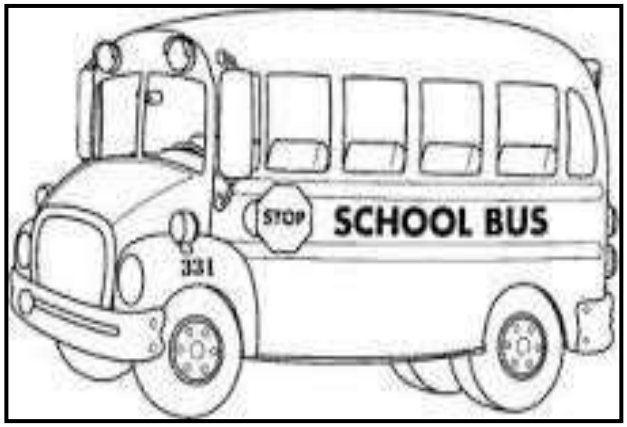

Remarks:_____ **Teacher's Sign:**_____

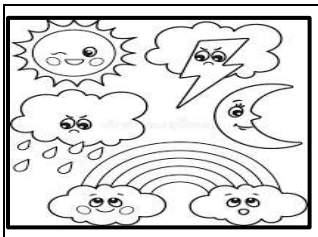

DELHI PUBLIC SCHOOL, GANDHINAGAR

Academic Session: 2025-26

WORKSHEET – 5

Name:_____ **Date:**_____

Topic: Chapter-13 (Weather and Seasons)

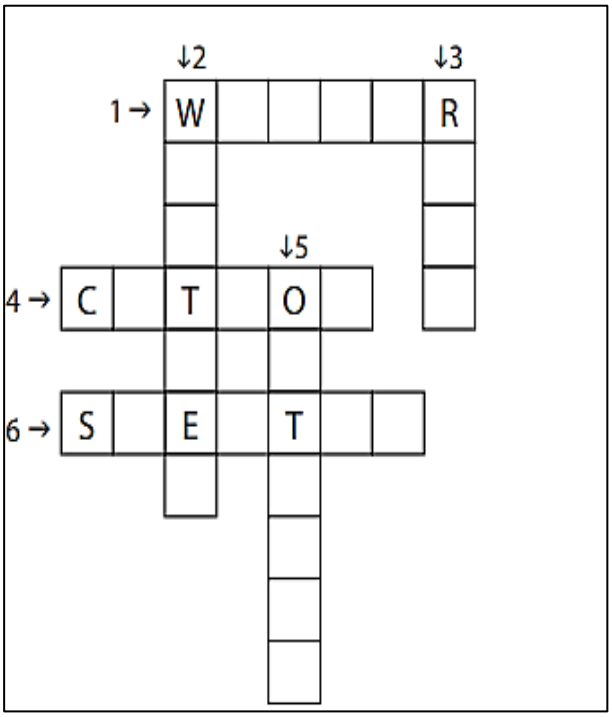

A. Solve the crossword puzzle using the hints given below.

ACROSS

1. Blankets are used in this season.
4. These types of clothes are worn in summer.
6. This is worn in winter season.

DOWN

2. This keeps changing from day to day.
3. A rainbow can be seen after this.
5. This is the month of autumn season.

B. Tick (✓) the correct answer.

1. The weather is too hot in _____ season.

   (a) spring (b) summer (c) monsoon

2. We can see new flowers in the _____ season.

   (a) summer (b) winter (c) spring

3. A _____ can be seen after a rainy day.

   (a) flower (b) butterfly (c) rainbow

Remarks:_____ **Teacher's Sign:**_____

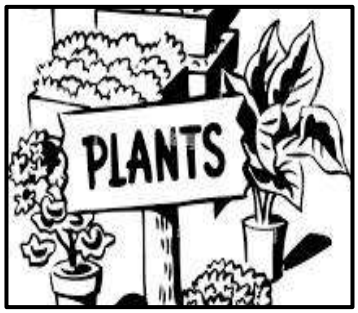

DELHI PUBLIC SCHOOL, GANDHINAGAR

Academic Session: 2025-26

WORKSHEET – 6

Name:_____ **Date:**_____

Topic: Chapter-14 (The World of Plants)

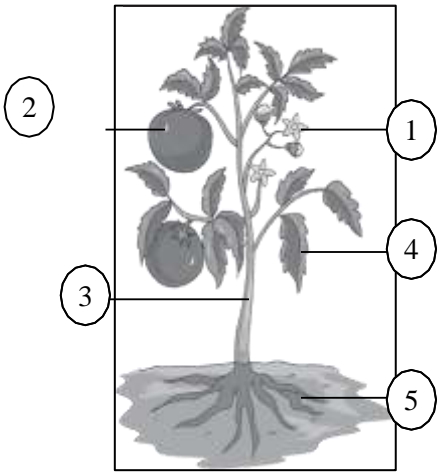

A. Find the names of different parts of a plant in the word search puzzle using the clues given below and fill in the blanks.

(stem, leaf, roots, flower, fruit)

E	F	R	U	I	T	F	Y	F
D	L	C	V	E	A	U	Z	S
A	O	E	C	T	G	V	H	T
J	W	I	A	X	S	J	W	E
Q	E	L	H	F	K	O	D	M
G	R	O	O	T	S	M	M	O
P	K	R	B	N	N	N	I	L

1. I am the colourful part of a plant. _____

2. I am the fleshy part of a plant. _____

3. I grow above the ground. _____

4. I make food for the plants. _____

5. We fix the plant to the ground. _____

B. Tick the correct answer.

1. Rose and hibiscus are examples of _____.

   (a) herbs (b) shrubs

   (c) climbers (d) creepers

2. To prepare their own food, plants need _____.

   (a) air and water (b) air, water and sunlight

   (c) sunlight and air (d) water and sunlight

3. Which type of plant is a pumpkin?

   (a) Shrub

   (b) Creeper

   (c) Climber

   (d) Herb

4. Which of these groups refers to creepers?

   (a) Lotus, lily, money plant

   (b) Hibiscus, croton, rose

   (c) Bottle gourd, pumpkin, watermelon

   (d) Mango, banyan, coconut

5. Grapevine is an example of _____.

   (a) climber

   (b) tree

   (c) herb

   (d) shrub

Remarks:_____ **Teacher's Sign:** _____

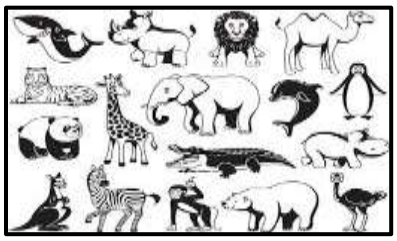

DELHI PUBLIC SCHOOL, GANDHINAGAR

Academic Session: 2025-2

WORKSHEET – 7

Name:_____ **Date:**_____

Topic: Chapter-15 (The World of Animals)

A. Answer in one word.

(silk worm, wild animals, honey, elephant)

1. Which animals are kept at zoo?

Ans._____

2. What do we get from honeybee?

Ans._____

3. Which animal is a plant-eater and has a trunk?

Ans._____

4. Where do we get silk from?

Ans. _____

B. Solve the riddles about animals.

[elephant, kangaroo, giraffe]

1. I have a long neck, I eat leaves from trees and I live in the forest.

Ans. _____

2. I am a big animal with a trunk. I live in the jungle and I have big ears.

Ans. _____

3. I am small, I hop around and I carry my babies in my pouch.

Ans. _____

Remarks:_____ **Teacher's Sign**:_____

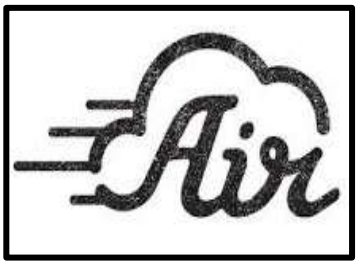

DELHI PUBLIC SCHOOL, GANDHINAGAR

Academic Session: 2025-26

WORKSHEET – 11

Name:_____ **Date:**_____

Topic: Chapter-17 (Air)

A. Find the given words in the word search puzzle given below.

(BREEZE, LEAVES, STORM, BOAT)

C	B	R	E	E	Z	E
F	A	I	K	P	A	H
N	L	D	G	R	E	O
B	L	E	A	V	E	S
T	O	J	M	Q	L	T
B	O	A	T	U	X	O
W	N	S	Y	A	V	R
B	H	D	M	Z	C	M

Fill in the blanks using the above words.

1. The _____ of a tree move in a breeze.

2. Slow moving wind is called _____.

3. Wind helps a _____ to sail.

4. Strong moving wind is called _____.

DELHI PUBLIC SCHOOL, GANDHINAGAR

Academic Session: 2024-25

WORKSHEET – 13

SUBJECT ENRICHMENT ACTIVITY – 1 (10 marks)

Name :_____ **Date :** _____

Q I Tick (✓) the correct answer. **(5 marks)**

1. Which of the following is a national festival?

   a. Gurpurab b. Gandhi Jayanti c. Diwali

2. Where do we go when we fall sick?

   a. Market b. Fire Station c. Hospital

3. Where do we play musical instruments?

   a. Music room b. Playground c. Art room

4. Which of the following things we should not touch?

   a. Doll b. Stove c. Toys

5. Which of the following means of transport is used in water?

   a. Train b. Helicopter c. Steamer

QII. Give two examples of each of the following. **(2 marks)**

(Holi, Market, Diwali, Hospital)

1. Religious festivals _____ _____

2. Services in our neighbouhood _____ _____

QIII.

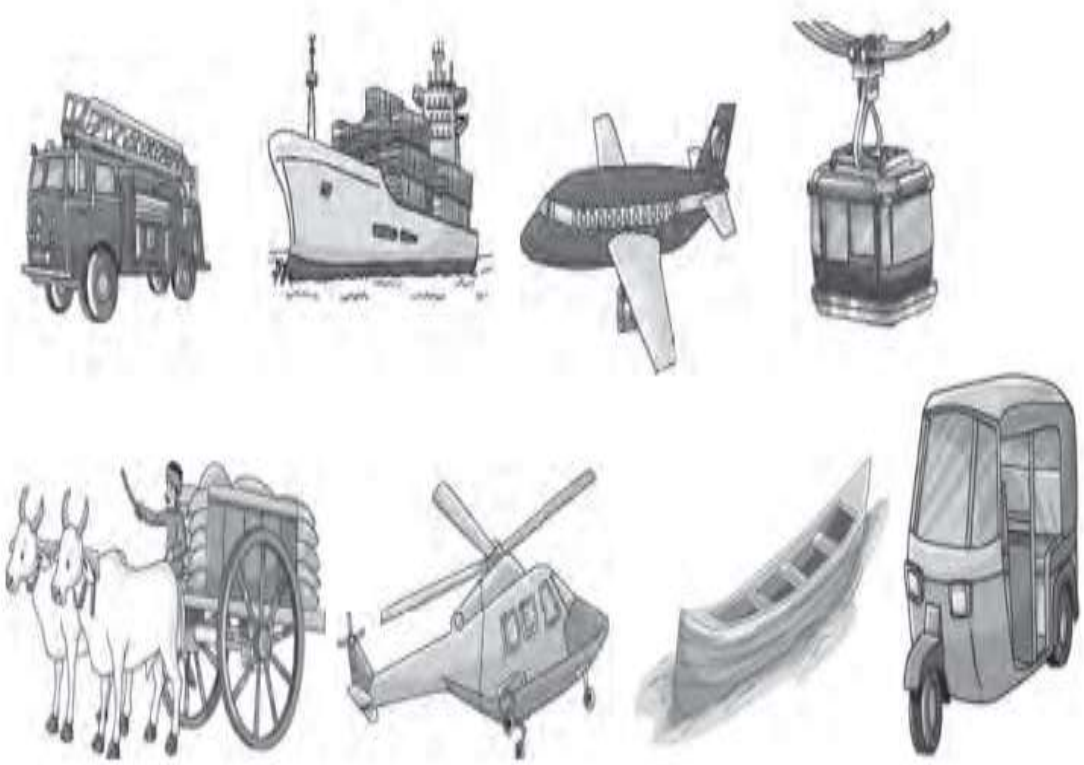

Write the names of the following means of transport in the correct columns. (2 marks)

(cable car, ship, auto, helicopter, boat, aeroplane, bullock cart, fire engine)

Land Transport	Air Transport	Water Transport	Special Vehicles

Remarks:_____ Teacher's Sign:_____

DELHI PUBLIC SCHOOL, GANDHINAGAR

Academic Session: 2024-25

WORKSHEET – 14

(CBE BASED) (10 marks)

Name :_____ **Date : _____**

1.

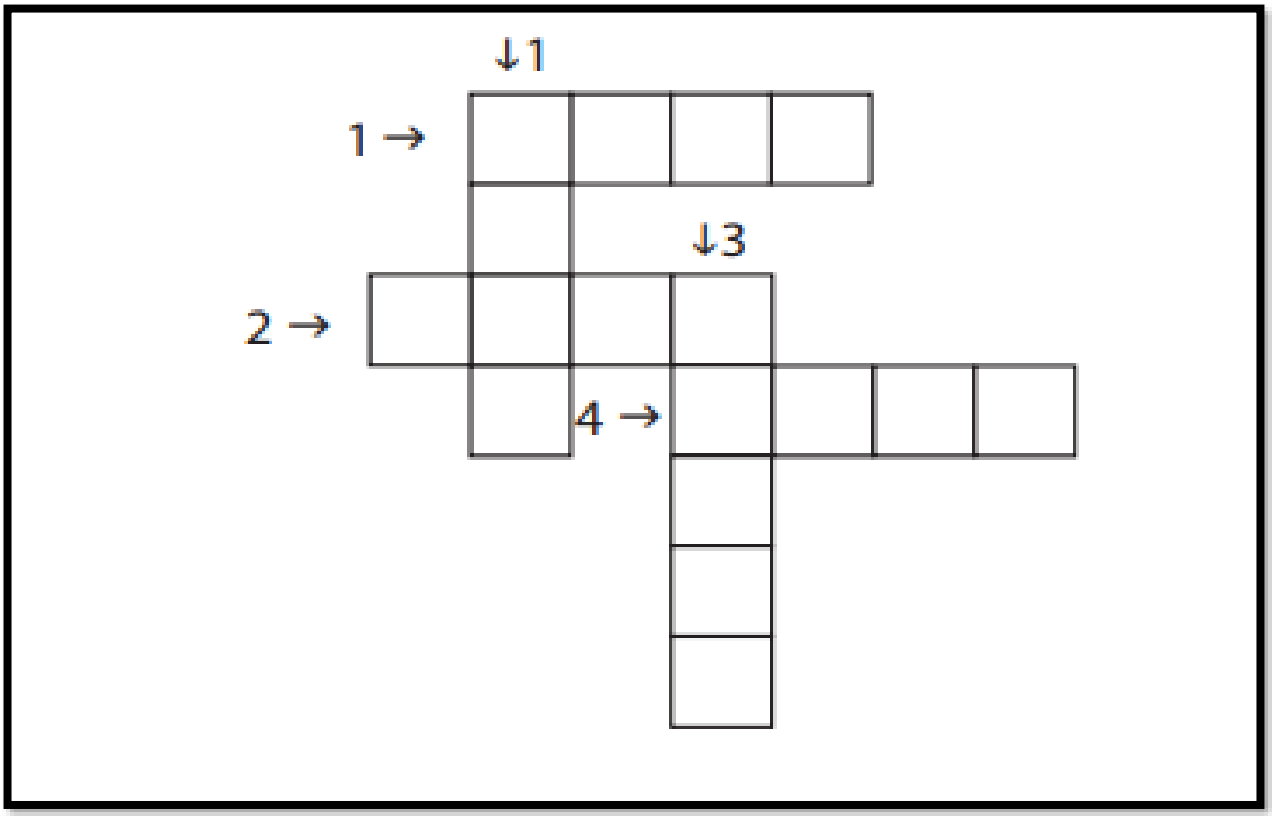

Complete the crossword puzzle using the given hints. **(5 marks)**

ACROSS 1. It carries minerals and water to all parts of the plant.

2. It makes food for the plant.

4. It fixes a plant to the ground and provides support.

DOWN 1. It is the part of a plant that grows into a new plant.

3. It is the fleshy part of a plant that has seeds.

2.

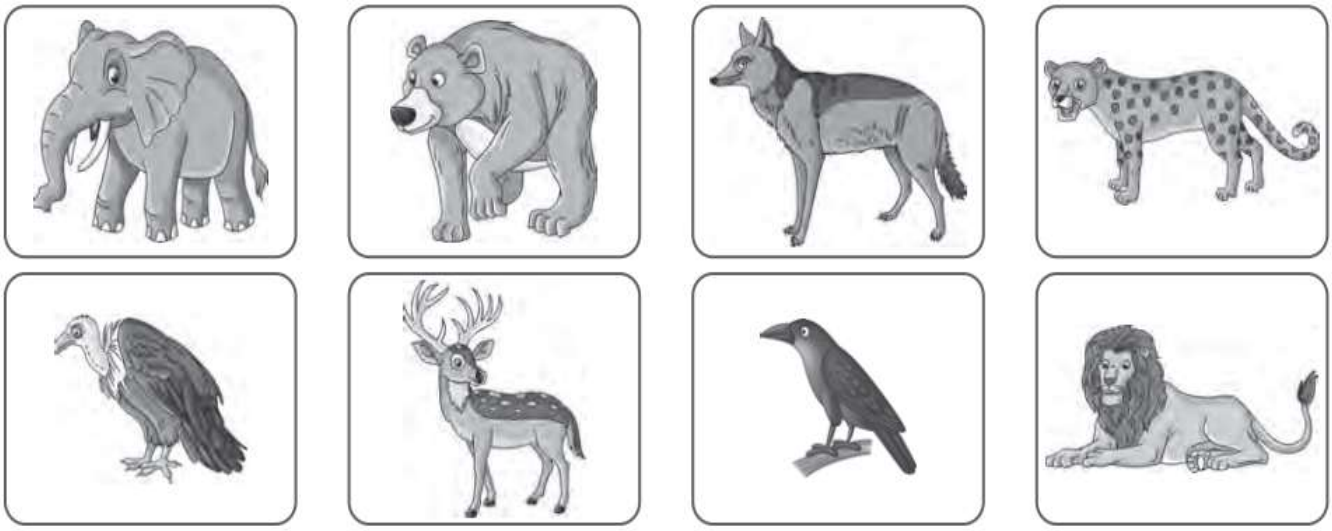

Name and classify the following animals based on the food they eat. (2 marks)

(elephant, bear, jackal, vulture, deer, crow, lion, leopard)

Herbivores	Carnivores	Omnivores	Scavangers

3. Fill in the blanks. (3 marks)

(leaves, taps, garbage)

1. _____ are called the kitchen of the plants.

2. We should never throw _____ in the water bodies.

3. Close the _____ when they are not in use.

Remarks:_____ **Teacher's Sign:_____**

Delhi Public School, Gandhinagar (2025-26)

Class: II	EVS Model Paper P.T-2	Date:
Time: 1 hour		M. Marks:

Name:_____Sec:_____Roll No: _____

I. Choose the correct option.(CBE BASED) **(10 marks)**

1. Denny and his family are going to their relatives in December to celebrate_____

a) Eid-ul-fitr b) Christmas

c) Diwali d) Holis

2. If Rani wants to travel from Gandhinagar to Delhi by bus, who will help her to reach bybus?

a) plumber b) mason

c) carpenter d) bus driver

3.

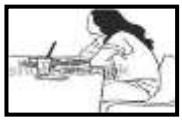

Hiya is going to have dinner with her family. She will go to a _____for the dinner.

a) auto stand b) playground

c) restaurant d) road

4.

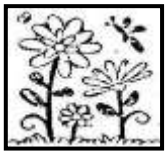

Ram loves to see butterflies. Where can he see them?

a) in the garden b) in the shop

c) in the bank d) in the bus stop

5. Madhav is flying a kite, suddenly the wind blows very fast. Very strong wind are called _____.

a) breeze b) storm

c) gale d) rain

6. I am from Tamil Nadu and we celebrate Pongal to thank the_____.

a) Ganesh God b) Sun God

c) Lakshmi Goddess d) Durga Goddess

7. My friends and I are cleaning the garden by picking up the leaves fallen from trees.Leaves are a part of_____.

a) root b) soil

c) flower d) plant

8. Unscramble the words given below to get the word of the animal which eats the flesh of other animals - GERTI

a) LION b) RABBIT

c) TIGER d) COW

9. I am a National festival of India. I fall on 15th August every year. Who am I?

a) Diwali b) Independence Day

c) Gandhi Jayanti d) Republic Day

10. To post a letter and get some stamps, Aman will go to the_____.

a) airport b) shop

c) garden d) post office

II. Fill in the blanks. (3 marks)

(carpenter, Assam, Submarines)

1. _____ are used by the soldiers to travel under water.

2. A _____makes furniture.

3. Bihu is celebrated by the people of _____.

III. Write True or False for the following statements. (1 mark)

1. We use air transport to travel under water._____.

2. Onam is celebrated in West Bengal. _____.

III. Give two examples. (2 marks)

1. Our helpers.

Ans. A) _____ B) _____

2. Religious festivals.

Ans. A) _____ B) _____

IV. Answer the following questions. (2 marks)

1. When do we celebrate harvest festivals?

Ans. _____

_____

3. What is the work of a barber?

Ans. _____

_____

IV. Draw, label and colour the following. (2 marks)

1. Any one festival. 2. Any one tool used by a barber.

Remarks:_____ **Teacher's Sign:_____**

Delhi Public School, Gandhinagar

Annual Examination (2025-26)

Class: II	EVS Model Paper for Annual Examination	Date:
Time: 2 hours		M.Marks: 40

Name: _____Sec:_____Roll No.: ____

Q-1. Choose the correct options: (20x1=20)

1. Moving air is called_____.

a) wind b) rain c) river

2.

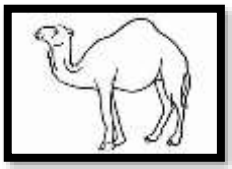

Which of the following animals is used for carrying loads?

a) Monkey b) Camel c) Cow

3. Which of the following is not a source of water?

a) 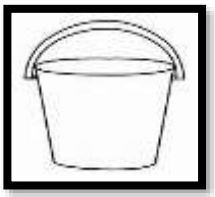

b) 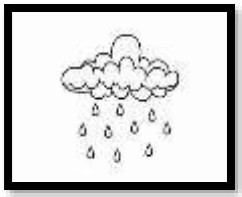

c) 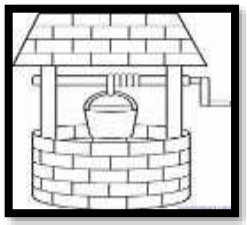

4. An_____ is used to take sick people to a hospital.

a) ambulance b) fire engine c) cable car

5. The plants with thin green and soft stem are called _____.

a) herbs b) trees c) shrubs

6. The direction that face each other are called _____ .

a) opposite direction b) map c) communication

7. We add _____to add taste, aroma and colours to the food.

a) spices b) water c) salt

8. A rabbit's hole is called_____.

a) shed b) kennel c) burrow

9. We need _____to breathe.

a) water b) air c) sand

10. We should drink _____water to remain fit and healthy.

a) dirty b) clean c) salt

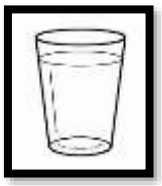

11. We can make the air around us clean by _____.

a) planting more trees

b) cooking

c) studying

12. When air moves at a very high speed, it is called a _____.

a) storm b) river c) ocean

13. Some insects and birds fly in the air with the help of their_____.

a) 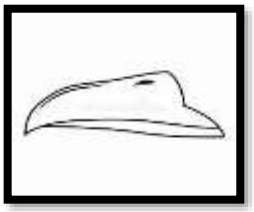

b) 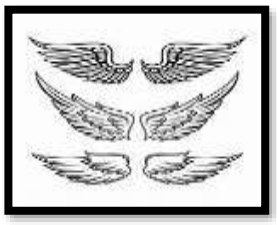

c) 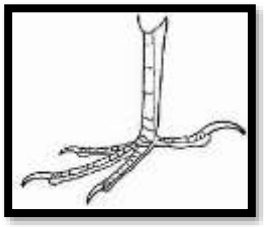

14. Animals that eat both flesh of other animals and plants are called_____.

a) omnivores b) carnivores c) herbivores

15. _____is made from dry leaves.

a) Compost b) rubber c) gum

16. Some water seeps into the ground. They are called _____

a) ground water b) sea c) river

17. Plants need water for making food by _____.

a) photosynthesis b) air c) cooker

18. Animals like sheep, goats and rabbits have soft hair on their body called_____.

a) fur b) fir c) leg

19. We get paper from the pulp of _____tree.

a) mango b) neem c) bamboo

20. Trains that carry people are called _____.

a) goods train b) passenger train c) bullock cart.

Q-2. Fill in the blanks. **(6x½=3)**

1. _____(stem/leaves) are called the kitchen of the plants.

2. We should never throw_____in the water bodies. (garbage/water)

3.We can easily fly kites on a _____ day. (windy/calm)

4. A train has many _____.(ships/coaches)

5. Wild animals live in _____.(farm/ forest)

6. _____are used to produce electricity. (Air/Soil)

Q-3. Write True or False for the following statements: **(4x½=2)**

1. Close the tap when they are not in use. _____

2. Shrubs are bigger than the trees. _____

3. Air can blow in any direction. _____

4. A fire engine is used to put out fires. _____

Q-4. Give two examples for the following. **(6x½=3)**

1. Any two special vehicles.

a._____b. _____

2. Any two different means of communication.

a._____b. _____

3. Any two example of omnivores.

a._____b. _____

Q-5. Who am I? **(6x½=3)**

1. I am a product obtained from milk.

Ans._____

2. I am the air that blows gently.

Ans._____

3. I am the soft hair on the animals like sheep, goat, rabbit and yak.

Ans._____

Q-6. Answer the following questions. **(5x1=5)**

1. How can tap water be cleaned at home?

Ans._____

_____

2. How can we know the direction of a wind?

Ans._____

_____

3. Why can't we keep wild animals at home?

Ans._____

_____

4. What do engines of vehicles use to run on the road?

Ans._____

_____

5. What are the functions of roots of a plant?

Ans. _____

_____

Q-7. Draw, label and colour the following. (4x1=4)

1. Any two sources of water.
2. Any two plants from which we get oil.

Remarks:_____ **Teacher's Sign:_____**