Delhi Public School, Gandhinagar

Academic Session (2025-26)

CLASS I

Done by-Raavi Talreja

Subject:

Mathematics

Month:

June

Delhi Public School, Gandhinagar
Maths Sample Work
Session 2025-26

CHAPTER - 3

Subtraction up to 99

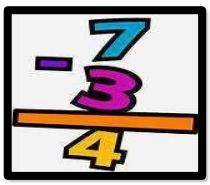

Concepts :

- Observe pictures and subtract numbers vertically
- Subtract numbers using number line
- Understand subtraction facts
- Solve word problems

NOTE BOOK WORK

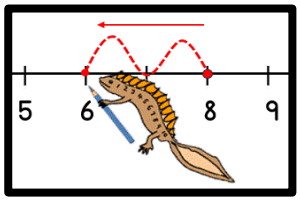

Ex.A Subtract the numbers on the number line:-

i)

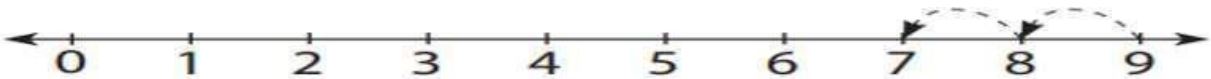

9 – 2 = 7

ii)

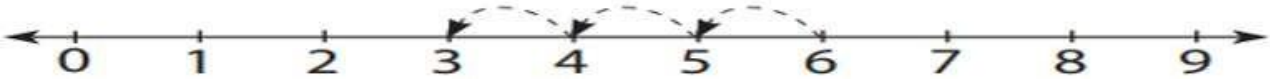

6 – 3 = 3

Ex.B Subtract the following

	T	O
	1	8
-		5
	1	3

	T	O
	1	8
-		1
	1	7

	T	O
	1	7
-		2
	1	5

	T	O
	1	9
-		7
	1	2

	T	O
	1	5
-		5
	1	0

	T	O
	1	6
-		5
	1	1

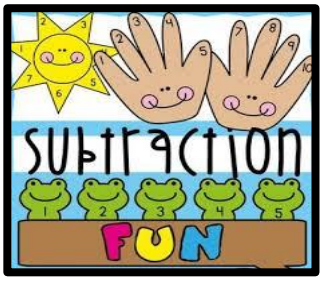

CBE (Written)

Text Book Page Number 33

There were 4 hungry rabbits. We gave them 10 carrots each. Each rabbit ate some carrots. Find the number of carrots left uneaten by each rabbit. One has been done for you.

1. I eat 3. 0 1 2 3 4 5 6 7 8 9 10 — 10 − 3 = 7
2. I eat 5. 0 1 2 3 4 5 6 7 8 9 10 — 10 − 5 = 5
3. I eat 4. 0 1 2 3 4 5 6 7 8 9 10 — 10 − 4 = 6
4. I eat 7. 0 1 2 3 4 5 6 7 8 9 10 — 10 − 7 = 3

CBE (Observation)

Text Book Page Number 36

Let us know more about traffic-light colours. Colour the balloons as per the colour of answers.

12 15 10

Why is it important to follow the traffic signals?

1. 15 − 3 =
2. 19 − 4 =
3. 12 − 2 =
4. 18 − 6 =
5. 15 − 5 =
6. 16 − 1 =

Answers:

1. 15 − 3 = Colour: Yellow	2. 19 − 4 = Colour: Red	3. 12 − 2 = Colour: Green
4. 18 − 6 = Colour: Yellow	5. 15 − 5 = Colour: Green	6. 16 − 1 = Colour: Red

CBE (Oral)

Text Book Page Number 39

Look at the two pictures and answer the following questions.

Wild Animals

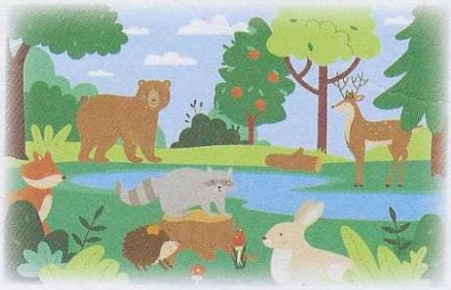

Farm Animals

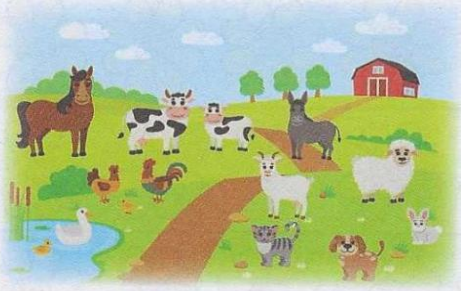

1. How many more farm animals are there than the wild animals?
2. Why do you think wild animals are important? ×
3. Can we protect wild animals by planting trees?
4. Which is your favourite animal?

Answers:

1. 7 more 3. Yes 4. It may vary

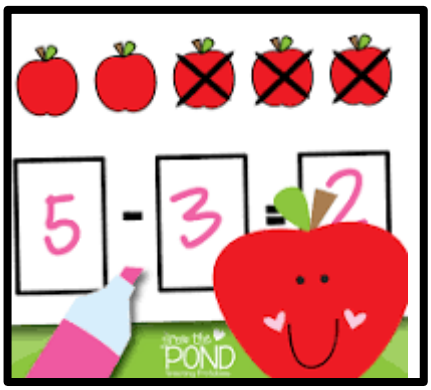

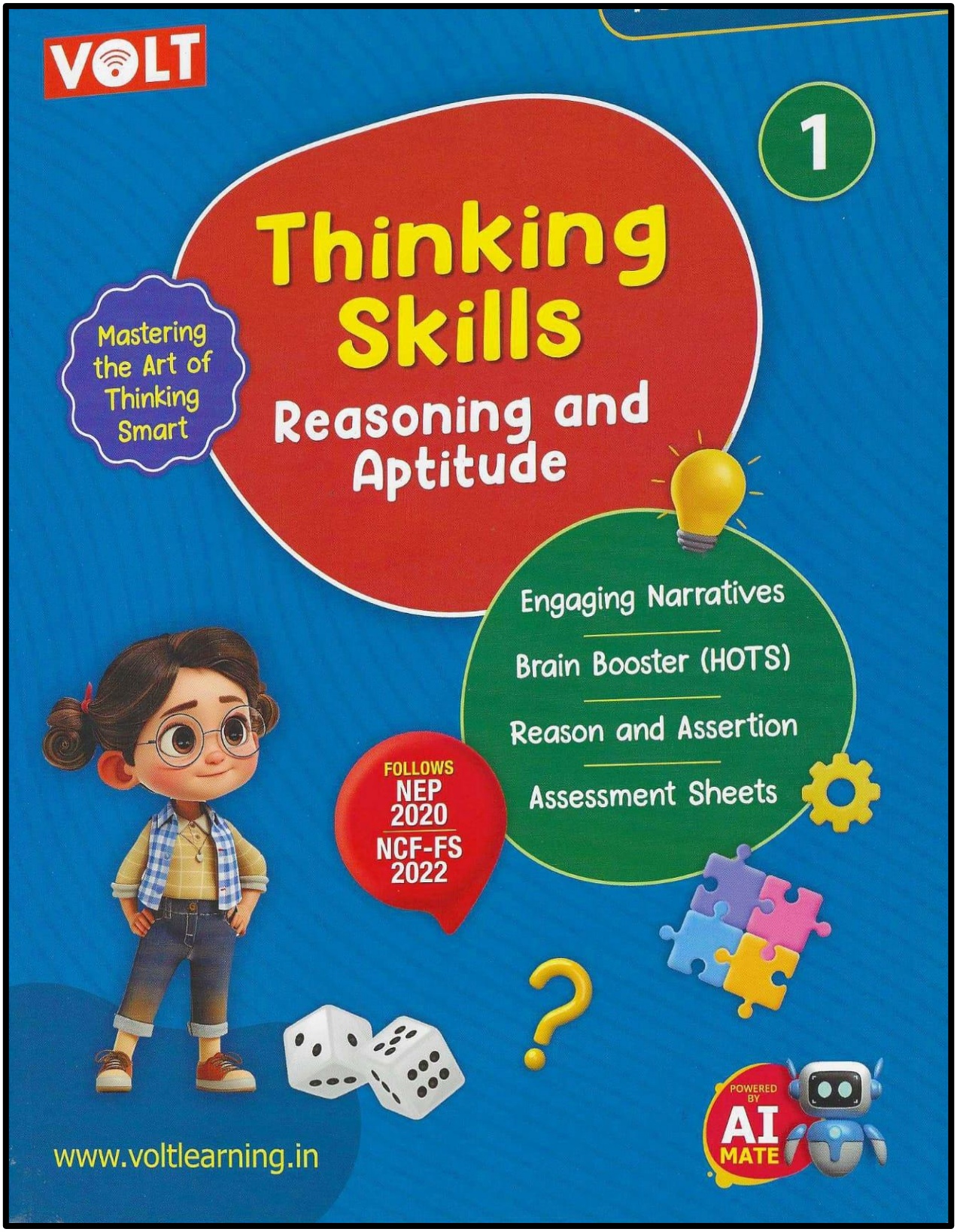
VOLT
1
Thinking Skills
Reasoning and Aptitude
Mastering the Art of Thinking Smart
Engaging Narratives
Brain Booster (HOTS)
Reason and Assertion
Assessment Sheets
FOLLOWS
NEP 2020
NCF-FS 2022
POWERED BY
AI MATE
www.voltlearning.in

CHAPTER - 6

ANALOGY

Text Book Page Number 62 & 63

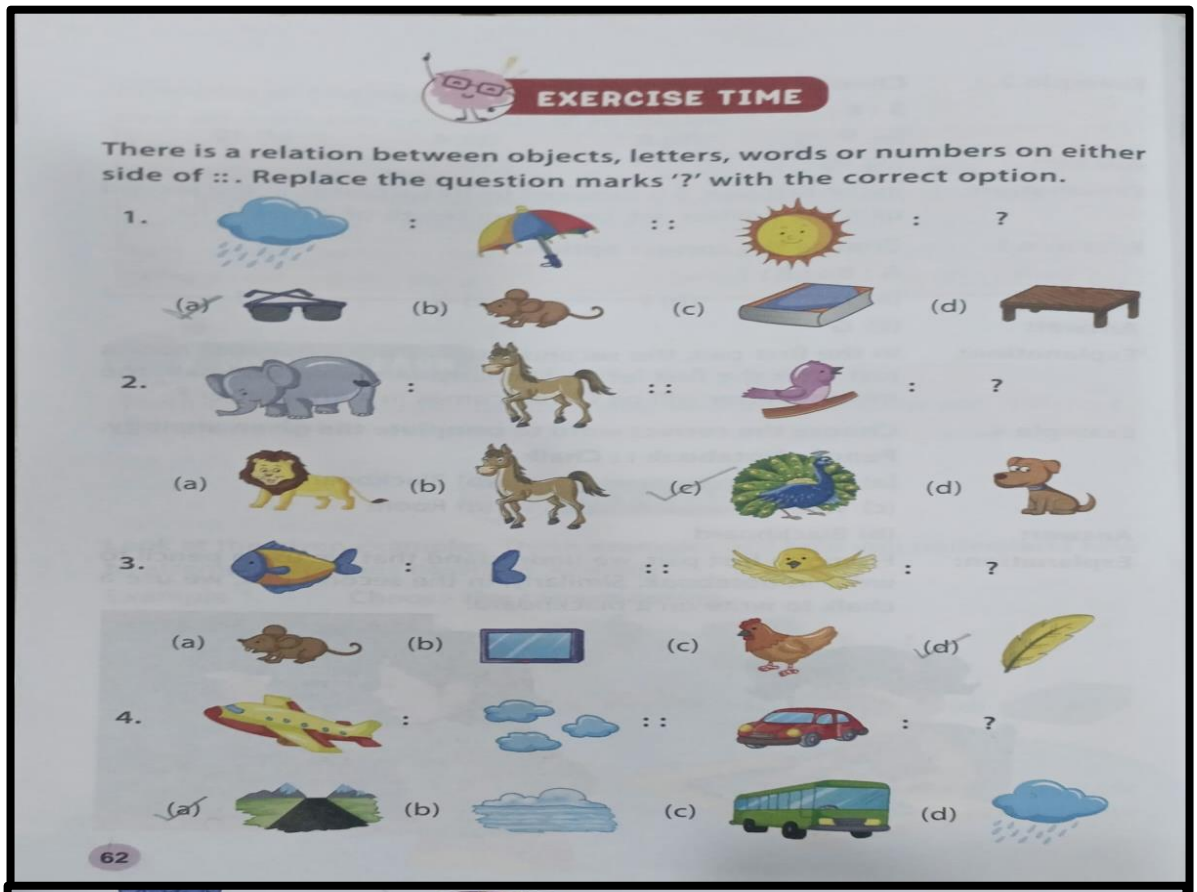

EXERCISE TIME

There is a relation between objects, letters, words or numbers on either side of ::. Replace the question marks '?' with the correct option.

1. : :: : ?
   (a) (b) (c) (d)
2. : :: : ?
   (a) (b) (c) (d)
3. : :: : ?
   (a) (b) (c) (d)
4. : :: : ?
   (a) (b) (c) (d)

62

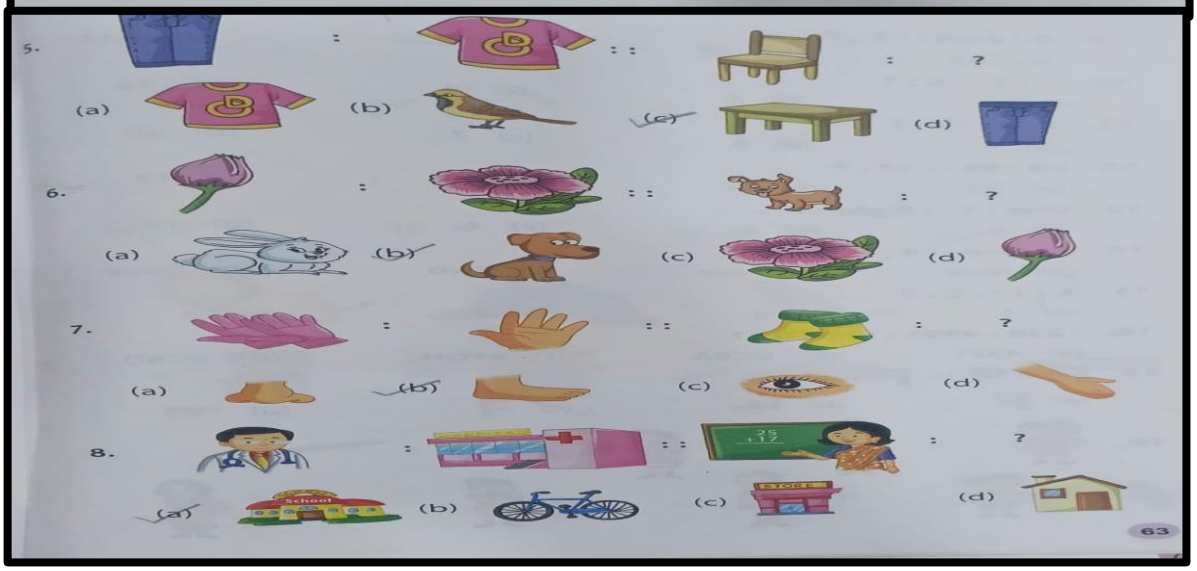

5. : :: : ?
   (a) (b) (c) (d)
6. : :: : ?
   (a) (b) (c) (d)
7. : :: : ?
   (a) (b) (c) (d)
8. : :: : ?
   (a) (b) (c) (d)

63

Text Book Page Number 64 & 65

9. A : AAA : : Z : ?
(a) AA (b) ZZ (c) ZZZ (d) AAA

10. 1 : 3 : : 5 : ?
(a) 7 (b) 6 (c) 4 (d) 10

11. 7 : 4 : : 9 : ?
(a) 6 (b) 8 (c) 7 (d) 10

12. 69 : 96 : : 17 : ?
(a) 69 (b) 96 (c) 71 (d) 17

13. One : 1 : : Eight : ?
(a) 6 (b) 8 (c) 4 (d) 10

14. 5 : Five : : 9 : ?
(a) Nine (b) Four (c) Two (d) Three

15. A : 1 : : C : ?
(a) 1 (b) 4 (c) 2 (d) 3

16. 1234 : 4321 : : ABCD : ?
(a) 4321 (b) DCBA (c) EFGH (d) BCAD

17. P : ꟼ : : F : ?
(a) F (b) ꟻ (c) ꟼ (d) ꟻ

18. 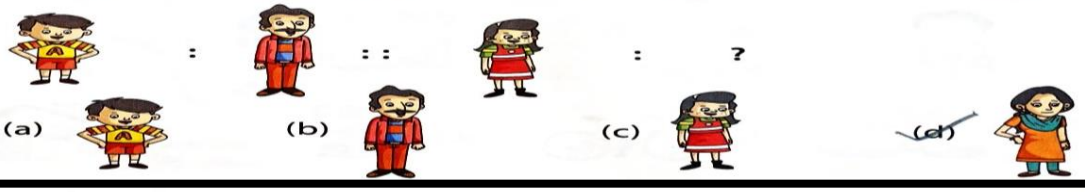
(a) (b) (c) (d)

19. 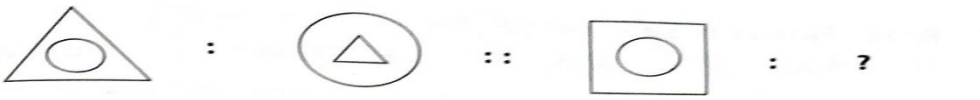
(a) (b) (c) (d)

20. 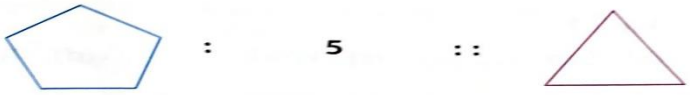
(a) 1 (b) 4 (c) 5 (d) 3

21. 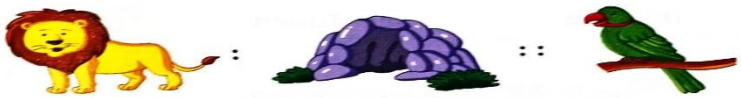
(a) (b) (c) (d)

22. 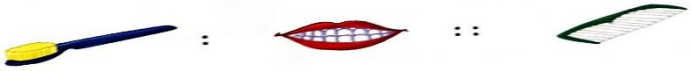
(a) (b) (c) (d)

Text Book Page Number 66

23. Rose : Flower : : Sparrow : ?
(a) Animal (b) Bird (c) Fruit (d) Vegetable

24. Desk : Furniture : : Grapes : ?
(a) Animals (b) Birds (c) Fruits (d) Vegetables

25. January : Month : : Sunday : ?
(a) Animal (b) Monday (c) Day (d) Vegetable

26. Nose : Smell : : Skin : ?
(a) Walk (b) See (c) Work (d) Touch

27. Sky : Blue : : Grass : ?
(a) Tree (b) Blue (c) Green (d) White

28. Movie : Watch : : Song : ?
(a) Listen (b) See (c) Touch (d) Smell

Answers:

1.a 2. c 3. d 4.a 5. c 6.b 7. b 8.a 9. c 10.a

11.a 12.c 13.b 14.a 15.d 16.b 17.c 18.d 19.b 20.d

21.c 22.d 23.b 24.c 25.c 26.d 27.c 28.a

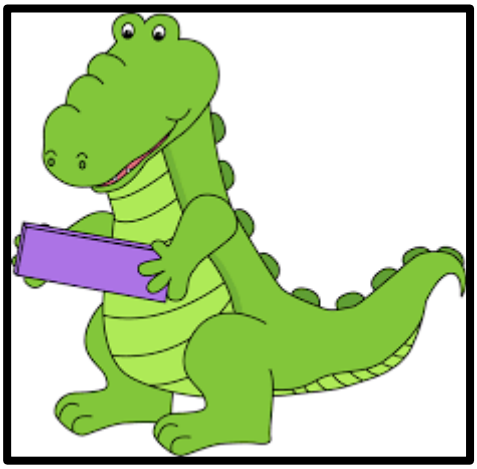

Delhi Public School, Gandhinagar

Class-I

Maths Sample book work
Done by-Srikala Singh
Session -2025-26

Month- April & May

Delhi Public School, Gandhinagar
Maths Sample book work
Session 2025-26

Topic : Revision

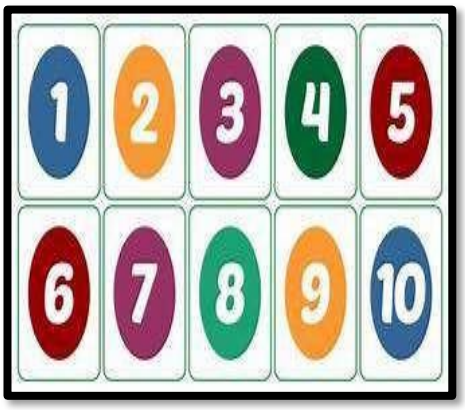

Concepts :-

- Identification of digits
- Counting of 1-10
- Writing of 1-10
- Concept of Tens and Ones

Note book work

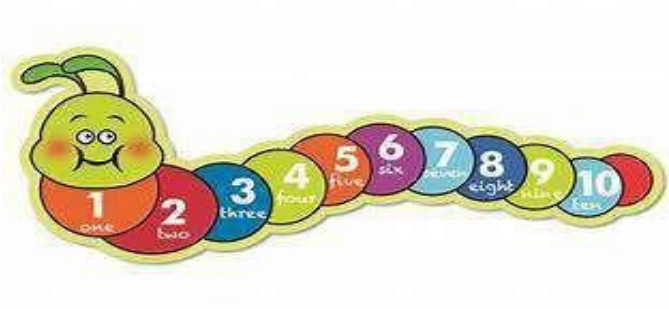

- **Numbers 1 to 10**

T	O
	1
	2
	3
	4
	5
	6
	7
	8
	9
1	0

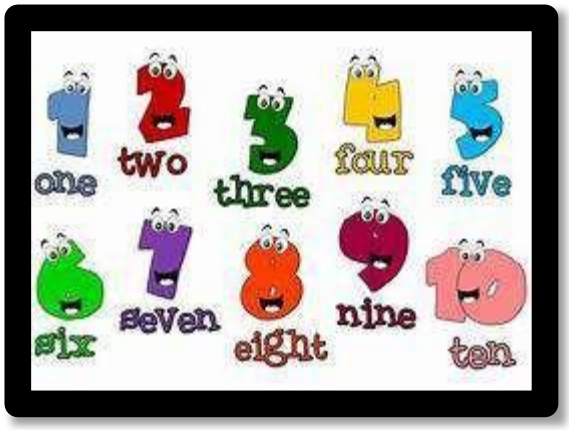

- **Write Number Names.**

T	O	
	1	One
	2	Two
	3	Three
	4	Four
	5	Five
	6	Six
	7	Seven
	8	Eight
	9	Nine
1	0	Ten

Topic : L-1 Numbers up to 20

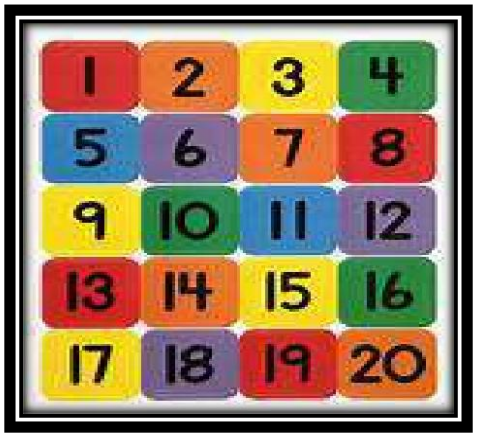

Concepts :-

- Counting numbers from 1-20
- Comparison of numbers
- Ordering numbers
- Backward counting

Textual Exercise on text book from page no 2- 14

Note book work

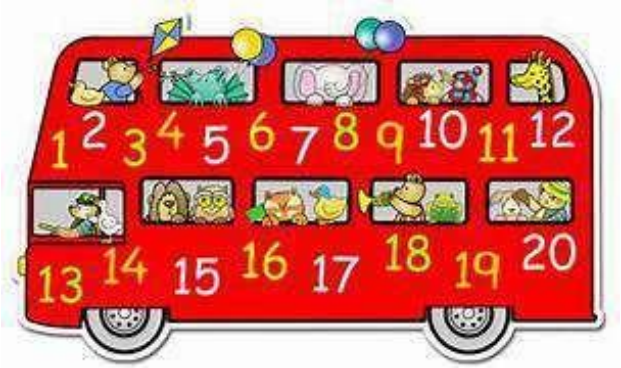

- **Write Number Names. (11-20)**

T	O	
1	1	Eleven
1	2	Twelve
1	3	Thirteen
1	4	Fourteen
1	5	Fifteen
1	6	Sixteen
1	7	Seventeen
1	8	Eighteen
1	9	Nineteen
2	0	Twenty

Notebook work

- **Numbers 11-20 (Tens and Ones)**

T	O				
1	1	1	Ten	1	One
1	2	1	Ten	2	Ones
1	3	1	Ten	3	Ones
1	4	1	Ten	4	Ones
1	5	1	Ten	5	Ones
1	6	1	Ten	6	Ones
1	7	1	Ten	7	Ones
1	8	1	Ten	8	Ones
1	9	1	Ten	9	Ones
2	0	2	Tens	0	Ones

A. Write the number names for the following.

T	O	
0	**5**	Five
0	**8**	Eight
1	**4**	Fourteen
2	**0**	Twenty

B. Write the numbers for the given number names.

	T	O
Thirteen	**1**	**3**
Nineteen	**1**	**9**
Eleven	**1**	**1**
Fifteen	**1**	**5**

C. Write before number.

4	5
9	10
12	13
18	19

D. Write after numb

6	7
10	11
14	15
19	20

E. Write between number.

4	5	6
9	10	11
13	14	15
18	19	20

F. <u>Arrange the numbers from smallest to greatest.</u>

a.

19	**10**	**09**

Ans.

09	**10**	**19**

b.

11	**17**	**12**

Ans.

11	**12**	**17**

G. <u>Arrange the numbers from biggest to smallest.</u>

9	**7**	**14**

Ans

b.

14	**9**	**7**

15	18	6

Ans

18	15	6

CBE (Written)

Q1. Which number has 0 at ones and 2 at its tens place?

A1. 20 (Twenty)

CBE (Oral)

Q1. Ask the age of your cousins. Is your age greater than less than or equal to their age?

A1. Open Ended Answer

CBE (Observation)

Q1. How many planets are there in Solar System?

A1. 8(Eight)

Topic : L-2 Addition up to 20

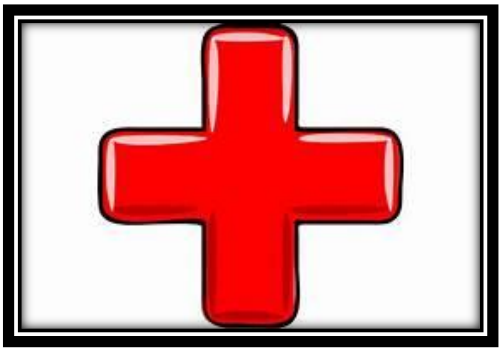

Concepts :-

- **Introduction to addition**
- **Addition on the number strip**
- **Addition by counting forward**
- **Adding 1-digit and 2-digit numbers**

Textual Exercise on text book from page no 17- 29

Note book work

A. Complete the number bonds

1.

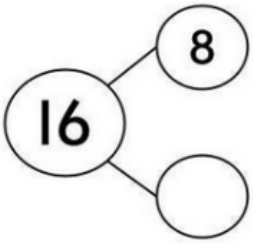

2.

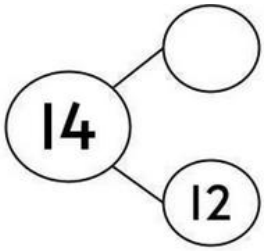

3.

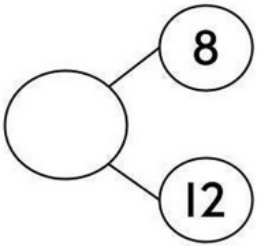

4.

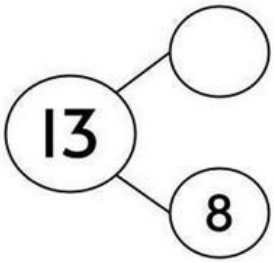

B. Count and write

a.	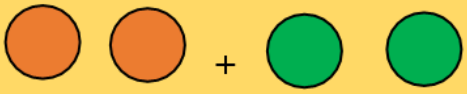	2 + 2 = 4
b.	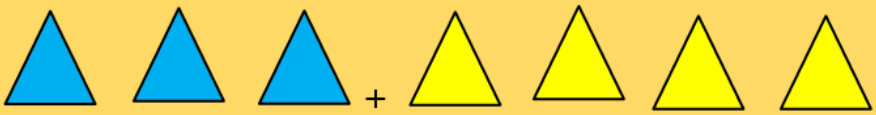	3 + 4 =7
c.	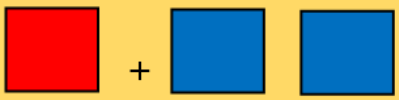	1 + 2 =3

c.

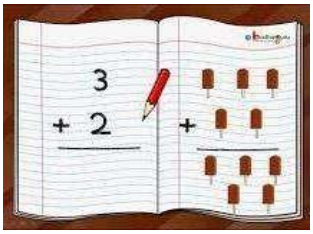

Add the following

	T	O
	1	8
+		1
	1	**9**

	T	O
		3
+		5
		8

	T	O
	1	3
+		3
	1	**6**

	T	O
	1	2
+		4
	1	**6**

	T	O
	1	0
+		7
	1	**7**

	T	O
		2
+		2
		4

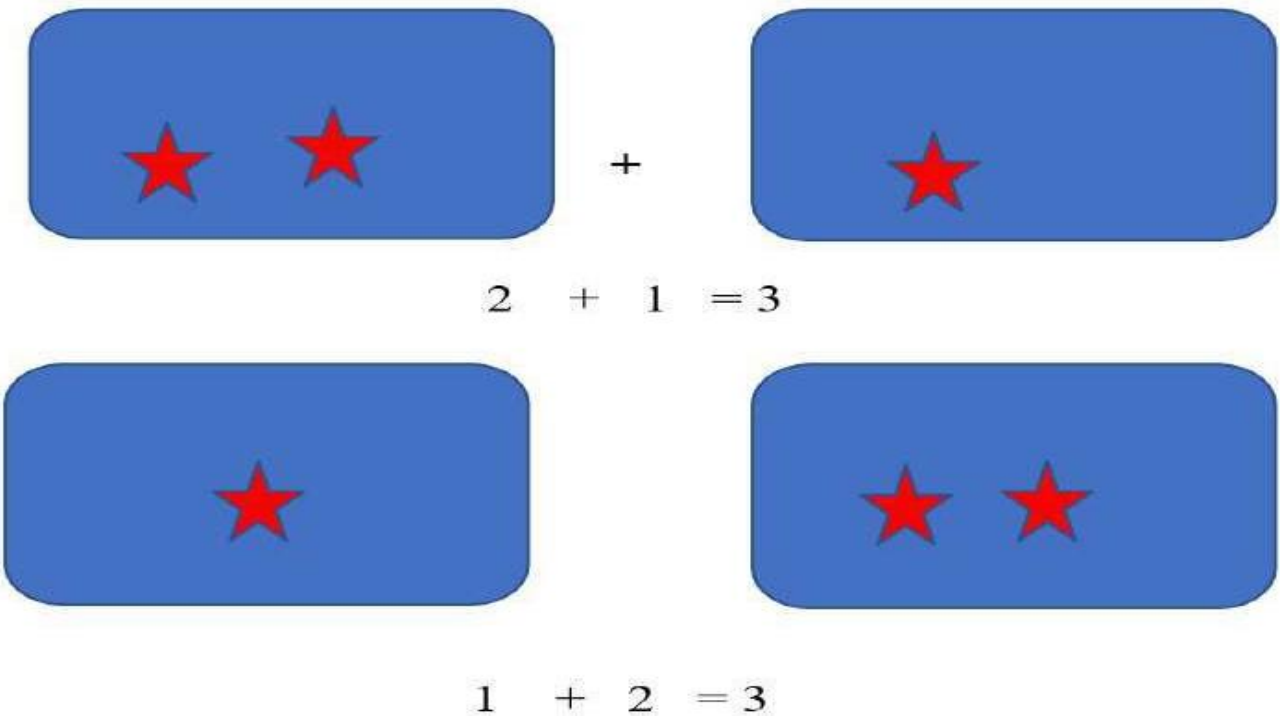

D. Order property in addition (activity)

CBE (Written)

Q1. How much is 15 added to 0?

A1. 15+ 0 = 15

CBE (Oral)

Q1. What will be addition facts of 5?

A1. 5 + 0= 5

4 +1 =5

3 + 2 = 5

2 + 3 = 5

1 + 4 = 5

0 + 5 = 5

CBE (Observation)

Q1. Find the sum of books and notebooks in your bag?

Open ended answer.