Delhi Public School, Gandhinagar

Class-I

Maths Sample book work
Done by-Srikala Singh
Session -2025-26

Month- April & May

Delhi Public School, Gandhinagar
Maths Sample book work
Session 2025-26

Topic : Revision

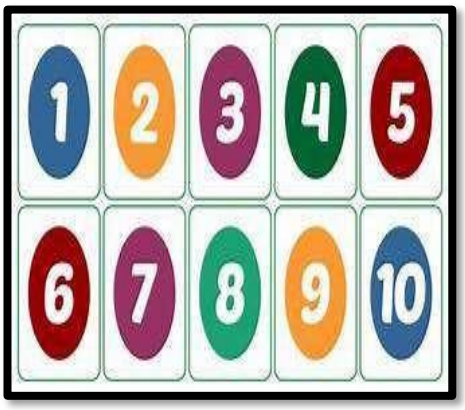

Concepts :-

- Identification of digits
- Counting of 1-10
- Writing of 1-10
- Concept of Tens and Ones

Note book work

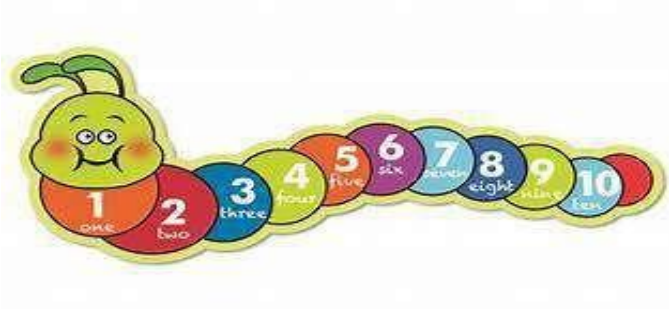

- **Numbers 1 to 10**

T	O
	1
	2
	3
	4
	5
	6
	7
	8
	9
1	0

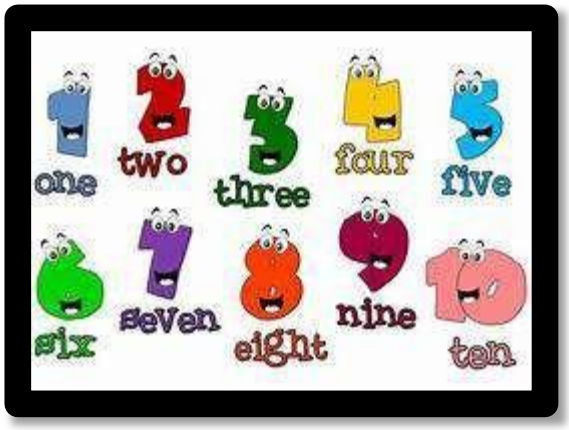

- **Write Number Names.**

T	O	
	1	One
	2	Two
	3	Three
	4	Four
	5	Five
	6	Six
	7	Seven
	8	Eight
	9	Nine
1	0	Ten

Topic : L-1 Numbers up to 20

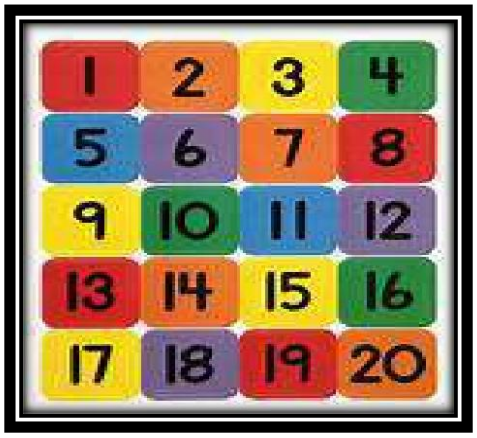

Concepts :-

- Counting numbers from 1-20
- Comparison of numbers
- Ordering numbers
- Backward counting

Textual Exercise on text book from page no 2- 14

Note book work

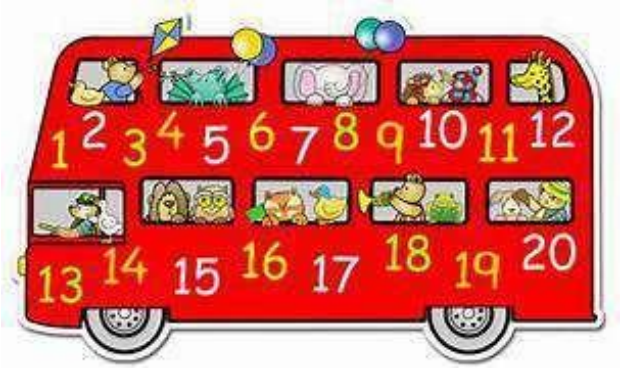

- **Write Number Names. (11-20)**

T	O	
1	1	Eleven
1	2	Twelve
1	3	Thirteen
1	4	Fourteen
1	5	Fifteen
1	6	Sixteen
1	7	Seventeen
1	8	Eighteen
1	9	Nineteen
2	0	Twenty

Notebook work

- **Numbers 11-20 (Tens and Ones)**

T	O				
1	1	1	Ten	1	One
1	2	1	Ten	2	Ones
1	3	1	Ten	3	Ones
1	4	1	Ten	4	Ones
1	5	1	Ten	5	Ones
1	6	1	Ten	6	Ones
1	7	1	Ten	7	Ones
1	8	1	Ten	8	Ones
1	9	1	Ten	9	Ones
2	0	2	Tens	0	Ones

A. Write the number names for the following.

T	O	
0	**5**	Five
0	**8**	Eight
1	**4**	Fourteen
2	**0**	Twenty

B. Write the numbers for the given number names.

	T	O
Thirteen	**1**	**3**
Nineteen	**1**	**9**
Eleven	**1**	**1**
Fifteen	**1**	**5**

C. Write before number.

4	5
9	10
12	13
18	19

D. Write after numb

6	7
10	11
14	15
19	20

E. Write between number.

4	5	6
9	10	11
13	14	15
18	19	20

F. <u>Arrange the numbers from smallest to greatest.</u>

a.

19	**10**	**09**

Ans.

09	**10**	**19**

b.

11	**17**	**12**

Ans.

11	**12**	**17**

G. <u>Arrange the numbers from biggest to smallest.</u>

9	**7**	**14**

Ans

b.

14	**9**	**7**

15	18	6

Ans

18	15	6

CBE (Written)

Q1. Which number has 0 at ones and 2 at its tens place?

A1. 20 (Twenty)

CBE (Oral)

Q1. Ask the age of your cousins. Is your age greater than less than or equal to their age?

A1. Open Ended Answer

CBE (Observation)

Q1. How many planets are there in Solar System?

A1. 8(Eight)

Topic : L-2 Addition up to 20

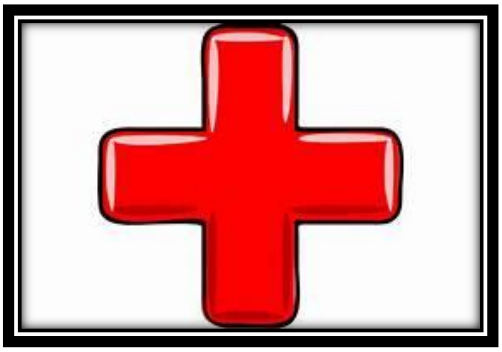

Concepts :-

- **Introduction to addition**
- **Addition on the number strip**
- **Addition by counting forward**
- **Adding 1-digit and 2-digit numbers**

Textual Exercise on text book from page no 17- 29

Note book work

A. Complete the number bonds

1.

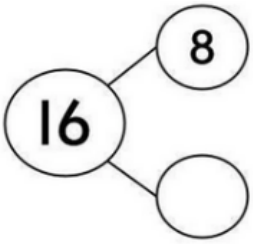

2.

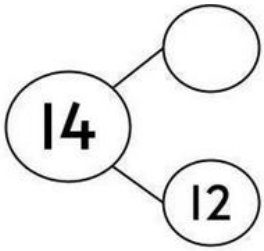

3.

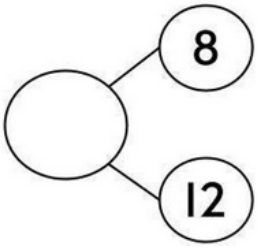

4.

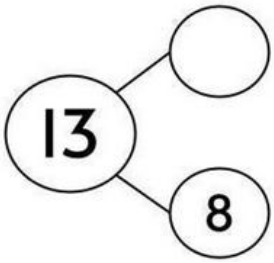

B. Count and write

a.	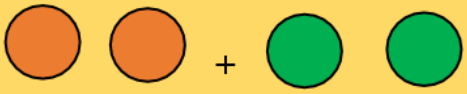	2 + 2 = 4
b.	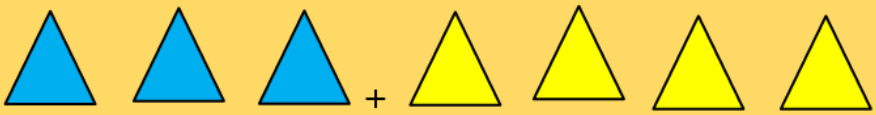	3 + 4 =7
c.	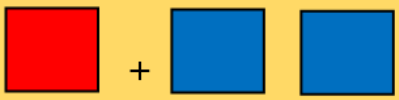	1 + 2 =3

c.

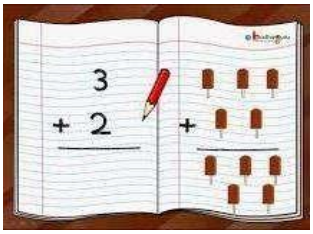

Add the following

	T	O
	1	8
+		1
	1	**9**

	T	O
		3
+		5
		8

	T	O
	1	3
+		3
	1	**6**

	T	O
	1	2
+		4
	1	**6**

	T	O
	1	0
+		7
	1	**7**

	T	O
		2
+		2
		4

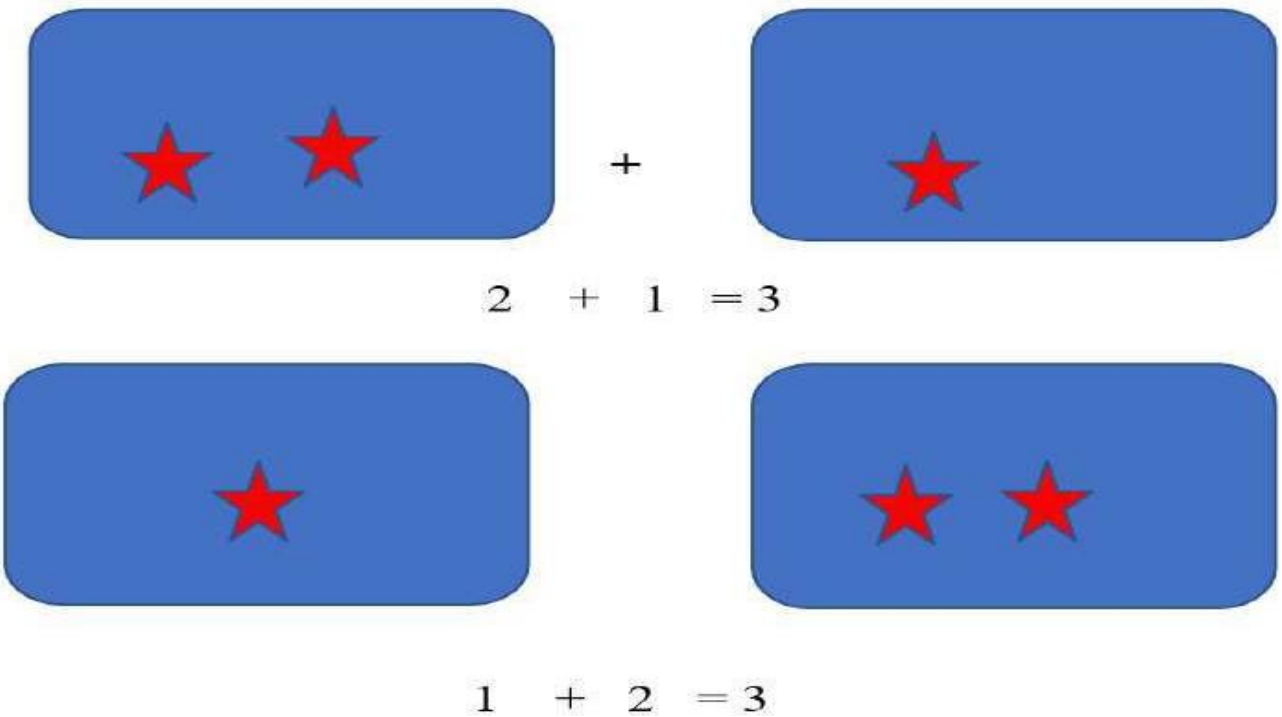

D. Order property in addition (activity)

CBE (Written)

Q1. How much is 15 added to 0?

A1. 15+ 0 = 15

CBE (Oral)

Q1. What will be addition facts of 5?

A1. 5 + 0= 5

4 +1 =5

3 + 2 = 5

2 + 3 = 5

1 + 4 = 5

0 + 5 = 5

CBE (Observation)

Q1. Find the sum of books and notebooks in your bag?

Open ended answer.