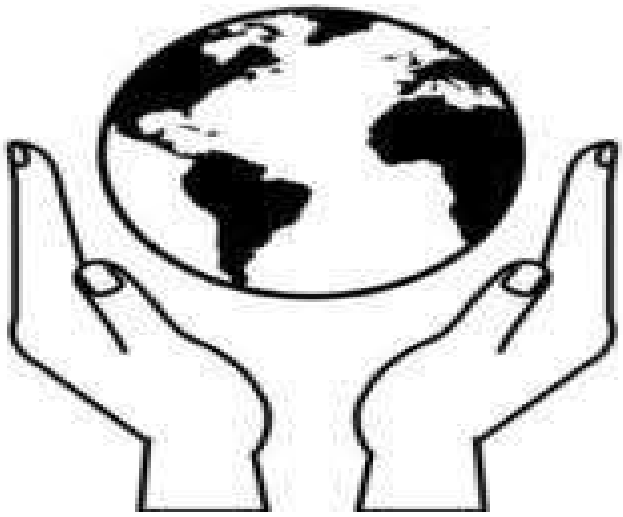

EVS

Student's Buddy

Class - I

Term - I

(Session:- 2022-23)

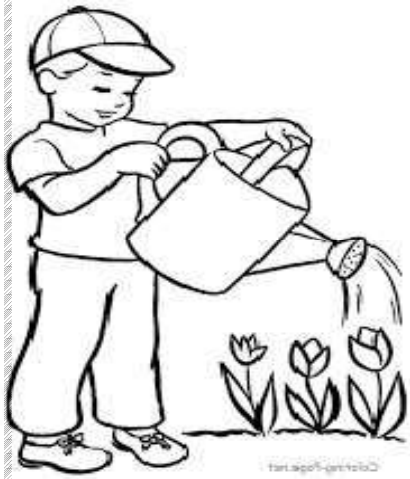

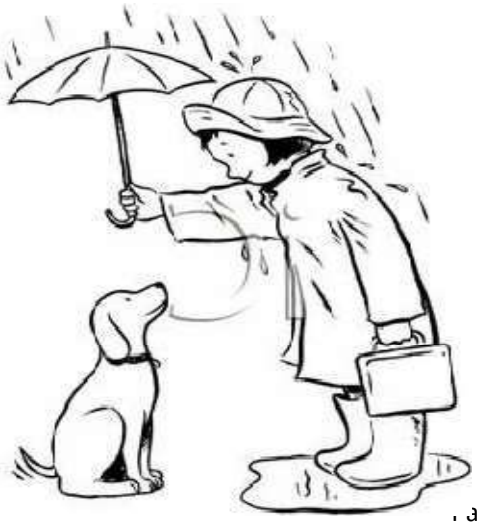

Subject: EVS(Syllabus)

Month	Theme	Topics	Activities
April/ May	I wonder	Ch-1 About Me Ch-2 My Body Ch-3 My Sense Organs	1. "I am unique"-Students will paste their picture and write down their likes and dislikes in the scrapbook. (SEA-1) 2." Good touch & bad touch"- Teacher will explain to the students about good touch and bad touch. 3." Feel the world"- Students will get blind folded and explain the things by sensing them.
June	The world around me	Ch-4 Looking after My Body Ch-5 The Clothes We Wear	1. "Take care"- Students will paste 5 things in the scrapbook which keep us clean. 2. "My colourful day"- Students will wear colourful clothes of their own choice.
July	The world around me	Ch-6 Food We Eat Ch-7 Safety Rules	1. "I come from"- Students will segregate food items in plant food and animal food. (SEA-2) 2. "I am safe"- Students will discuss safety.
PT- I Syllabus Ch-1 About Me (Oral), Ch- 2 My Body, Ch-3 My Sense Organs, Ch-4 Looking after My Body, Ch- 5 The Clothes We Wear			
August	Along with me	Ch-8 My Family Ch-9 We Help One Another Ch-10 We Need Shelter	1. "Thumb printing"- Students will make family pictures by thumb printing in notebooks. 2. "Talk time"- A group discussion about how they help their family. 3. "My house"- Students will make a house with paper collage.
September	Along with me	Ch-11 Rooms in a House	1. "Flash card"- Students will identify the rooms by watching flash cards of different pictures.
Half-Yearly Examination Ch-6 Food We Eat, Ch-7 Safety Rules, Ch-8 My Family, Ch-9 We Help One Another Ch-10 We Need Shelter, Ch-11 Rooms in a House			
October	My country my people	Ch-12 Our Neighbourhood Ch-13 My School	1. " Selfie time"- students will take selfies at 3 neighbourhood places and paste them in a scrap book. 2. "My visit"- Students will visit different parts of the school.
November	My country my people	Ch-14 People Who help Us Ch-15 Festivals Ch-16 Good Manners and Habits	1. "Thank you"- Students will write down the names of 5 people and how they help us.(SEA-3) 2. "I am aware"- students will describe a few lines about any festival. 3. "Golden words"- Role play on golden words
December	Environment friendly	Ch-17 Travelling is Fun Ch-18 The World of Plants Ch-19 The World of Animals	1."T for transport" - Students will do a group discussion about types of transport. 2. "Take me out"- Students will grow mustard plants on wet cotton. 3. "I am alone"- Students will make a group of the same kind of animals according to their habitat. (SEA-4)
PT- II Syllabus Ch-12 Our Neighbourhood Ch-13 My School, Ch-14 People Who help Us, Ch-15 Festivals, Ch-16 Good Manners and Habits, Ch-17 Travelling is Fun			
January	Environment friendly	Ch-20 All about Water Ch-21 Up in the Sky	1. "Have some water' students will arrange a bowl filled with water and keep it for the birds or other animals. 2. " Rainbow"- Students will draw and colour a rainbow.
February	Environment friendly	Ch-22 Earth Activity Ch-23 Weather Activity	1. "Drawing time"- students will draw types of land in their notebook. 2. "Weather report"- students will make a collage of their favourite weather.
Annual Examination Ch-5 The Clothes We Wear, Ch-6 Food We Eat, Ch-18 The World of Plants, Ch-19 The World of Animals, Ch-20 All about Water, Ch-21 Up in the Sky, Ch-22 Earth Activity, Ch-23 Weather Activity			

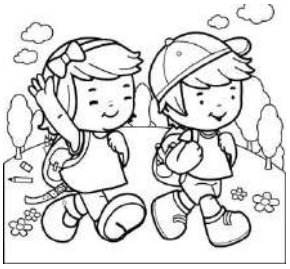

DELHI PUBLIC SCHOOL, GANDHINAGAR
Academic Session: 2022-23
EVS Revision Worksheet

(Theme- I Wonder)
Ch-1(About Me) **Date:_____**

1. **Fill in the blanks:**

   a. My name is_____.
   b. I am a _____(boy/girl).
   c. I am _____years old.
   d. I study in class _____.
   e. The name of my teacher is Ms._____.
   f. The name of my school is _____ _____.

2.Write first letter of your name and colour it neatly:

3.Draw as many candles on this cake as your age:

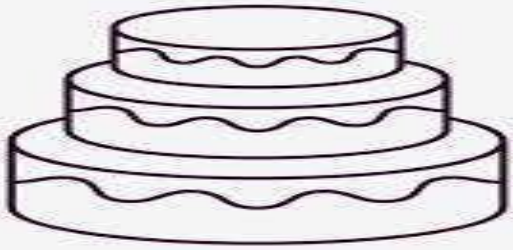

Remarks: **Teacher's sign:**

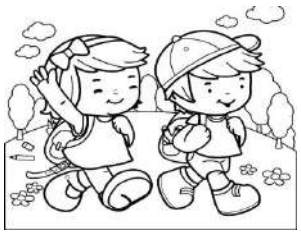

DELHI PUBLIC SCHOOL, GANDHINAGAR

Academic Session: 2022-23
EVS Revision Worksheet

(Theme- I Wonder)
Ch-2 (My Body) **Date:_____**

1. **Match the following:**

a.	We wear a tie around our	**( )**	feet	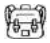	
b.	We hold a bat with our	**( )**	shoulders	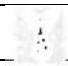	
c.	We carry our bag on our	**( )**	neck	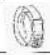	
d.	We wear shoes on our	**( )**	waist	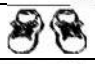	
e.	We wear a belt around our	**( )**	hands	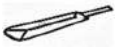	

2. **Colour the correct box with yellow colour:**

a. We have [2] / [1] hands.
b. We have [2] / [10] fingers.
c. We have [1] / [5] nose.
d. We have [5] / [2] eyes.
e. We have [1] / [2] tongue.

3.Complete the face by drawing its different parts:

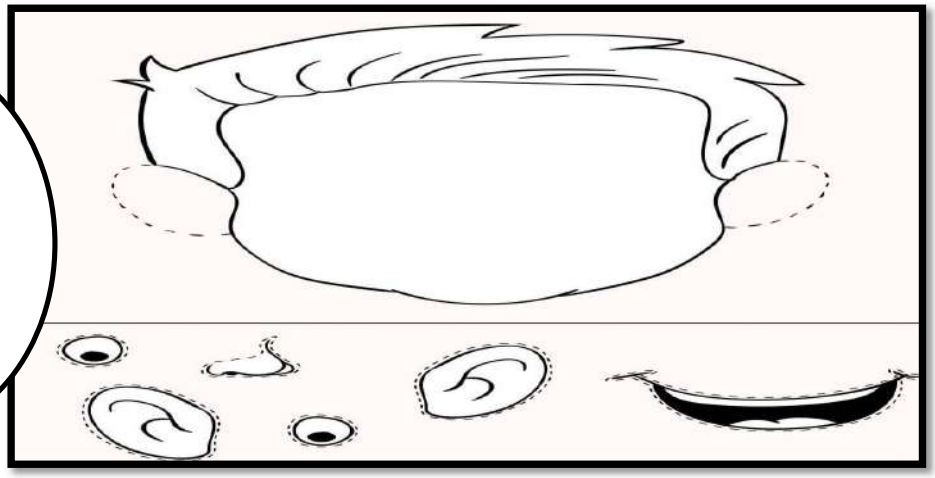

Remarks: **Teacher's sign:**

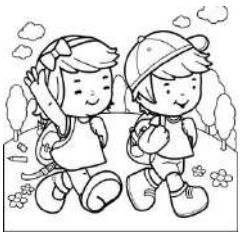

DELHI PUBLIC SCHOOL, GANDHINAGAR

Academic Session: 2022-23

CBE Worksheet

(Theme- I Wonder)

Ch-3 (My Sense Organs) **Date:_____**

1.

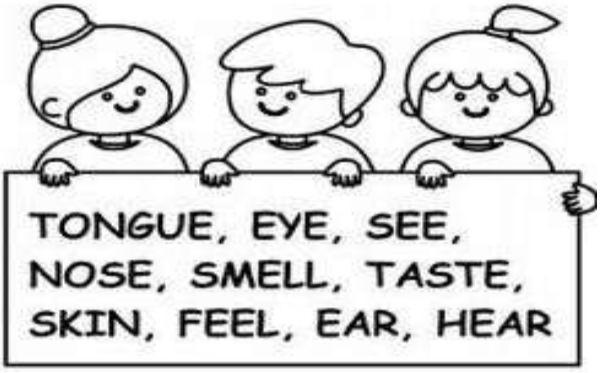

Mona got a word puzzle. Help her to find and colour all the senses and their functions:

E	M	X	C	F	E	T	A	V	J
E	J	X	S	E	M	Z	P	Q	F
A	S	N	E	E	Y	H	E	A	R
R	P	W	E	L	G	Q	I	I	J
W	Y	M	U	Z	P	E	Y	E	Y
Y	S	K	I	N	J	X	E	Y	V
F	U	L	Z	X	S	M	E	L	L
W	T	O	N	G	U	E	H	C	T
M	N	O	S	E	W	L	I	F	Y
X	X	M	M	C	T	A	S	T	E

2. Lata went to her village in summer vacation. She experienced many things there with her sense organs. Help her to draw the sense organs related to the given pictures in each line:

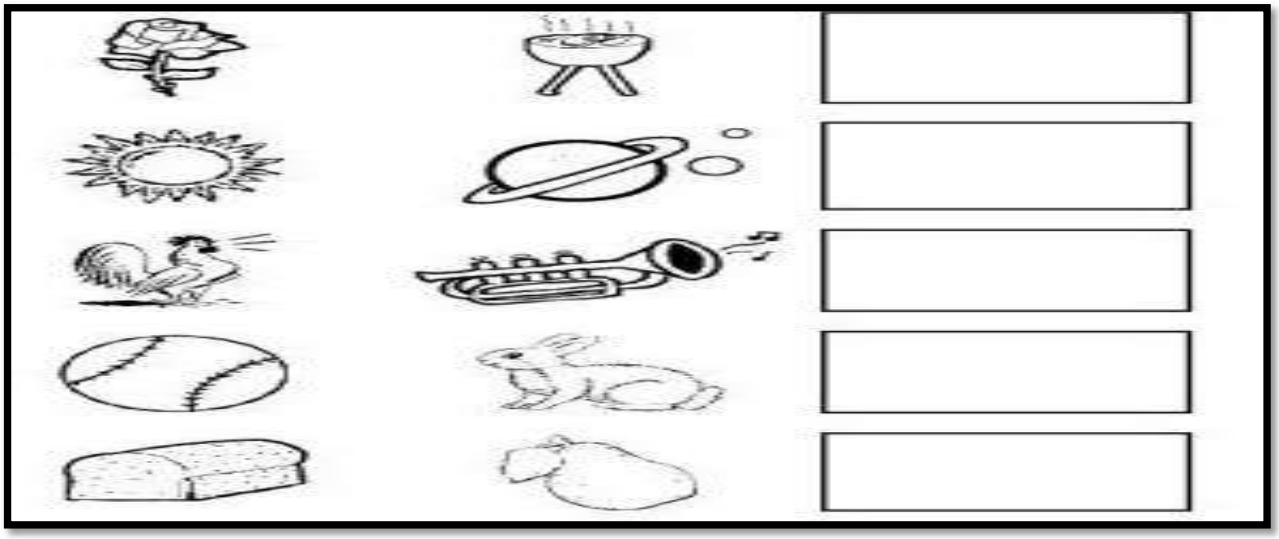

Remarks: **Teacher's sign:**

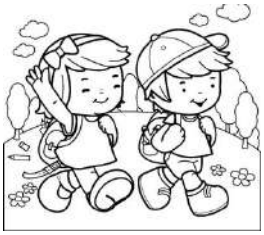

DELHI PUBLIC SCHOOL, GANDHINAGAR

Academic Session: 2022-23

Subject Enrichment Activity /AILWorksheet- 1

(Theme- I Wonder)

Ch-1 (About Me) **Date:_____**

1. **My name is _____.**

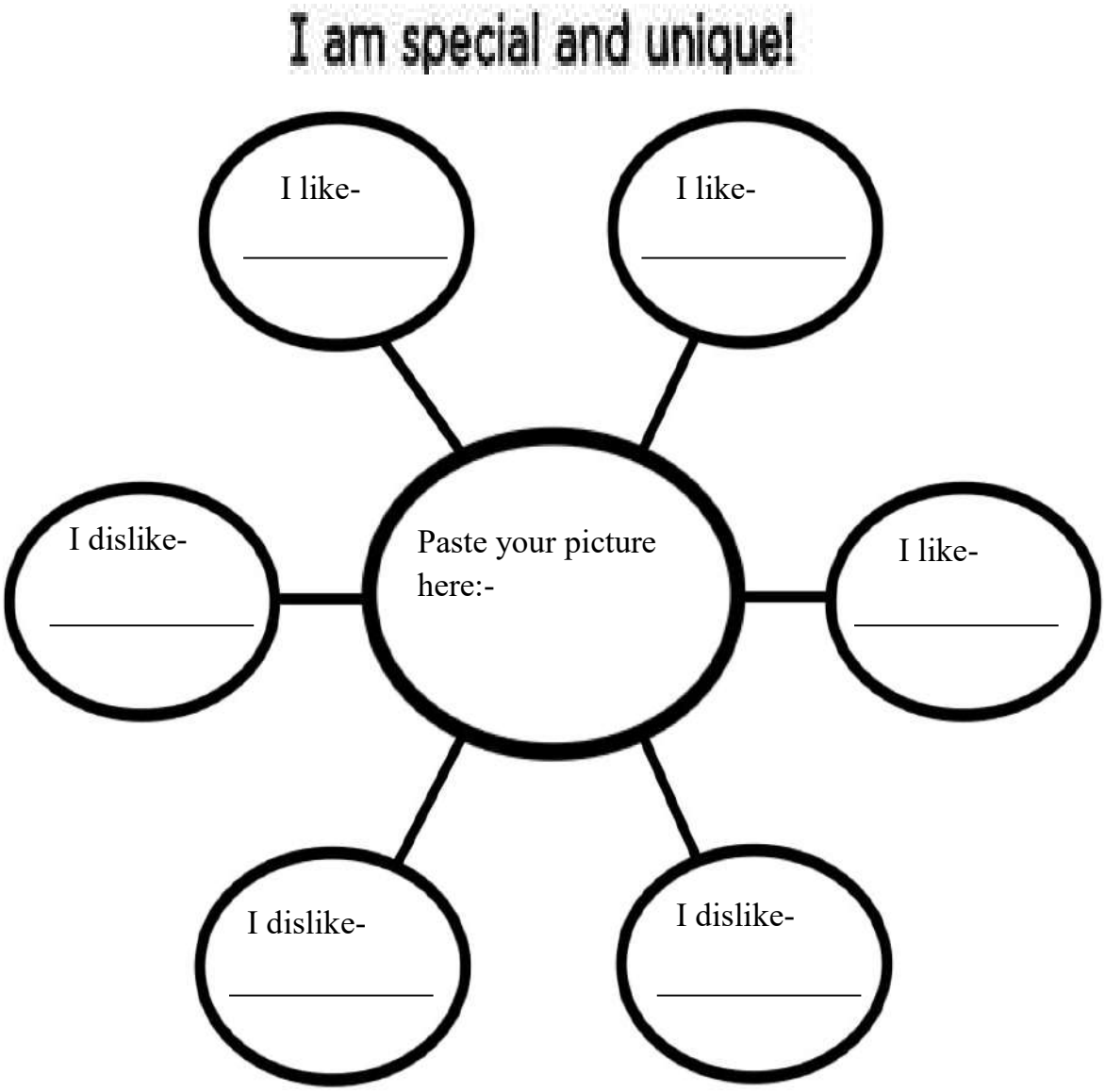

Remarks: **Teacher's sign:**

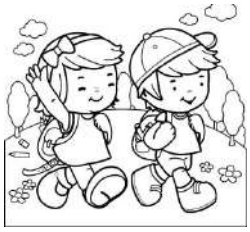

DELHI PUBLIC SCHOOL, GANDHINAGAR
Academic Session: 2022-23
CBE Worksheet

(Theme- The World Around Me)
Ch-4 (Looking after My Body) **Date:_____**

1. **Palak is good in drawing so she drawn the below pictures. Her teacher gave her a clue box and told her to write name of the pictures too:**

nail-cutter, towel, water, tooth paste, comb, soap, tooth brush

a. We use _____ 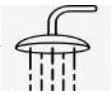 and _____ 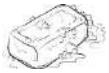
to clean our body.

b. We use _____ 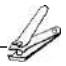 to cut short our nails.

c. We use _____ 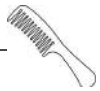 to keep our hair tidy.

d. We use _____ 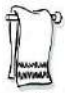 to wipe our body.

e. We use _____ 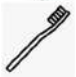 and _____ 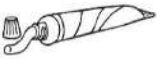 to clean our teeth.

2. **Rohit came to home from the market. Her mother told him to wash his hands to wash out germs. Colour the given picture neatly and say "bye-bye" to germs:**

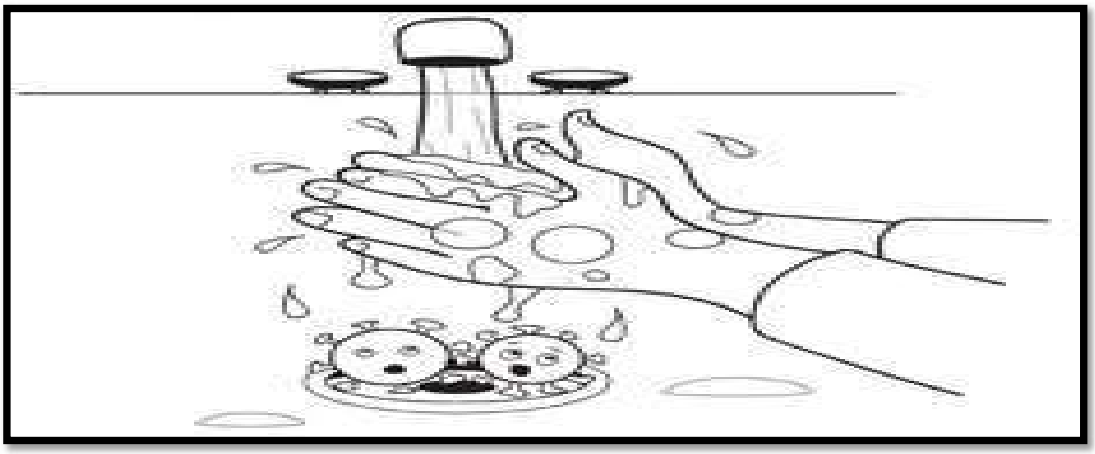

Remarks: **Teacher's sign:**

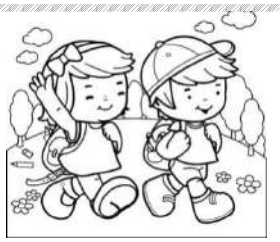

DELHI PUBLIC SCHOOL, GANDHINAGAR
Academic Session: 2022-23
EVS Revision Worksheet

(Theme- The World Around Me)
Ch-5 (The Clothes We Wear) **Date:_____**

1. **Fill in the blanks with the help of the words given in the box:**

warm, uniform, costumes, cotton, sheep

a. Students wear _____,when they go to school.
b. Woollen clothes keep us_____.
c. We wear _____ clothes in summer.
d. Dancers wear _____, when they performs on the stage.
e. We get wool from _____.

2. **Read the given sentences and colour the correct cloud:**

a. We wear different clothes in different seasons. True False

b. Clean clothes make us dirty. True False

c. Leather is used to make shoes and belts. True False

3. **Make some patterns on the given clothes and colour them:**

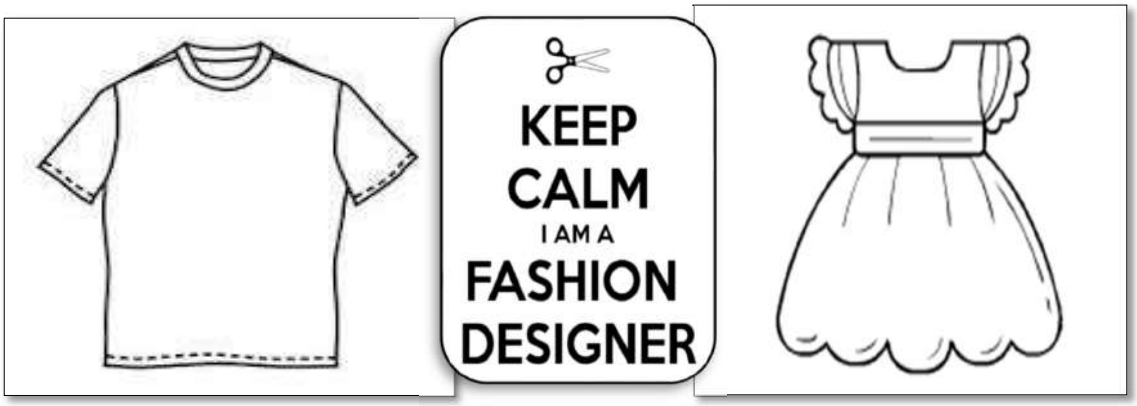

Remarks: **Teacher's sign:**

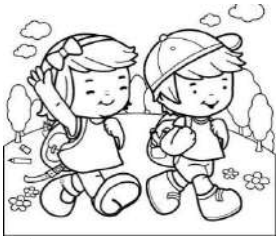

DELHI PUBLIC SCHOOL, GANDHINAGAR

Academic Session: 2022-23

CBE Worksheet

(Theme- The World Around Me)

Ch-6 (Food We Eat) **Date:_____**

1. **Choose the correct option:**
   a. **My bones are weak, so I should drink_____.**
      i) coconut water ☐ ii) milk ☐ iii) cold drinks ☐

   b. **To buy vegetables Ria will go to a _____.**
      i) vegetable store ☐ ii) bank ☐ iii) meat shop ☐

2. **Today is health check up in the school. Doctor wants to know what students had in their meal yesterday. Complete the list and refer to the doctor:**

Breakfast	Lunch	Dinner

3. **Colour the given food items according to the mentioned colours:**

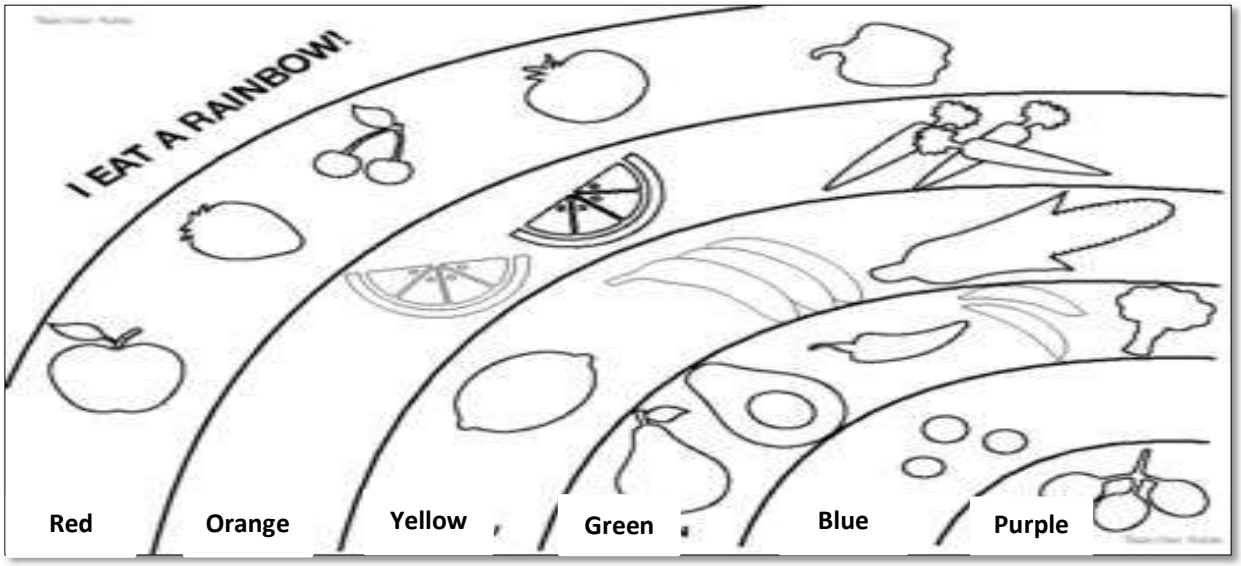

Remarks: **Teacher's sign:**

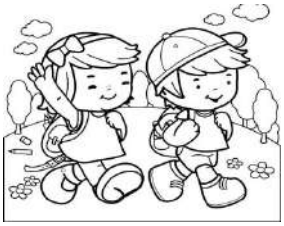

DELHI PUBLIC SCHOOL, GANDHINAGAR

Academic Session: 2022-23

Subject Enrichment Activity /AIL Worksheet- 2

(Theme- The World Around Me)

Ch-6 (Food We Eat) **Date:_____**

1.

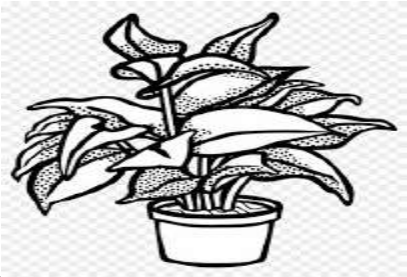

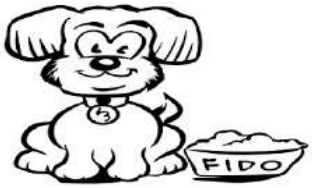

Segregate the given food items in plant food and animal food. Colour plant food with "green" and animal food in "red" and write in proper group:

fruits **rice** **eggs** **curd** **tea**

cheese **meat** **nuts** **spinach** **buttermilk**

Plant Food	Animal Food

Remarks: **Teacher's sign:**

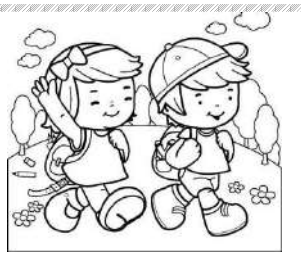

DELHI PUBLIC SCHOOL, GANDHINAGAR

Academic Session: 2022-23

EVS Worksheet- 7

(Theme- The World Around Me)

Ch-7 (Safety Rules) **Date:_____**

1. **Read the given sentences and colour the correct sign:**

a. Always wear helmet while riding a bike.
b. We should play with blades.
c. Always jump in a moving car.
d. We should not touch any electric socket with wet hands.
e. We should have fun with fire.
f. Always walk on the pavement.

2.

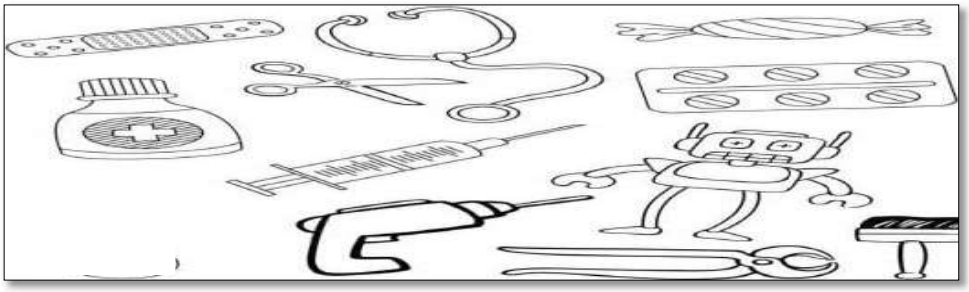

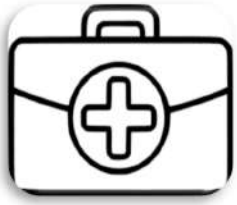

Circle the things which should be kept in a first aid box:

3.

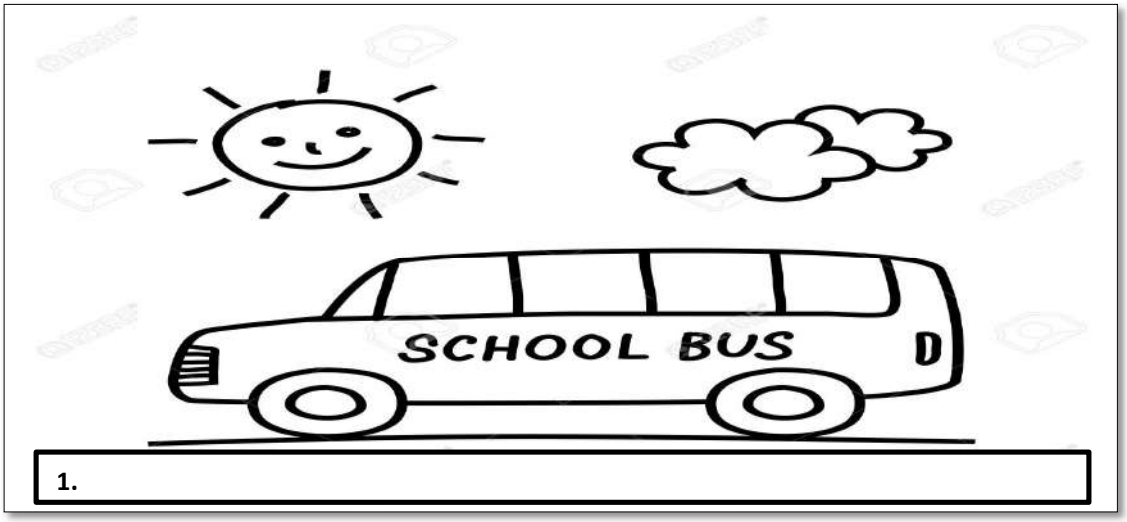

Colour your school bus and write one bus safety rule:

1.

Remarks: **Teacher's sign:**

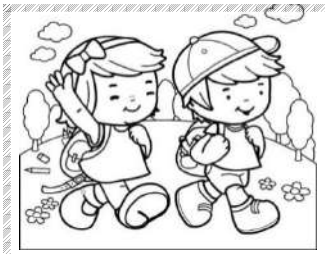

DELHI PUBLIC SCHOOL, GANDHINAGAR
Academic Session: 2022-23
EVS Revision worksheet

(Theme-Along with Me)
Ch-8 (My Family) **Date:_____**

1. **Draw ☺ for correct statement and ☹ for incorrect statement:**

   a. Grandparents love their grandchildren. ◯
   b. Elder children take care of their younger brothers or sisters. ◯
   c. A small family has parents and four children. ◯
   d. The last common name of one family is called surname. ◯
   e. A family always fights together. ◯
   f. We celebrate special days with our family. ◯
   g. Children of uncle and aunt are our cousins. ◯

2. **Complete the puzzle with the help of given words and pictures:**

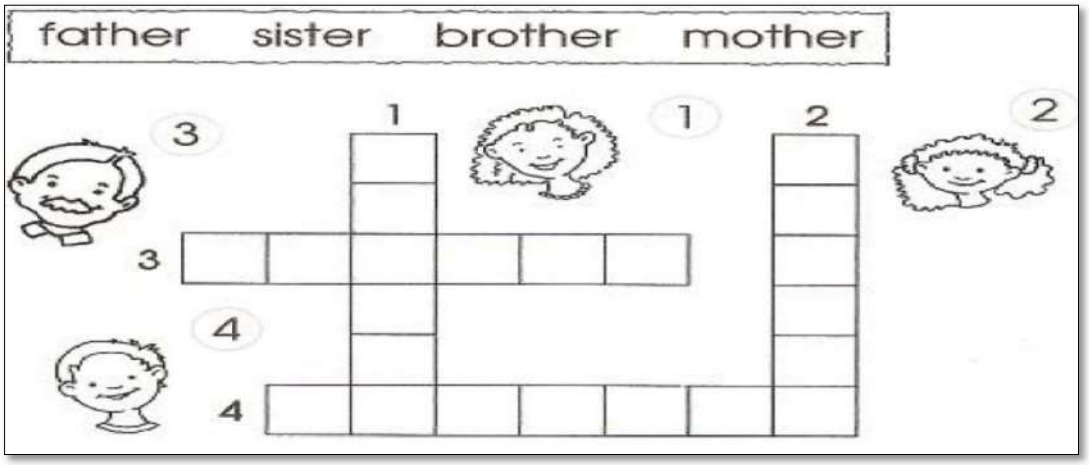

Remarks: **Teacher's sign:**

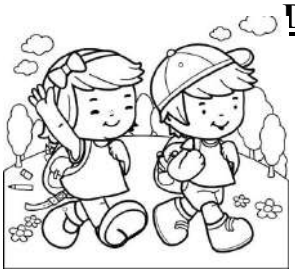

DELHI PUBLIC SCHOOL, GANDHINAGAR

Academic Session: 2022-23

CBE Worksheet

(Theme- Along with Me)

Ch-9 (We Help One Another) **Date:_____**

1. **Aman is your friend. Tell him about yourself:**
   a. My mother _____ with me. (**drives** / **plays / fights)**

   b. We _____the work at home. (**share/neglect/shout**)

   c. I help my father in _____ work. (**office / kitchen / bank)**

   d. I serve _____ to the guests. **(water / oil / wool)**

2.

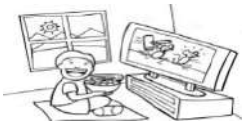

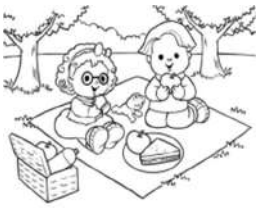

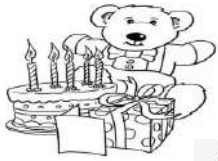

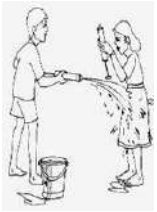

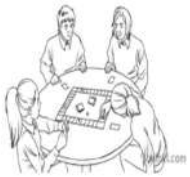

Aman got a word puzzle in his story book. Try to solve it with picture clues:

F	E	S	T	I	V	A	L	S
W	T	**P**	U	A	G	L	V	Q
G	E	I	I	S	H	Z	B	W
A	R	C	**M**	O	V	I	E	S
M	T	N	O	D	J	X	N	R
E	**B**	I	R	T	H	D	A	Y
S	Y	C	P	F	K	C	M	T

3. **Aman loves to colour the picture. You also make the below picture colourful:**

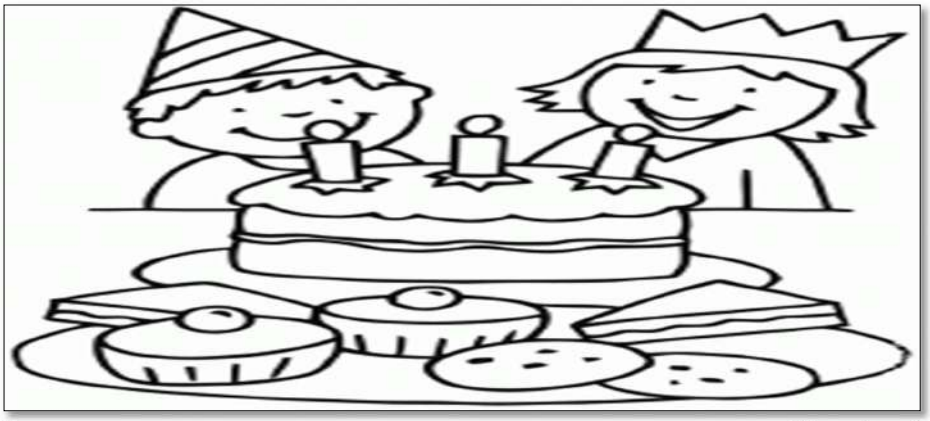

Remarks: **Teacher's sign:**

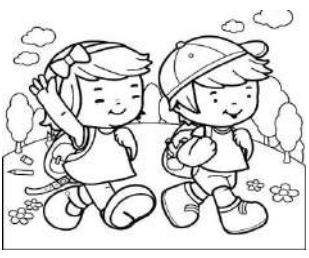

DELHI PUBLIC SCHOOL, GANDHINAGAR
Academic Session: 2022-23
EVS Revision Worksheet

(Theme- Along with Me)
Ch-10 (We Need Shelter) **Date: _____**

1. **Match the following:**

	Column-A		Column- B
1	Multi-storeyed	**( )**	House in the hill
2	Mobile house	**( )**	Found in villages
3	Semi-circular roofs	**( )**	Caravan
4	Sloping roofs	**( )**	Apartment
5	Kutcha house	**( )**	Igloo

2. **Choose the correct option from the bracket and fill in the blanks:**
   a. A house _____ us from heat, rain and cold. **(protect / treats)**
   b. Pucca houses are _____ houses.(**temporary / permanent**)
   c. Kutcha houses are mostly found in_____. (**towns / villages**)
   d. A_____ is a big house with garden**. (bungalow / hut)**

3. **Join the dots and colour the given picture:**

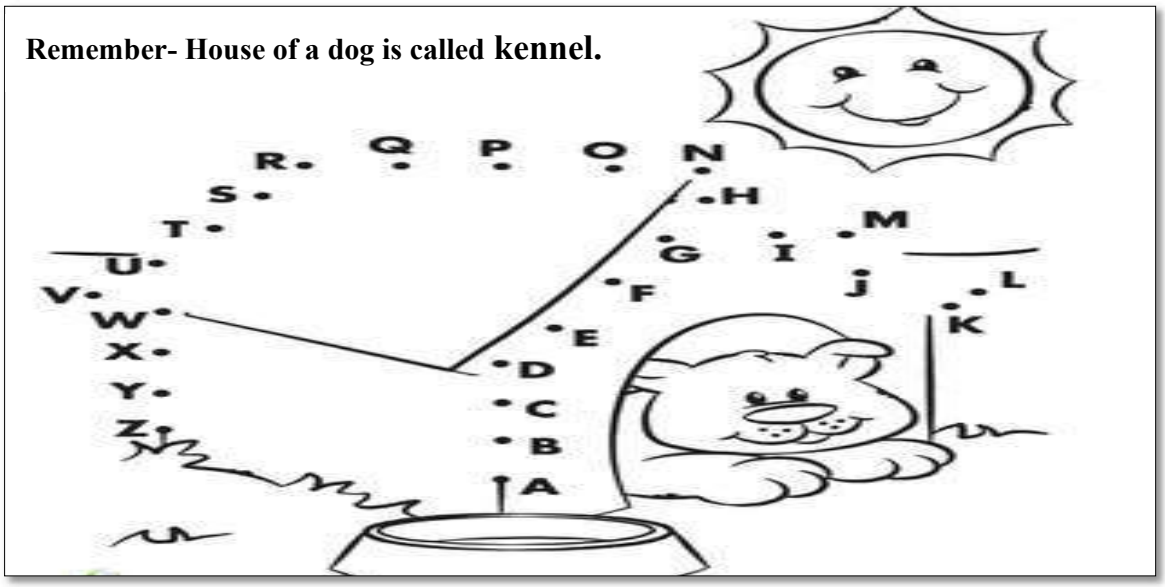

Remarks: **Teacher's sign:**

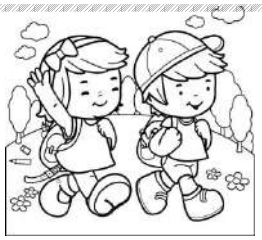

DELHI PUBLIC SCHOOL, GANDHINAGAR

Academic Session: 2022-23
Reflection based Worksheet

(Theme- Gift of Nature)
Ch-11(Rooms in a House) **Date:_____**

1. **Aarohi read the chapter "Rooms in a House". So now she is solving the matching puzzle:**

Column-A Column-B

1	Kitchen	**( )**	for sleeping
2	Bedroom	**( )**	for storing things
3	Dining room	**( )**	for bathing
4	Store room	**( )**	for eating
5	bathroom	**( )**	for cooking

2. **Aarohi shifted to her new home. Her father told her to make list of the given thing in proper place:**

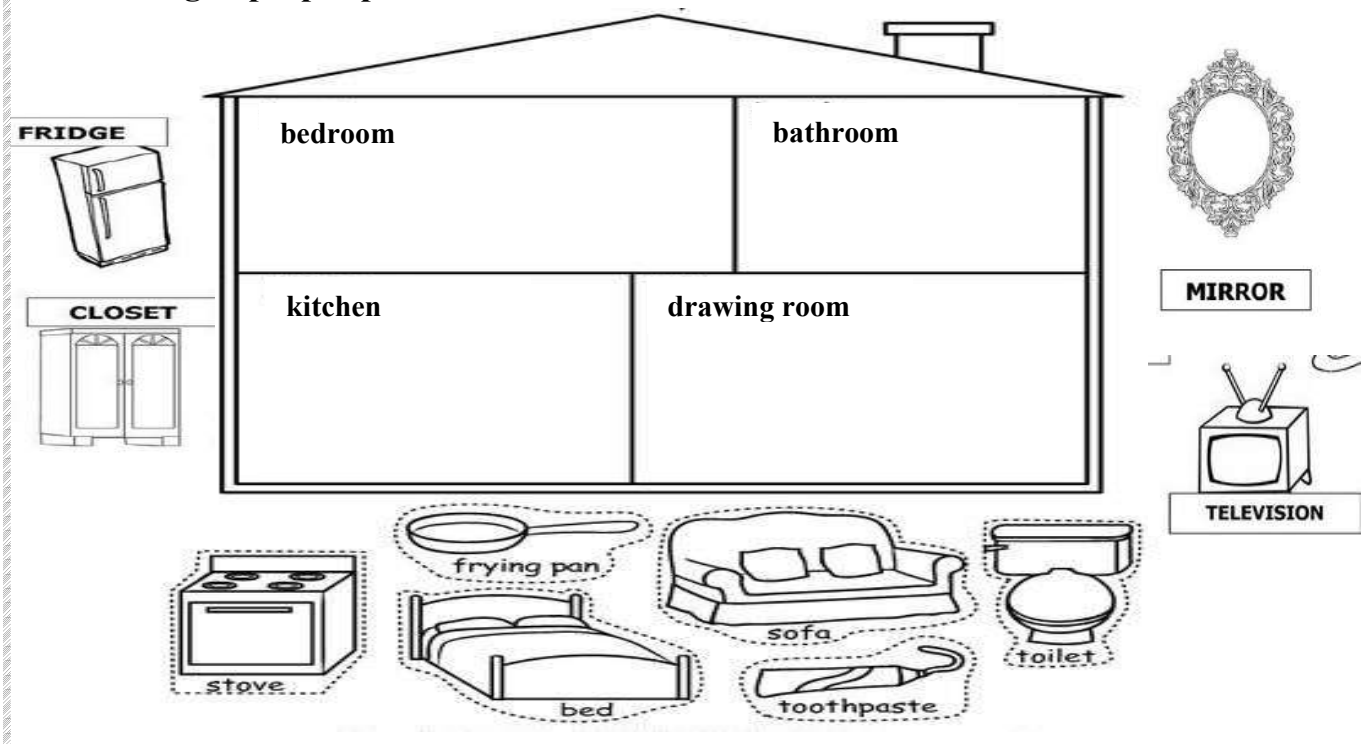

Remarks: **Teacher's sign**

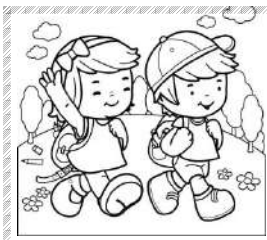

DELHI PUBLIC SCHOOL, GANDHINAGAR

Academic Session: 2022-23
Sustainable Development Goals (SDG)Project

1.

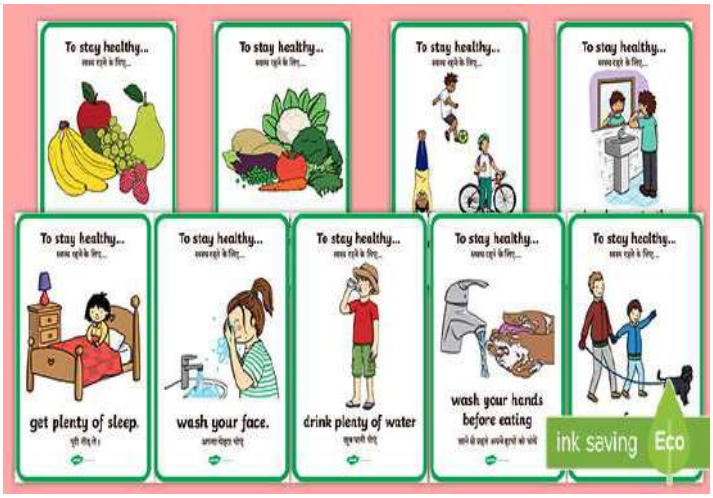

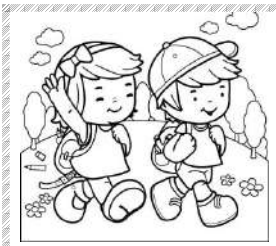

Make a project on the ways to keep us fit and healthy. (Good health and well being)

- **(Students will bring small pictures of the ways of cleanliness to maintain health and hygiene and will make a collage in the classroom as given sample.)**

DELHI PUBLIC SCHOOL, GANDHINAGAR

Academic Session: 2022-23

Art Intregrated Project / Summer holiday homework

1.

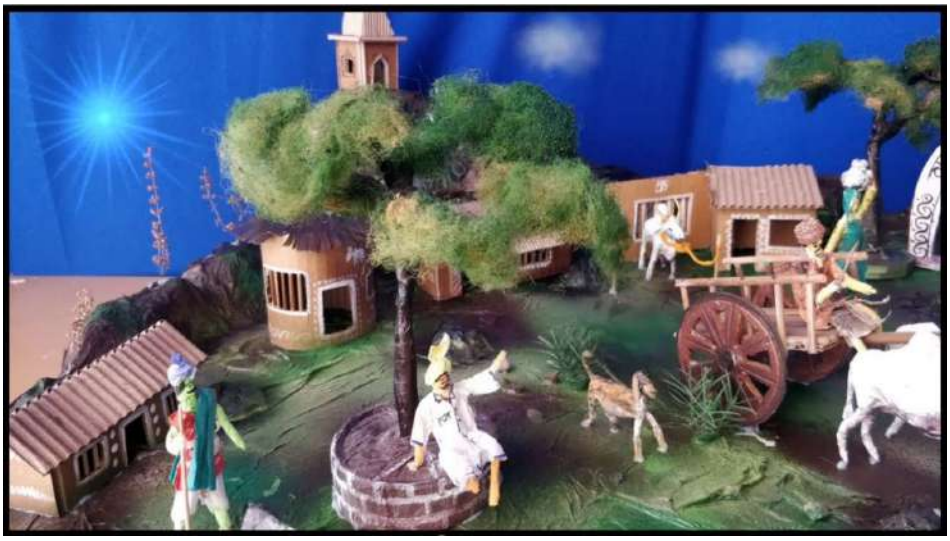

Make a 3D model on culture of Andhra Pradesh (Any One)
   Topics: - (Tourist Place, Food, Art, Dance, Festivals)

(Sample is attached below)

Delhi Public School, Gandhinagar

Periodic Test- I Model Test Paper (2022-23)

Class: I	**EVS**	**Date:**
Time: 1 hour		**M. Marks:**

Name: _____**Sec:**_____ _**Roll No:**_____

General Instructions:

1) All the questions are compulsory.
2) Answer the questions as per given instructions.

Q.I Choose and tick the correct option:

1.

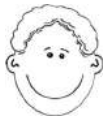

When the bell rings in the school, we hear it with our _____.

a) eyes ☐ b) head ☐ c) ears ☐

2.

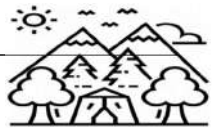

Vinu is going to the hill station on his vacation. He should pack _____ clothes for that.

a) woollen ☐ b) cotton ☐ c) raincoat ☐

3.

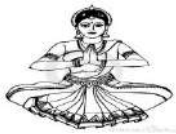

Ritu is a dancer. She will wear a _____ for a dance performance on the stage.

a) uniform ☐ b) costume ☐ c) swimming suit ☐

4. Raja is a good boy. He is class monitor of his class. He never gets sick as he follows_____ habits.

a) bad ☐ b) traffic ☐ c) healthy ☐

5.

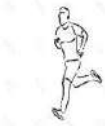

Ady is a good runner. He is going to participate in a running competition. So, he should do lot of exercise to strengthen his_____.

a) legs ☐ b) stomach ☐ c) neck ☐

6.

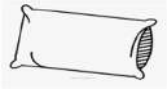

Aashu loves to sleep on soft pillow. She will use _____ to differentiate between soft and hard.

a) skin ☐ b) tongue ☐ c) teeth ☐

Q.II Do as directed:

A. Fill in the blanks with correct option:

1. Take a _____ everyday. (bath / dirt)
2. We have _____ sense organs. (four / five)
3. Cotton clothes keep us _____. (warm / cool)

B. Match the following:

1.	Tongue	**( )**	soldier
2.	Wrist	**( )**	at least 8 hours at night
3.	Sleep	**( )**	helps to taste
4.	Uniform	**( )**	Wear watch

Q.III Answer the following as per instruction given below:

A. Give two examples:

1. Clothes

Ans. a. _____ **b.** _____

2. Sense organs

Ans. a. _____ **b.** _____

B. Give answer in one word:

1. Name an activity done by using our hands and legs.

Ans. _____

2. What makes us healthy and active?

Ans. _____

C. Answer the following questions:

1. How do we carry our bags?

Ans. We carry our bags by using our _____ and _____.

2. Why do we wear cotton clothes in summer?

Ans. We wear cotton clothes during summer as they are_____, absorb sweat and keep us _____.

D. Draw, name and colour:

1. **A leather product**

2. **A thing that keep us clean**

Delhi Public School, Gandhinagar

Half-yearly Model Test Paper (2022-23)

Class: I	**EVS**	**Date:**
Time: 2:30 hour		**M. Marks:**

Name: _____**Sec:**_____ _**Roll No:**_____

General Instructions:

1) All the questions are compulsory.
2) Answer the questions as per given instructions.

Q.I Choose and tick the correct option:

1.

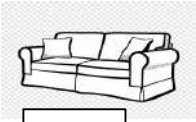

Saina will keep the given object in the _____.

a) bedroom ☐ b) kitchen ☐ c) drawing room ☐

2. Viti is tired after school. She wants to sleep now. She will go to the _____.

a) storeroom ☐ b) bed room ☐ c) garden ☐

3. Karan always helps his family. He takes care of the plant too. He _____ the plants every day.

a) tea ☐ b) coffee ☐ c) waters ☐

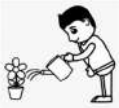

4. Ravi and Seema are cousins. They live together in the same house. They have a _____ family.

a) small ☐ b) joint ☐ c) big ☐

5. Sam lives in a place with heavy rains and snowfall. His house must have_____ roof.

a) flat ☐ b) sloping ☐ c) waste ☐

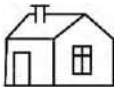

6.

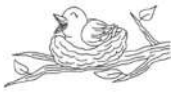

Aditi saw that the birds make their nests with grass, twigs, wool etc. She inquired about her house and collected information that her house is made of things like _____, bricks, iron, concrete and wood.

a) leaves ☐ b) soil ☐ c) cement ☐

7. Radha lives with her parents. Today she has to complete an EVS project. She need chart papers, pencil colours and some star stickers for that. She is going to call her _____ to bring the things.

a) God ☐ b) mother ☐ c) doctor ☐

8. Varun Shah, Kiran Shah, Riya Shah and Aman Shah are members of a family. Can you find the surname of their family?

a) Shah ☐ b) Riya ☐ c) Varun ☐

9.

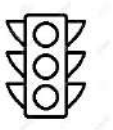

Meera's father stops his car as traffic signal was red. He will restart his car when the signal will become _____.

a) black ☐ b) yellow ☐ c) green ☐

10.

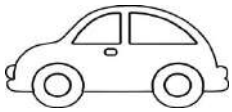

Look at the given picture. What should we wear while driving this?

a) helmet ☐ b) seat belt ☐ c) necklace ☐

11. Anita is in the market. She wants to eat roadside food. Mother said, "We should not eat roadside food as they can make us_____."

a) active ☐ b) smart ☐ c) ill ☐

12.

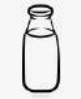

Kamal has strong teeth and bones. He drinks 2 glasses of _____ daily.

a) milk ☐ b) tea ☐ c) oil ☐

13.

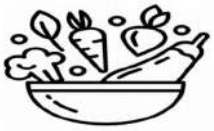

Sam loves to eat given food items. We get them from _____.

a) animals ☐ b) plants ☐ c) sky ☐

14. To avoid any accident, Suman should not play with _____.

a) doll ☐ b) ball ☐ c) fire ☐

15. Jaya's mother's son is jaya's _____.

a) brother ☐ b) cousine ☐ c) sister ☐

16.

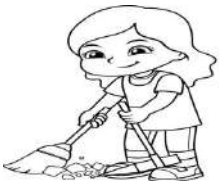

Anita keeps her house neat and clean. She throws the garbage in the _____.

a) house ☐ b) garden ☐ c) dustbin ☐

Q.II Do as directed:

1. We get fruits from_____. (plants / animals)
2. Never play with _____. (dolls / blades)
3. _____ houses are mostly found in villages. (pucca / kutcha)
4. Mummy cooks food in the _____. (kitchen / storeroom)

A. Fill in the blanks with correct option:

B. Match the following:

1.	Bedroom	**( )**	celebrate with our family
2.	Good house	**( )**	cross the road
3.	Festivals	**( )**	rest and sleep
4.	Zebra crossing	**( )**	neat and clean

C. Circle the correct option to make the sentence correct:

1. Always follow the **safety / dangerous** rules.

2. We have **breakfast / dinner** in the morning.

3. A **big / small** family has parents and one or two children.

4. A family **shares / ignores** the work at home.

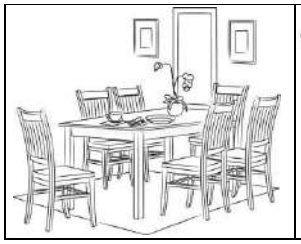

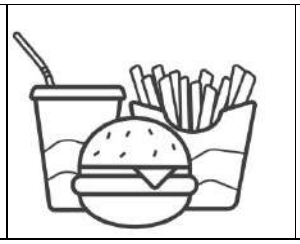

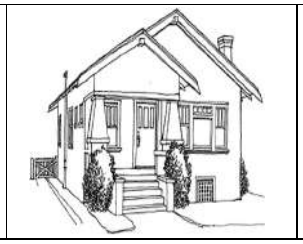

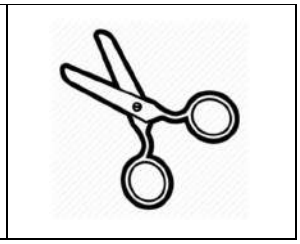

D. Identify the given pictures and write their names with the help of given box:

Bungalow	Dining room	Scissors	Junk food

_____ _____ _____ _____

Q.III Answer the following as per instruction given below:

A. Give two examples:

1. Meals of a day

Ans. a. _____ **b.** _____

2. Pucca houses

Ans. a. _____ **b.** _____

3. Relatives

Ans. a. _____ **b.** _____

B. Answer in one word:

1. Where should we walk on the road?

Ans. _____

2. Where should we throw the garbage?

Ans. _____

3. An insect that live with its family.

Ans. _____

C. Answer the following questions:

1. Why do we need food?

Ans. We need food to _____ and be _____.

2. What is first aid?

Ans. _____
_____.

D. Draw, name and colour:

1. An animal food

2. An object that is kept in bathroom

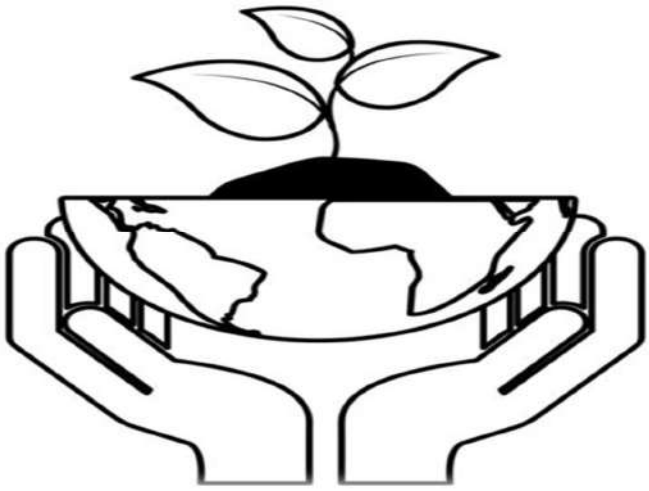

EVS

STUDENT'S BUDDY

CLASS I

TERM II

SESSION: 2022-23

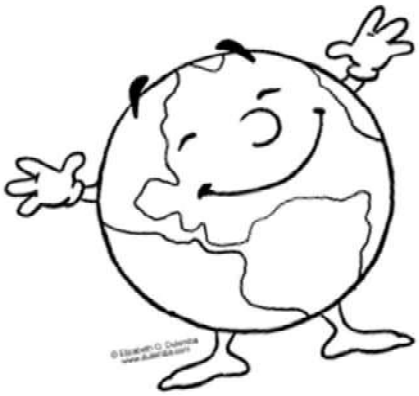

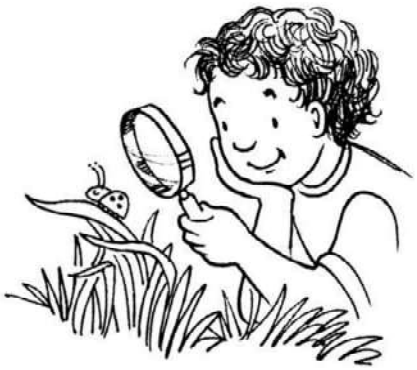

SUSTAINABLE DEVELOPMENT GOALS (SDG) PROJECT
TERM II
SUBJECT: EVS

- Make a 'Herbarium' of different kind of leaves and plants. (Life on Land)

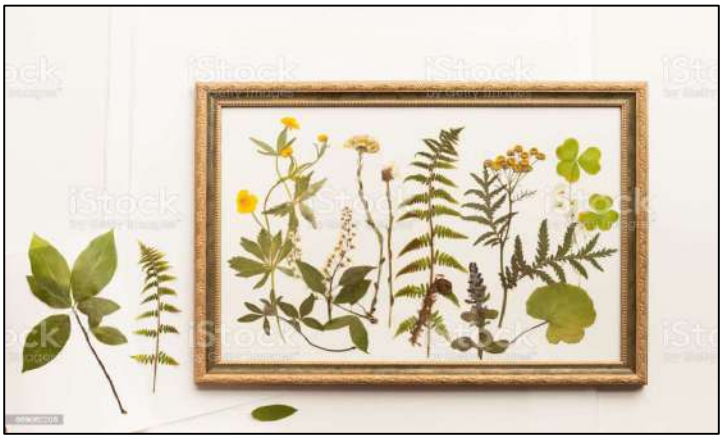

- Sample of Herbarium as follows:

ART INTEGRATED PROJECT (AIP)
TERM II

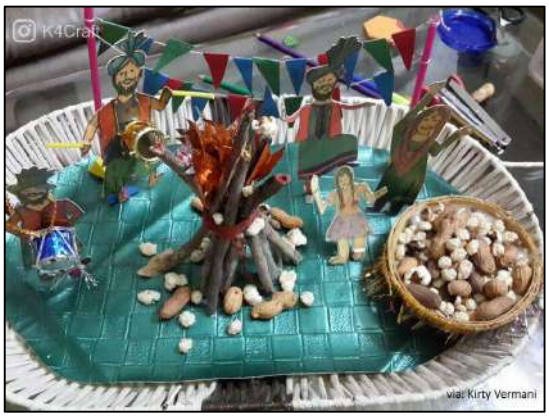

- **Make a 3D model on festivals of Punjab (Lohri, Baisakhi) and speak few lines about it.**

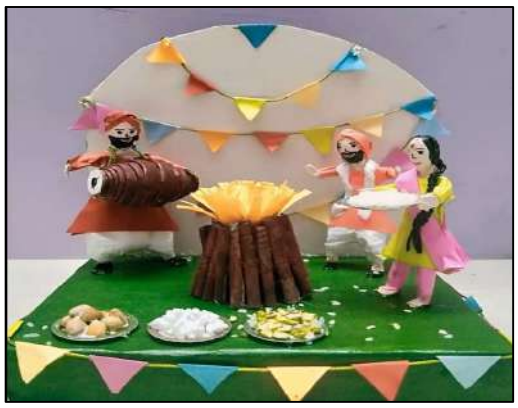

DELHI PUBLIC SCHOOL GADHINAGAR
ACADEMIC SESSION: 2022-23
CBE WORKSHEET

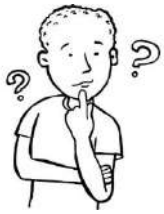

(Theme – My Country My People)
Chapter-12 (Our Neighbourhood) **Date:_____**

Q.1

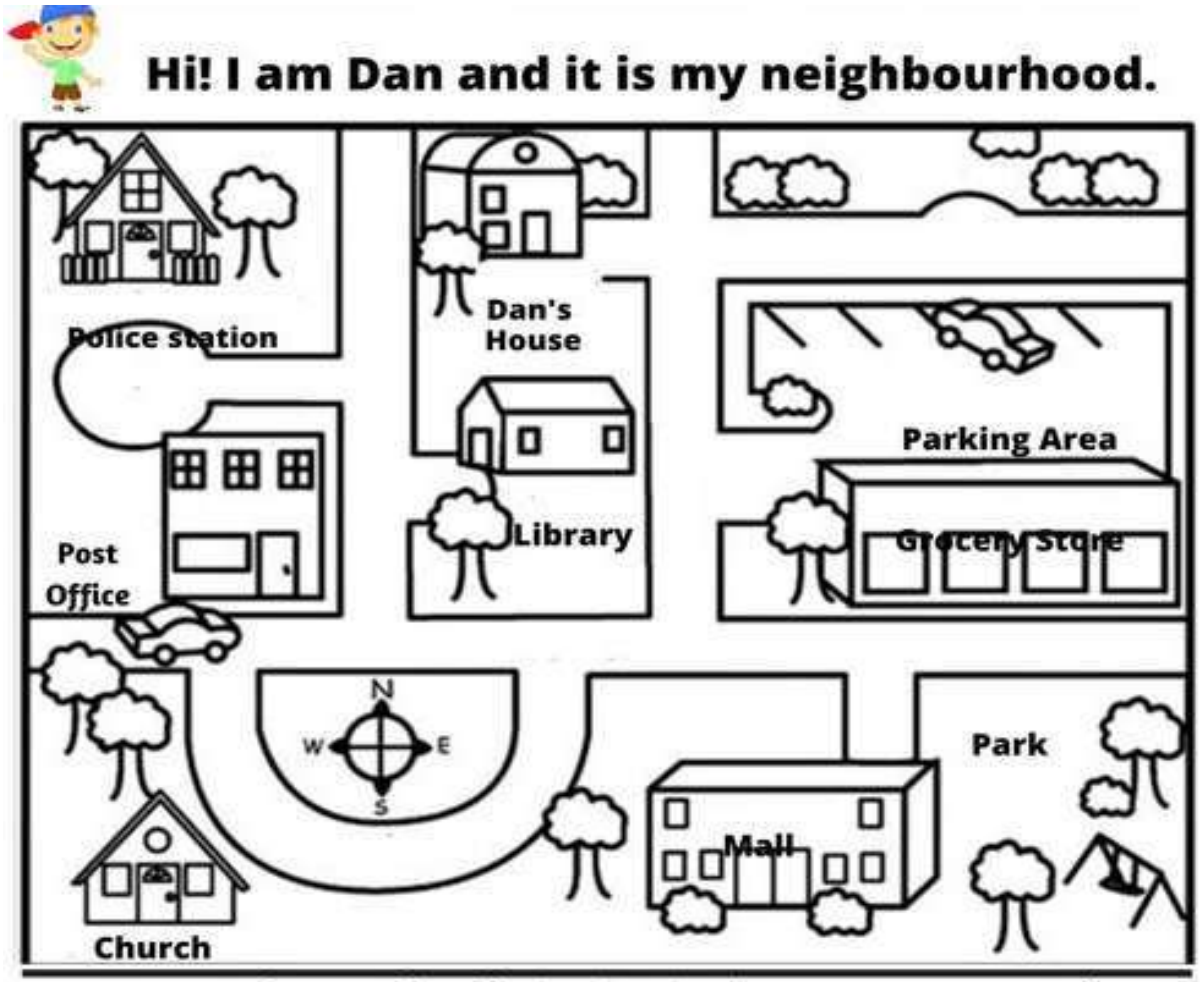

Colour the pictures of the places that you find in your neighbourhood.

Answer the questions in (Yes) & (No) as per your respective neighbourhood, on a separate sheet.

1. Is there a park near your house ? ☐
2. Is there a Police station near your house ? ☐
3. Is there a Post office near your house ? ☐
4. Is there a mall near your house ? ☐
5. Is there a Church near your house ? ☐

DELHI PUBLIC SCHOOL GADHINAGAR
ACADEMIC SESSION: 2022-23
CBE WORKSHEET

(Theme – My Country My People)
Chapter-13 (My School) **Date:_____**

Q.1

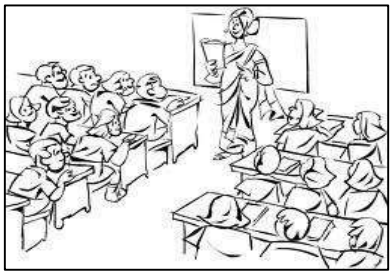

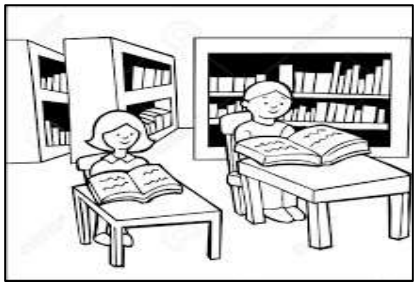

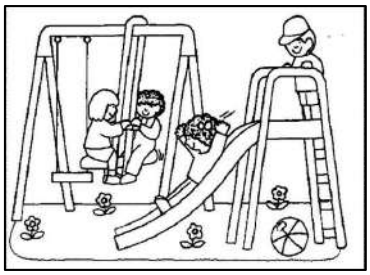

Find the words from the puzzle and write the names with the help of the given below pictures:

P	C	A	N	T	E	E	N	A	C
R	L	W	C	B	J	W	Y	E	O
D	A	A	M	G	O	V	X	M	R
Q	S	A	Y	I	Y	K	D	Y	R
E	S	Z	D	G	G	M	A	L	I
X	R	L	I	B	R	A	R	Y	D
I	O	H	C	Z	M	O	L	T	O
W	O	R	B	I	G	Z	U	E	R
Y	M	T	Q	S	J	H	Y	N	T
M	E	G	I	G	U	V	N	G	D

_____ _____ _____

DELHI PUBLIC SCHOOL GADHINAGAR

ACADEMIC SESSION: 2022-23
SUBJECT ENRICHMENT ACTIVITY - 3

(Theme – My Country My People)
Chapter-14 (People Who Help Us) **Date:_____**

Q.1 Complete the given table about the people who help us and tick the correct answer:

PEOPLE WHO HELP US	JOB TITLE	WHAT WORK THEY DO?
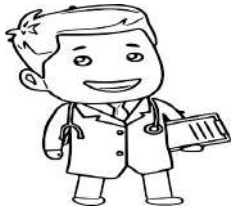		☐ treats patients and give medicines ☐ cuts hair of the people
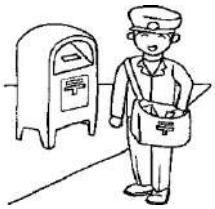		☐ delivers food at home ☐ delivers letters
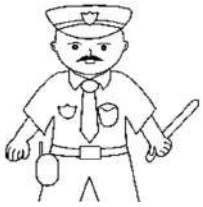		☐ Protects us from thieves ☐ Plays music for everyone
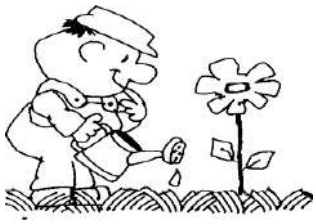		☐ takes care of the plants ☐ mends shoes for the people
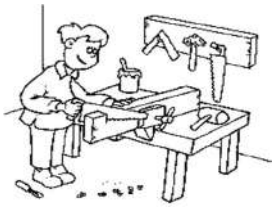		☐ sells vegetables and fruits ☐ makes furniture

DELHI PUBLIC SCHOOL GADHINAGAR
ACADEMIC SESSION: 2022-23
REVISION WORKSHEET

(Theme – My Country My People)
Chapter-15 (Festivals) **Date:_____**

Q.1 Fill in the boxes with the correct word:

1. On this day, people go to gurudwara with their families.

2. We wear our favourite clothes, light diyas and burn crackers.

3. People eat sweet dish called 'sewain' and wish each other "Eid Mubarak".

4. India became free from British rule on this day.

Q.2 Decorate and colour the following pictures of the festivals:

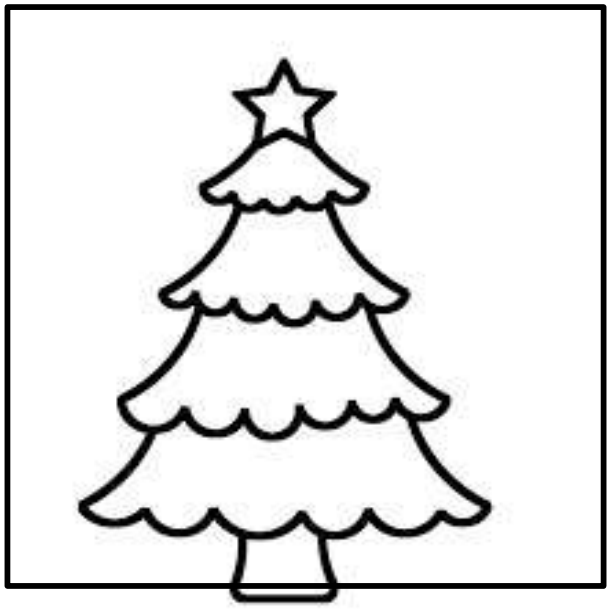

Festival – Christmas

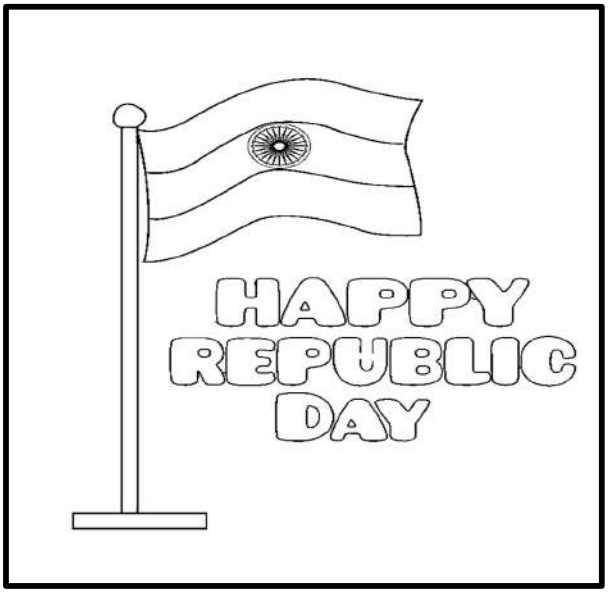

National Festival – Republic Day

DELHI PUBLIC SCHOOL GADHINAGAR
ACADEMIC SESSION: 2022-23
REVISION WORKSHEET

(Theme – My Country My People)
Chapter-16 (Good Manners and Habits) **Date:_____**

Q.1

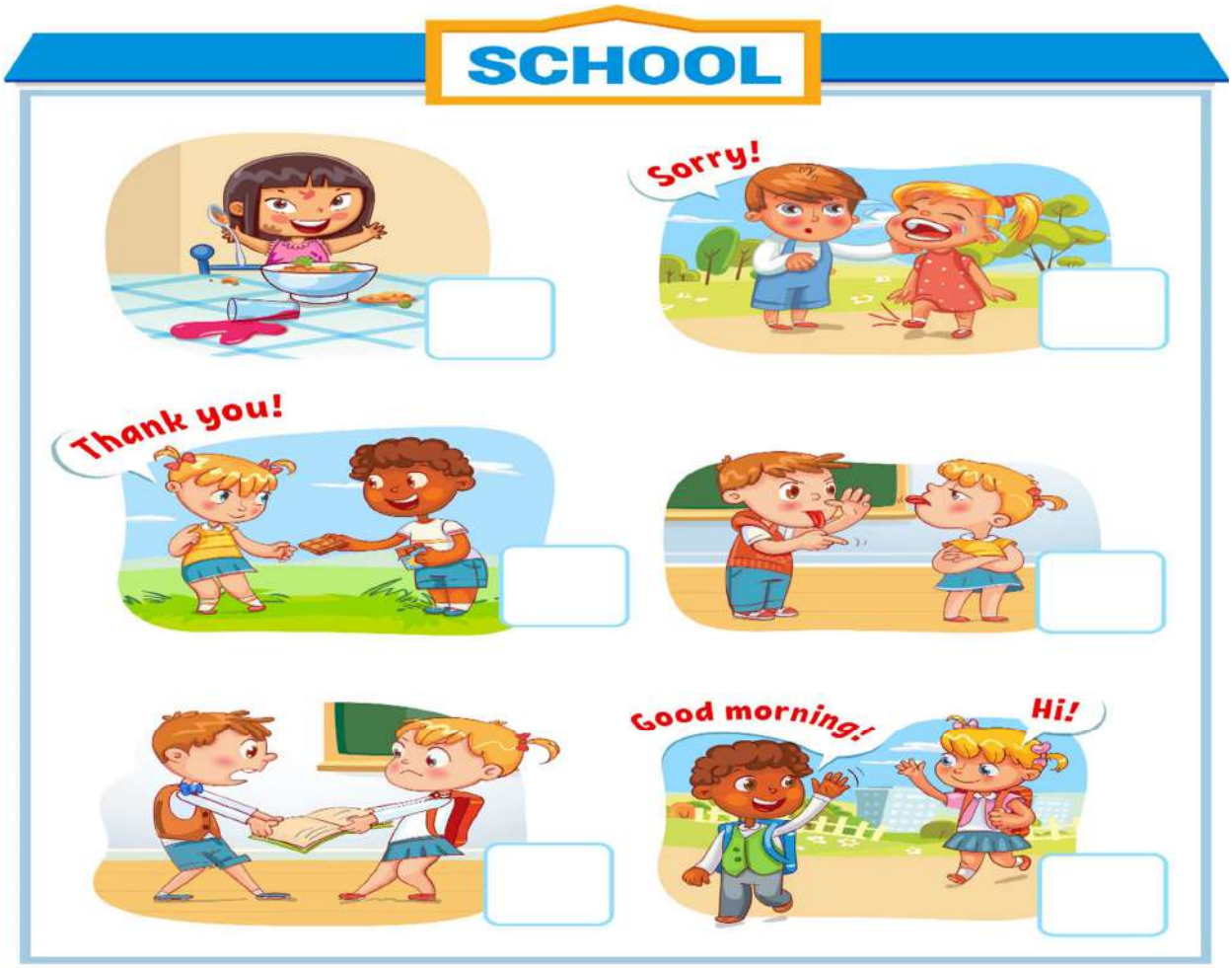

Tick the pictures that show good manners and habits:

Q.2 Write any two Golden words:

_____ _____

DELHI PUBLIC SCHOOL GADHINAGAR
ACADEMIC SESSION: 2022-23
REVISION WORKSHEET

(Theme – Environment Friendly)
Chapter-17 (Travelling is Fun) **Date:_____**

Q.1 Fill in the blanks with the help of given words:

Wheels.	**six.**	**Vehicles.**	**Air**

1. _____ take us from one place to another.
2. Most vehicles move with the help of _____.
3. Buses and trucks have _____ wheels.
4. _____ is the fastest means of transport.

Q.2

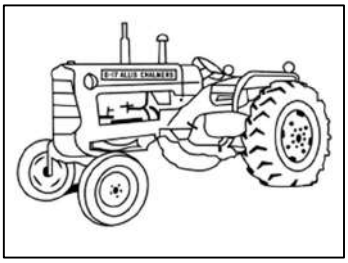

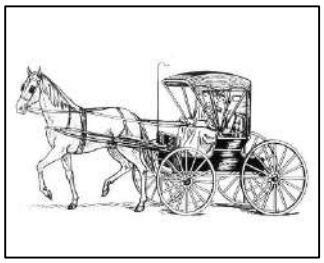

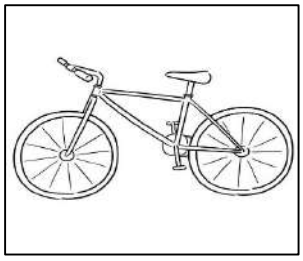

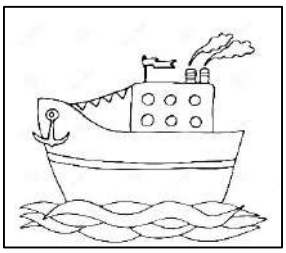

Label the following means of transport:

1. _____ 2. _____ 3. _____ 4. _____

Q. 3 Draw and colour your favourite means of transport:

DELHI PUBLIC SCHOOL GADHINAGAR
ACADEMIC SESSION: 2022-23
CBE WORKSHEET

(Theme – Environment Friendly)
Chapter-18 (The World of Plants) **Date:_____**

Q. 1

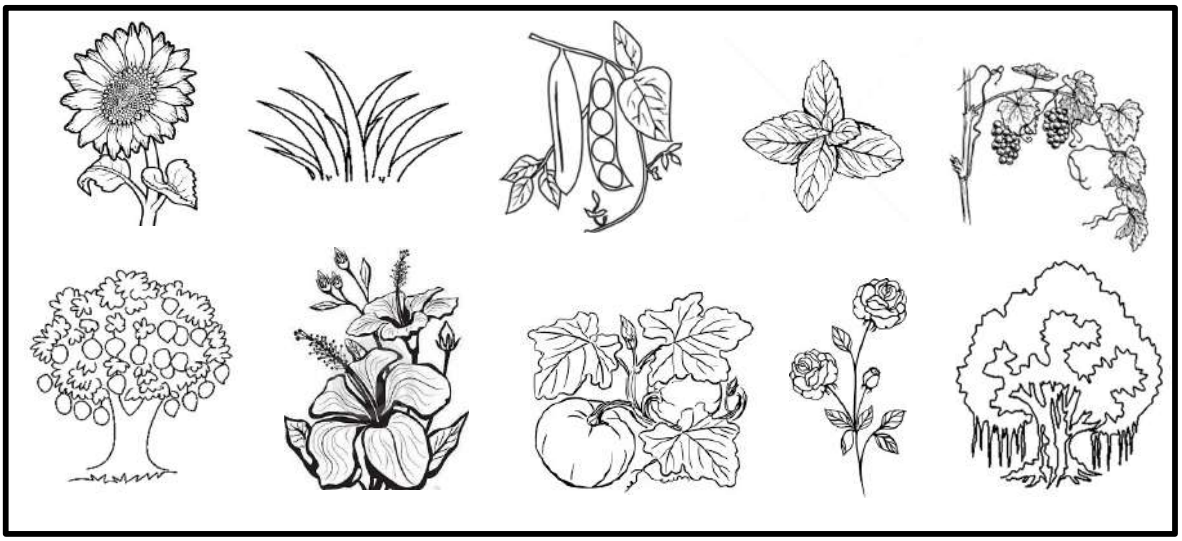

Identify and count the different types of plants from the given picture:

1. Shrubs -_____ 2. Herbs- _____ 3. Trees-_____ 4. Climbers-_____ 5. Creepers- _____

Q.2

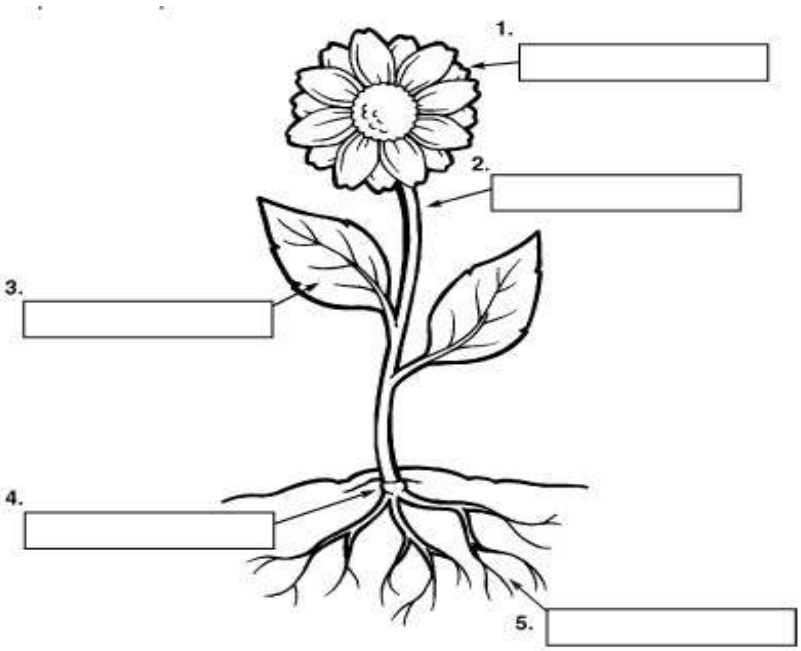

Label the parts of the plant in the given below picture:

DELHI PUBLIC SCHOOL GADHINAGAR
ACADEMIC SESSION: 2022-23
SUBJECT ENRICHMENT ACTIVITY - 4

(Theme – Environment Friendly)
Chapter-19 (The World of Animals) **Date:_____**

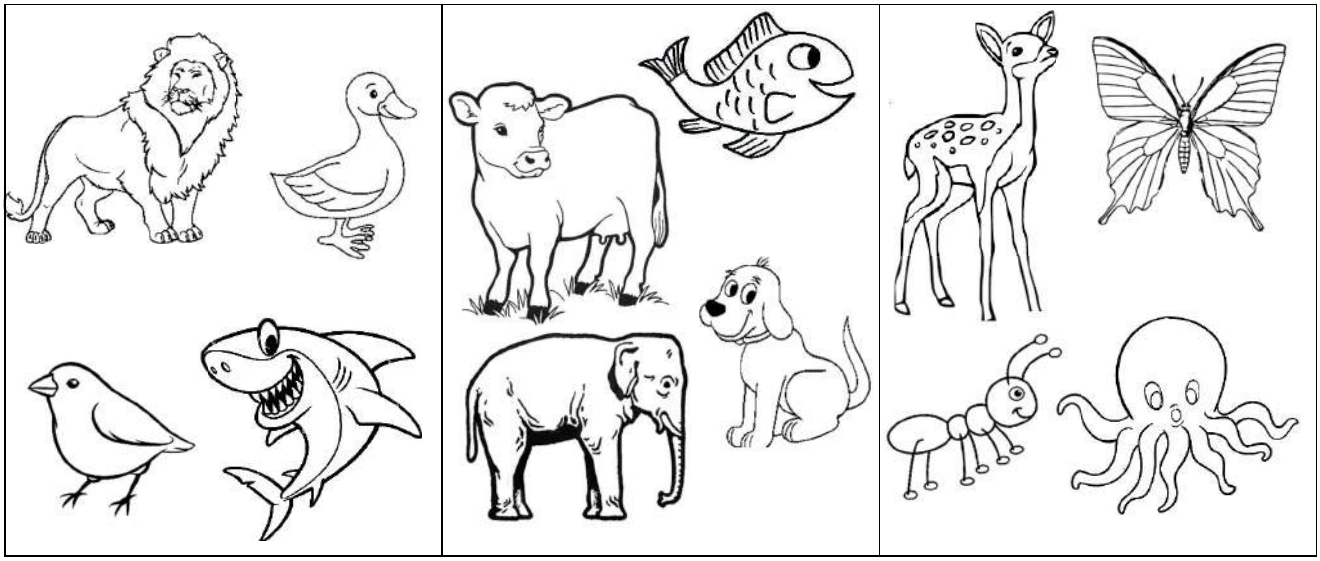

Q.1 Classify the above given animals as per their habitat and name them:

Wild Animals

_____

_____

_____

Domestic Animals

_____

_____

_____

Water Animals

_____

_____

_____

Insects & Birds

_____

_____

_____

DELHI PUBLIC SCHOOL GADHINAGAR
ACADEMIC SESSION: 2022-23
CBE WORKSHEET

(Theme – Environment Friendly)
Chapter-20 & 21 (All about Water & Up in the Sky) **Date:_____**

Q.1

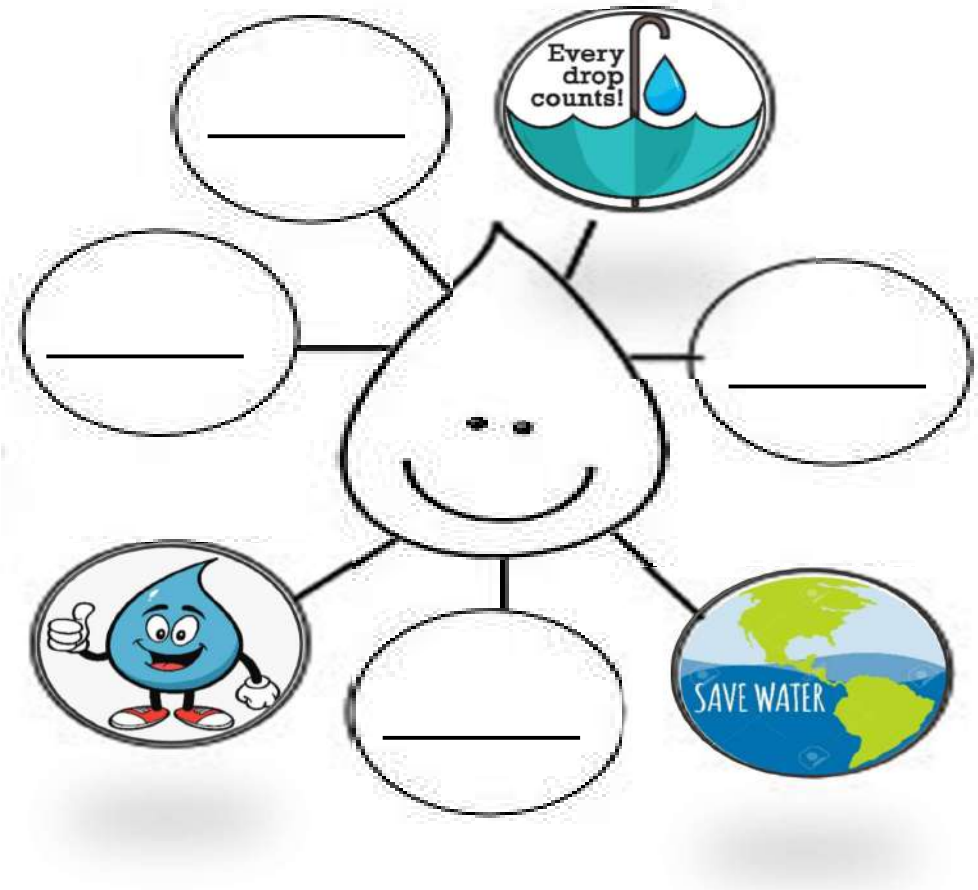

Observe the surroundings and write where we use water in our day-to-day activities.

Q.2

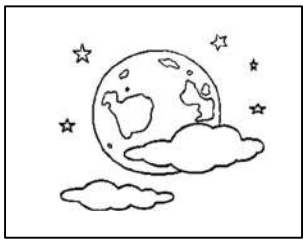

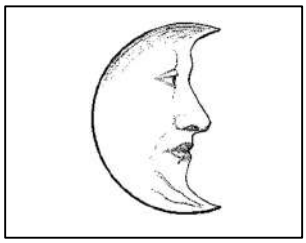

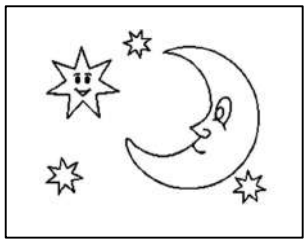

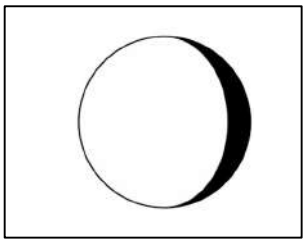

Identify the different phases of the moon and write their names:

_____ _____ _____ _____

DELHI PUBLIC SCHOOL GADHINAGAR

ACADEMIC SESSION: 2022-23
CBE WORKSHEET

(Theme – Environment Friendly)
Chapter-22 (Earth Activity) **Date:_____**

Q.1

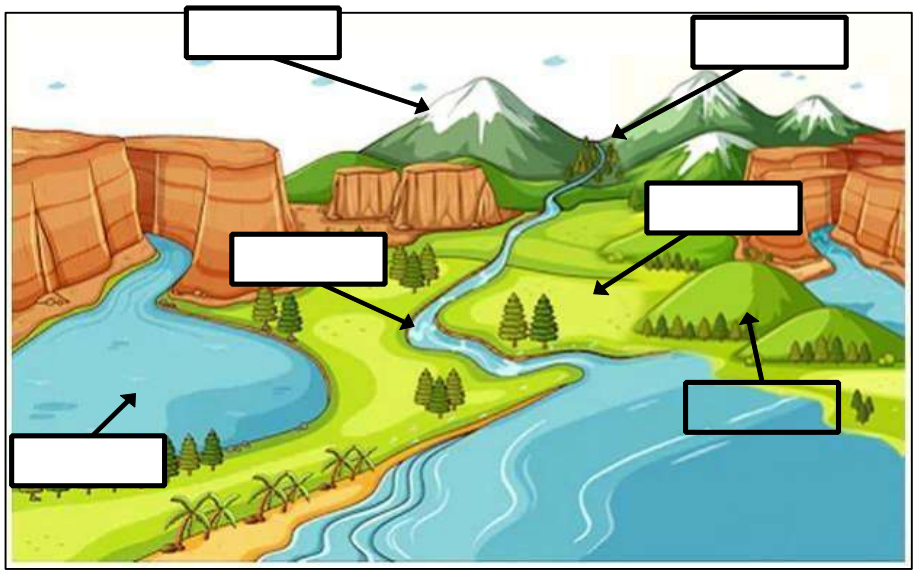

Identify different landforms from the given picture and write their names in the boxes.

hill	**lake**
valley	**river**
mountain	**plain**

Q.2

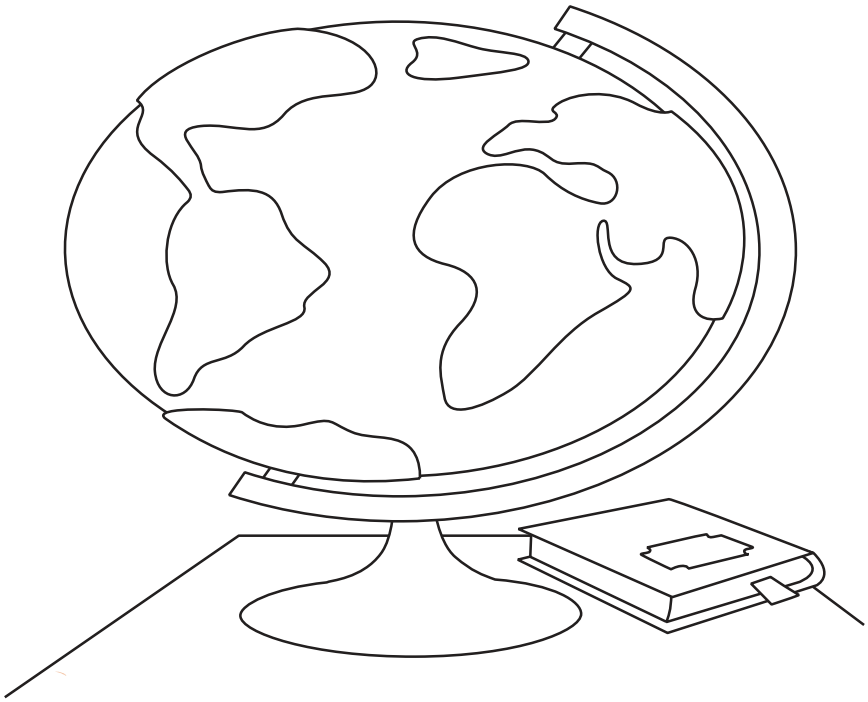

Raman is a smart boy. He likes to do drawing. He has made the picture of the globe but he forgot to complete it, help Raman to colour the given globe:

DELHI PUBLIC SCHOOL GADHINAGAR
ACADEMIC SESSION: 2022-23
CBE WORKSHEET

(Theme – Environment Friendly)
Chapter-23 (Weather Activity) **Date:_____**

Q. 1

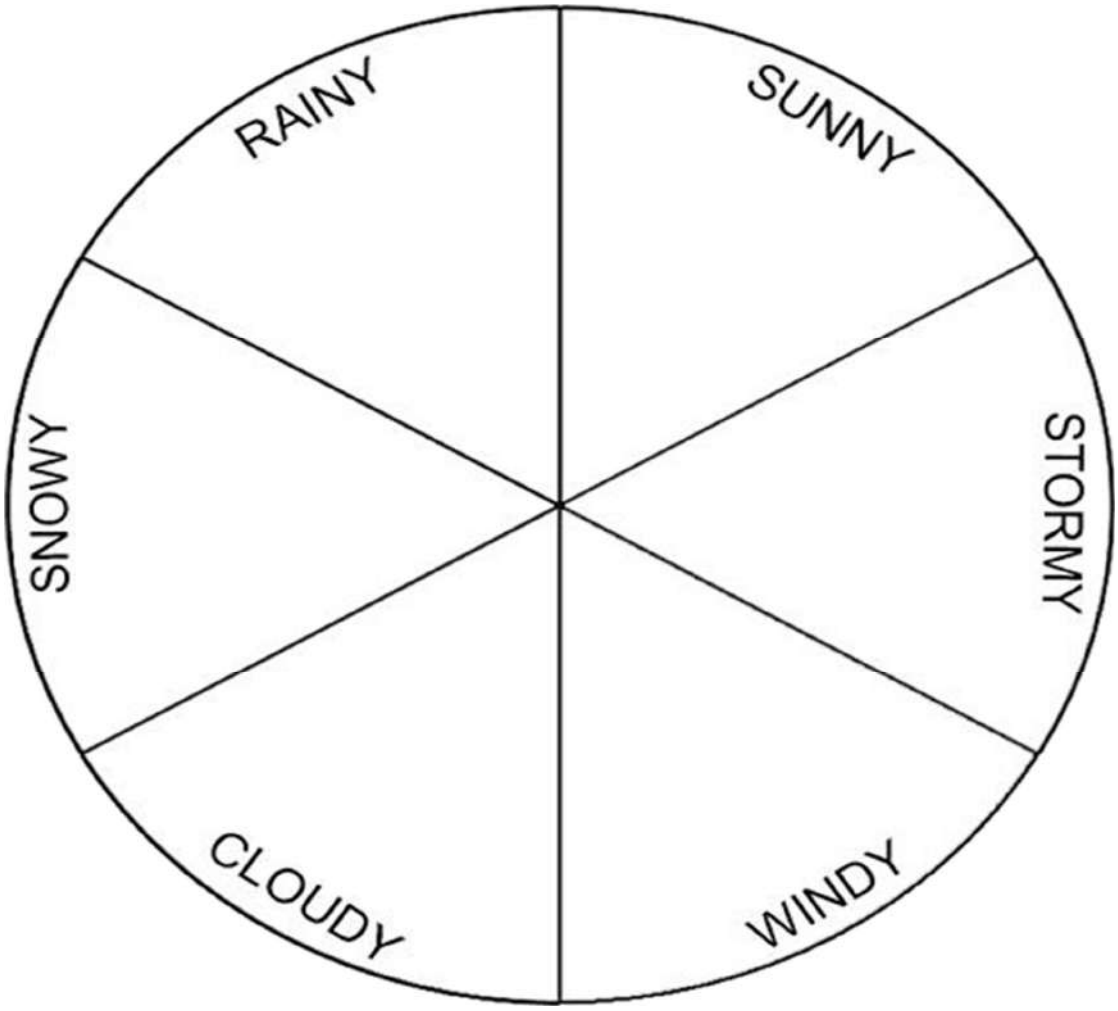

Draw a picture of each type of weather given below. (Observe for one month)

Each day look at the weather outside and draw an 'X'. In a month, count the X's.

How many sunny days did you have? _____

How many rainy days? _____

How many windy days? _____

Delhi Public School, Gandhinagar

Periodic Test- II Model Test Paper (2022-23)

Class: I	**EVS**	**Date:**
Time: 1 hour		**M. Marks: 20**

Name: _____Sec:_____ _Roll No:_____

General Instructions:

1) All the questions are compulsory.
2) Answer the questions as per given instructions.

Q.I Choose and tick the correct option:

1.

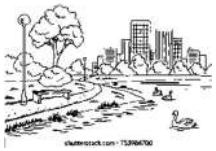

We can walk, run and do exercise at this place.

a) Police station ☐ b) Park ☐ c) Bank ☐

2. Saina is going to her new house. She wants to make a new study table. She will take help of _____.

a) Barber ☐ b) Nurse ☐ c) Carpenter ☐

3.

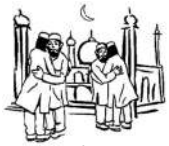

Today is EID festival. Imran's mother has made a special dish to eat. The name of the dish is _____.

a) Sewain ☐ b) Porridge ☐ c) Langar ☐

4. Rani is a good girl. She always says _____ when she does anything wrong.

a) Sorry ☐ b) Thank You ☐ c) Please ☐

5. Sameer's grandparents live in America. Which of the following type of transport will he use to go there?

a) Car ☐ b) Train ☐ c) Aeroplane ☐

6. Nisha loves to grow plants. She has planted one in the garden. She has given air and water. Which thing is still required for the plant to grow?

a) Leaves ☐ b) Sunlight ☐ c) Stem ☐

7. On the day of Gurupurab, Raj went to the gurudwara with his family. He ate a free meal served there. What is it called?

a) Langar ☐ b) Porridge ☐ c) Sweets ☐

8. Today is Sunday. Some guests are going to come at Meeta's home. Her mother will prepare dinner for the guests. She needs some vegetables. Where will Meeta's mother go to buy some vegetables.

a) Post office ☐ b) Market ☐ c) Bank ☐

Q.II Do as directed:

A. Fill in the blanks with correct option:

1. Plants that are strong and big are called _____. (shrubs / trees)
2. Get up _____ in the morning. (early / late)
3. _____ changes every day. (climate / weather)

B. Match the following:

1.	Church	( )	Water transport
2.	India became free	( )	place of worship
3.	Canoe	( )	Climber
4.	Grapevine	( )	Independence Day

Q.III Answer the following as per instruction given below:

A. Give two examples:

1. Domestic animals

Ans. a. _____ **b.** _____

2. Sources of water

Ans. a. _____ **b.** _____

B. Give answer in one word:

1. Name the large flat land on which people grow crops.

Ans. _____

2. Name the vehicle that is pulled by an engine.

Ans. _____

C. Answer the following questions:

1. Where do we go to deposit money?

Ans. We go in the _____ to deposit money.

2. When do we celebrate Christmas every year?

Ans. We celebrate Christmas on _____ every year.

D. Draw, name and colour:

1. A land transport

_____

2. A crescent moon

_____

---------Best of Luck---------

Delhi Public School, Gandhinagar

Annual Model Test Paper (2022-23)

Class: I	EVS	Date:
Time: 2 ½ hour		M. Marks: 40

Name: _____Sec:_____ _Roll No:_____

General Instructions:

1) All the questions are compulsory.
2) Answer the questions as per given instructions.

Q.I Choose and tick the correct option:

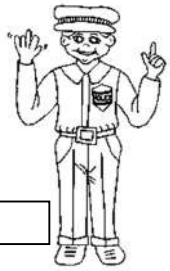

1. I work day and night. I manage traffic on the road. Who am I?

a) driver ☐ b) plumber ☐ c) traffic policeman ☐

2. Sanchit wakes up in the _____ to go to school.

a) morning ☐ b) night ☐ c) afternoon ☐

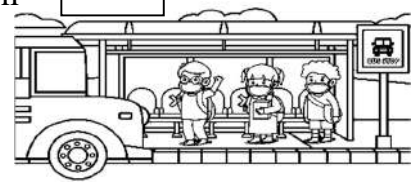

3. Look at the picture and complete the following sentence.

Make _____ while waiting for a bus at the bus stop.

a) noise ☐ b) sense ☐ c) queues ☐

4.

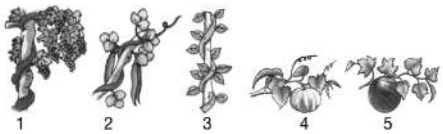

Which among the following are creepers?

a) 1,2,3 ☐ b) 4,5 ☐ c) 1,2,3,4 ☐

5. Saina's friend is very sick. She should take her to a _____.

a) farmer ☐ b) cobbler ☐ c) doctor ☐

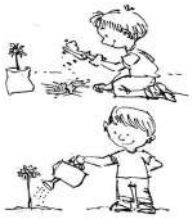

6. Richie did an activity as shown in the given picture. What does he observe after few days?

a) A plant grows ☐ b) Nothing grows ☐ c) Both a & b ☐

7. Choose the correct sequence of words to complete the paragraph given below.

Summer days are _____while winter days are _____. A strong wind blows on _____.

a) hot, cold ☐ b) hot, cold, windy day ☐ c) All of these ☐

8. Unscramble the words given below to get the name of the bird that cannot fly.

'T R I C H O S'

a) trichose ☐ b) ttriche ☐ c) ostrich ☐

9.

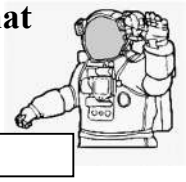

Raju loves to read the stories about universe and space. He has learned that astronauts wear special suit while going into space. What is it?

a) jumpsuit ☐ b) space suit ☐ c) white suit ☐

10. Select the odd one out.

a) metro ☐ b) train ☐ c) car ☐

11. Anu is very thirsty. Which of the following source of water will she use to drink?

a) sea ☐ b) ocean ☐ c) tap water ☐

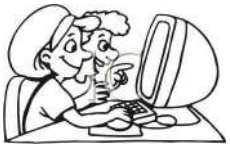

12. Identify the room where children learn about part of the computers.

a) Music room ☐ b) Computer room ☐ c) Auditorium ☐

13.

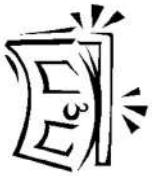

Ishita heard the loud noise of door banging in her house. This happened due to _____ weather outside.

a) Snowy ☐ b) Rainy ☐ c) Stormy ☐

14. Naina loves to see water animals. She is searching for the largest animal on the earth. Help Naina to find this water animal.

a) Elephant ☐ b) Blue whale ☐ c) Turtle ☐

15. Should we plant more trees in our neighbourhood? If yes, then what do we get from them?

a) Fresh air ☐ b) Dirty air ☐ c) Nothing ☐

16. Rashmi visited to the park with her friend. She saw the plant that grows along the ground and it is heavy too. What type of plant did she see in the park?

a) Creepers ☐ b) Climbers ☐ c) Shrubs ☐

Q.II Do as directed:

A. Fill in the blanks with correct option:

1. We go to _____ to buy things of daily need. (market / school)
2. A _____ looks after the garden. (tailor / gardener)
3. _____ is a free meal served in a gurudwara. (Langar / Sewain)
4. Plants that have weak stems and need support to grow are _____. (creepers / climbers)

B. Match the following:

1.	Rose	**( )**	Pet animal
2.	Dog	**( )**	Insect
3.	Housefly	**( )**	Sun
4.	big ball of fire	**( )**	Shrub

C. Circle the correct option to make the sentence correct:

1. Say **thank you / sorry** when someone gives you something.
2. Buses and trucks have **six / eight** wheels.
3. A **frog / octopus** lives on land as well as in water.
4. **Rockets / Car** can take the spaceship to the moon.

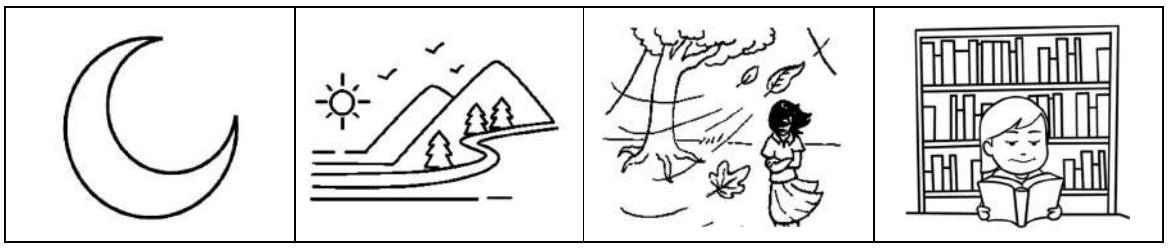

D. Identify the given pictures and write their names with the help of given box:

Library	Windy day	Half-moon	Hills

_____ _____ _____ _____

Q.III Answer the following as per instruction given below:

A. Give two examples:

1. Rooms in a school

Ans. a. _____ **b.** _____

2. Air transport

Ans. a. _____ **b.** _____

B. Answer in one word:

1. What is a band of seven colors across the sky called?

Ans. _____

2. Name a person who helps you at school.

Ans. _____

3. Which festival is known for the birthday of Lord Jesus Christ?

Ans. _____

C. Answer the following questions:

1. What are wild animals?

Ans. _____.

2. What are herbs?

Ans. _____

_____.

D. Draw, name and colour:

1. A thing we get from plants

_____

2. An object that teacher uses

_____

---------Best of Luck---------

MY PORTFOLIO

THINGS TO BE ADDED IN THE PORTFOLIO

Index

↓

Introduction

↓

Non- Academic Achievement

↓

Special Achievement

↓

Feedback (peers, parents & teachers)

↓

Acknowledgement

↓

Bibliography