# Delhi Public School,Gandhinagar

## Class- I

## Computer Sample Notebook

### L-2 USES OF COMPUTER

## Exercises

**Page No. 15**

# Let us Enter.

**I.**

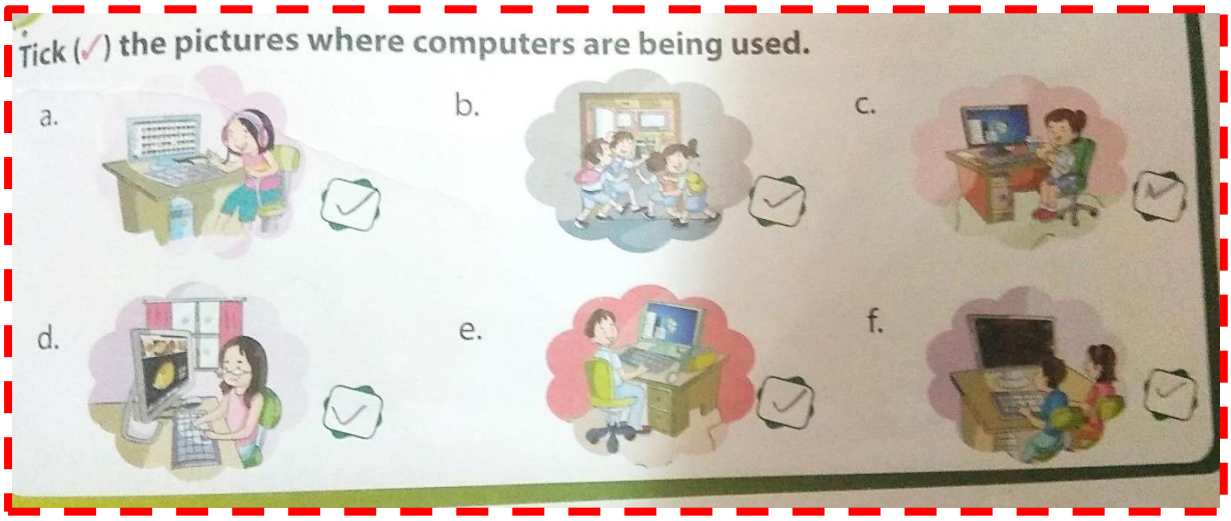

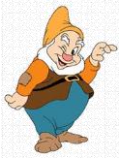

**Tick(√)the pictures where computers are being used.**

# Activity Land

**Page No. 18**

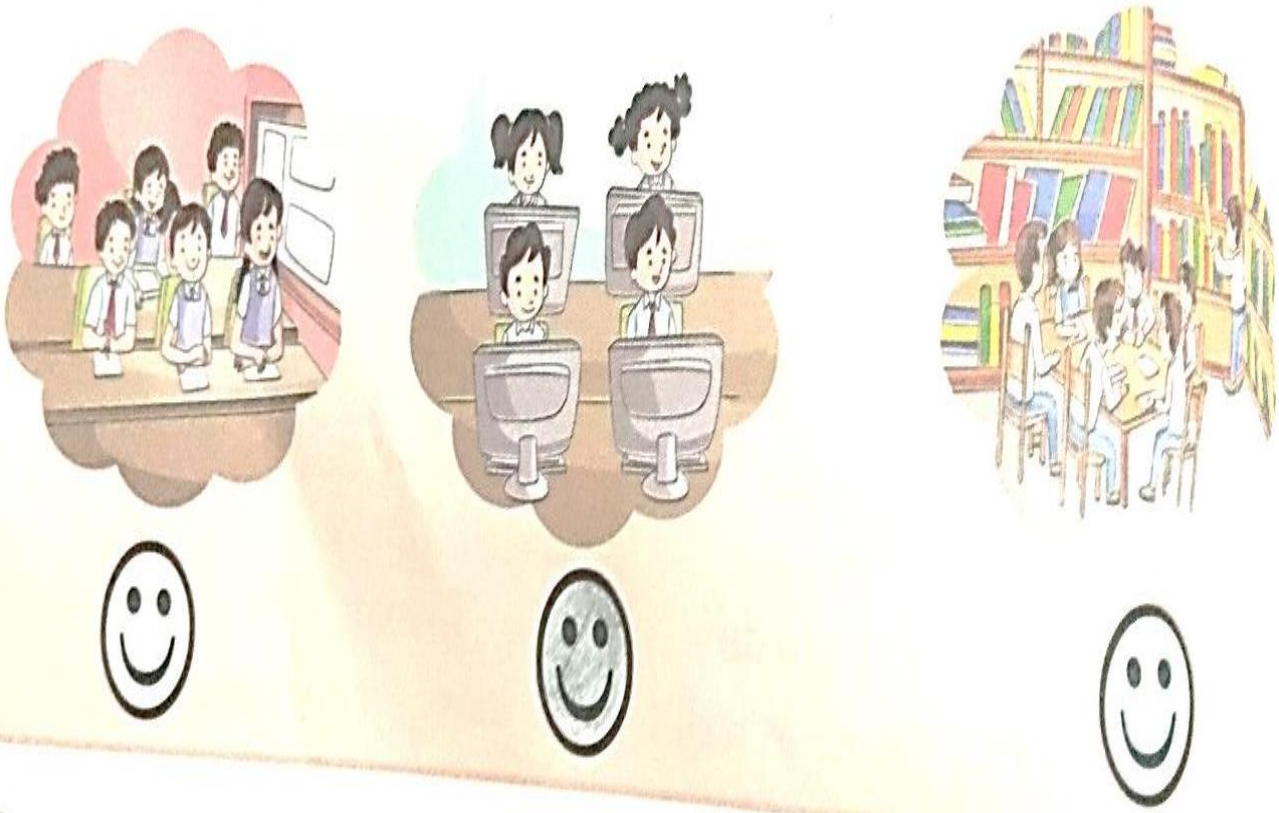

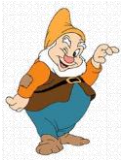

Colour the smiley in front of the computer lab.

# Answer the Wizard

**Page No. 19**

**A. Tick (√)the tasks that we can do on the computer.**

A. Tick (✓) the tasks that we can do on the computer.

1. Find information ✓
2. Have bath
3. Play games ✓
4. Type letters ✓
5. Eat
6. Run
7. Draw ✓
8. Jump
9. Book tickets ✓

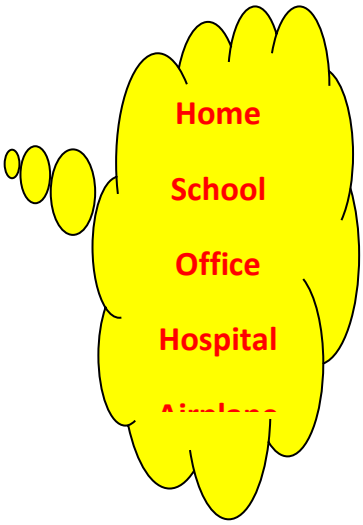

**B. Fill in the blanks with the words from the bubble given alongside.**

1. My father uses computer at **home.**

2. Doctors use computers in the **hospital.**

3. Officers use computers in their **office.**

4. Pilots use computers in the **airplane.**

5. Teachers use computers in the **school.**

**C. Find the places where computers are used and encircle (O) them. One is done for you.**

**Bank Hotel Shop Malls School House Office Station**

| | | | | | | | | | | | | | |
|---|---|---|---|---|---|---|---|---|---|---|---|---|---|
| S | O | F | F | I | C | E | B | C | S | H | O | P | S |
| R | E | S | T | A | U | R | A | N | T | S | Q | K | H |
| C | E | H | O | T | E | L | Q | M | A | L | L | S | O |
| R | V | J | K | M | N | I | W | W | T | R | S | F | B |
| A | I | R | H | O | U | S | E | L | I | P | Y | I | A |
| I | G | E | S | U | O | H | H | Y | O | Z | M | W | N |
| S | C | H | O | O | L | D | Z | P | N | W | L | I | K |

**D. Write T for true and F for false statements.**

1. A computer cannot solve sums. **F**
2. We can write letters on a computer. **T**
3. A computer can be used for cleaning the room. **F**
4. We can make drawings on a computer. **T**
5. A computer can do your homework. **F**
6. We cannot play games on a computer. **F**

**Page No. 21**

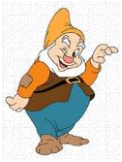

**E. Tick (√)the correct option to complete the sentences given below.**

1. We can listen to **music**on the computer.

   a. music [√] b. email [ ]

2. We can colour and **draw** pictures on the computer.

a. hold ☐ b. draw ☑

3. A computer has **calculator** to solve sums.

a. calculator ☑ b. game ☐

4. A computer is a **machine.**

a. machine ☑ b. living being ☐

5. Computers can be used in **hospital.**

a. hospital ☑ b. garden ☐

# Fun in Fairyland

**Observe all the places where computers are being used in your school. Then, with the help of your teacher answer the following questions.**

**A. Your school Principal uses computer to:**

**Ans** **Check Emails.**

**B. Your teacher uses computer to:**

**Ans** **Teach Students.**

**C. Computer is used in your school office to:**

**Ans** **Do Administration Work.**



**D. Computer is used in your school library to:**

**Ans** **Maintain book's record.**

# Delhi Public School, Gandhinagar

## Class- I

## Computer Sample Notebook

### L-1 A MAGIC MACHINE

## Exercises

**Page No. 7**

# Let us Enter.

**I. We see the sun, stars and flowers around us. These are called natural things. Many things around us have been made by us. These are called Man-Made things.**

**Can you circle ( ⚪) the man – made things?**

| | | |
|---|---|---|
| a. | b. | c. 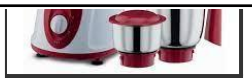 |
| d. 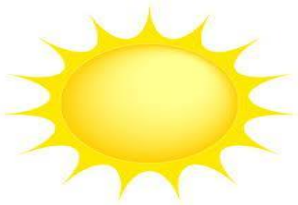 | e. 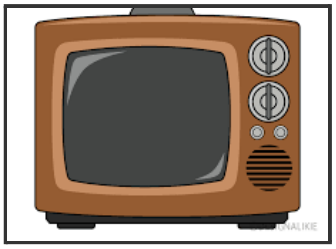 | f. 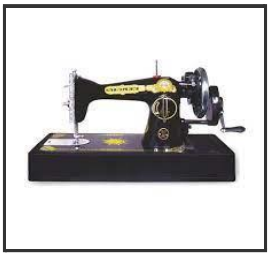 |

# Activity Land

## Page No. 8

## Here are pictures of some machines. Can you name them?

| | | |
|---|---|---|
| **a.** 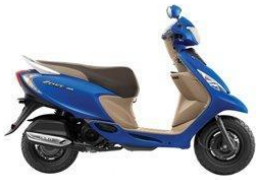 | b. 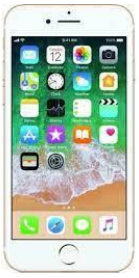 | **c.** 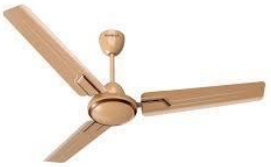 |
| S C O O T E R | M O B I L E | F A N |
| **e.** 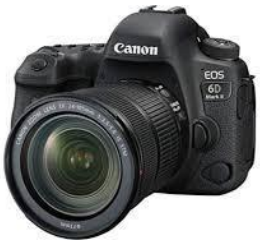 | **f.** 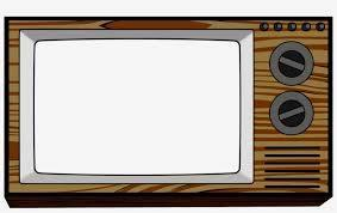 | **g.** 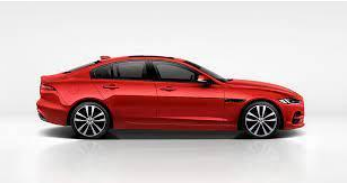 |
| | | |

| | | |
|---|---|---|
| C A M E R A | T E L E V I S I O N | C A R |

# Activity Land

## Page No. 10

## Join the machine with the person who uses it.

| Column A | | Column B | | Answer | |
|---|---|---|---|---|---|
| 1. | 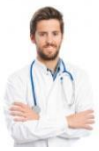 | a. | 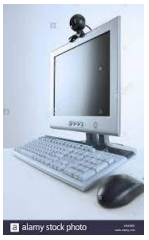 | 3. | 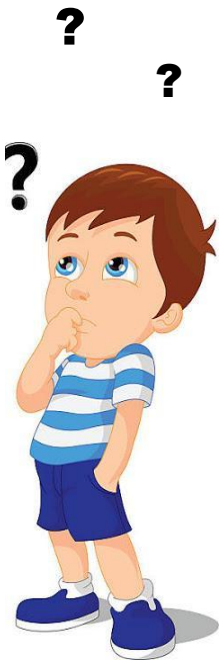 |
| 2. | 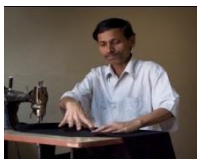 | b. | 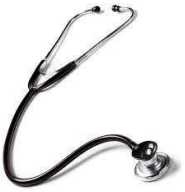 | 1. | |

| | | | | | |
|---|---|---|---|---|---|
| **3.** | 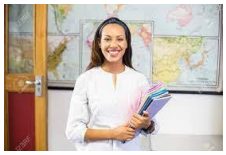 | **c.** | 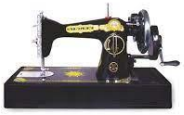 | **2.** | |

# Answer the Wizard

**Page No. 12**

**A. Put a tick (√) on the correct option.**

**1.** Which is not a machine?

a. 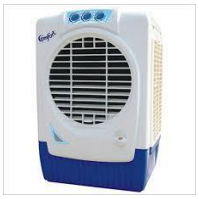

b. 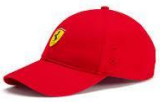

c. 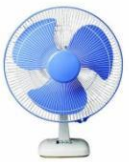

a. ☐ b. √ c. ☐

**2.** Which machine is called a computer?

a. 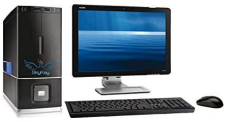

b. 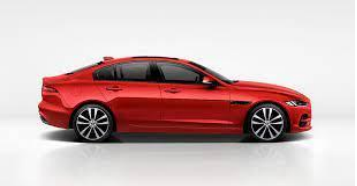

c. 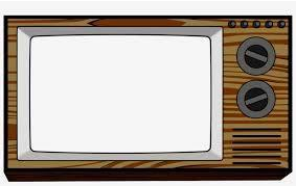

√ ☐ ☐

**3.** Which of the following do we use to make juice?

a. 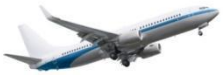

b. 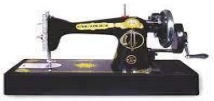

c. 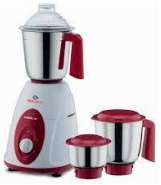

☐ ☐ √

**4.** For which of the following machine do we need electricity?

a. 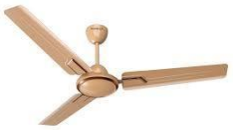

b. 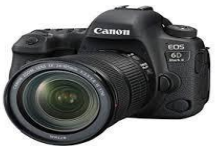


c. 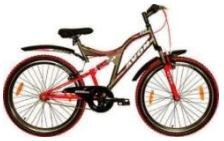

√ ☐ ☐

**5.** Which machine is used outside the house?

a. 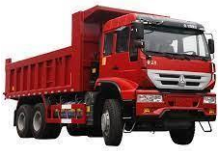

b. 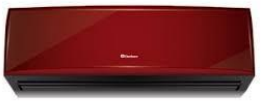

c. 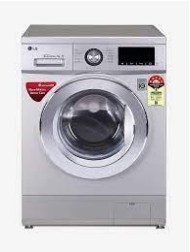

√ ☐ ☐

## Page No. 13

### B. Use the words given in the bubble to fill in the blanks.

1. **Sun** is a natural thing.
2. Machine are **Man - Made**
3. **Computer** needs electricity to work

**Fast**
**Sun**
**Man-made**

4. A tablet is also called a **tab.**

5. Computer can work very **fast.**

**Computer**
**Tab**